Feladatlap

10-es szám

1.

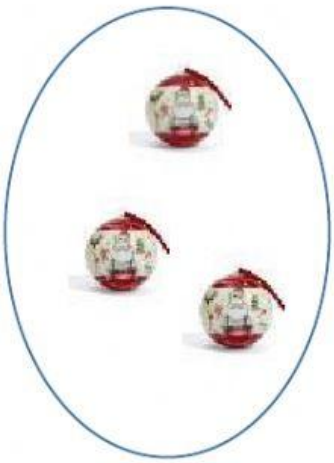

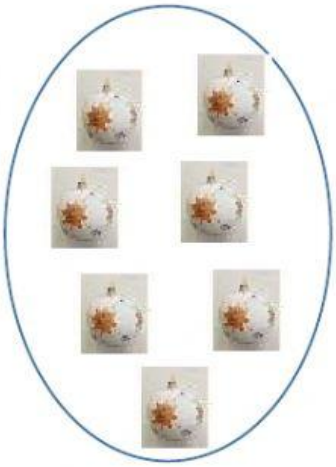

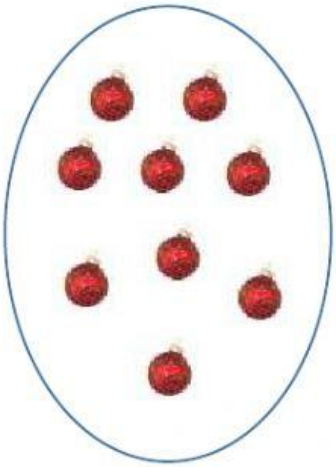

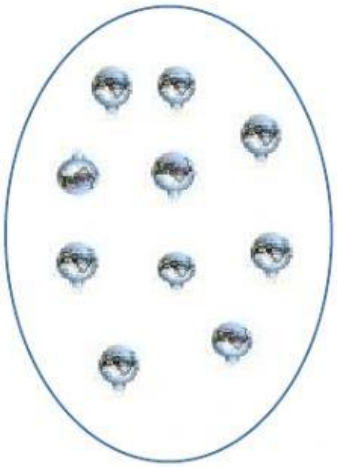

Kösd össze a halmazokat az elemek számával!

3	9	10	7

2.

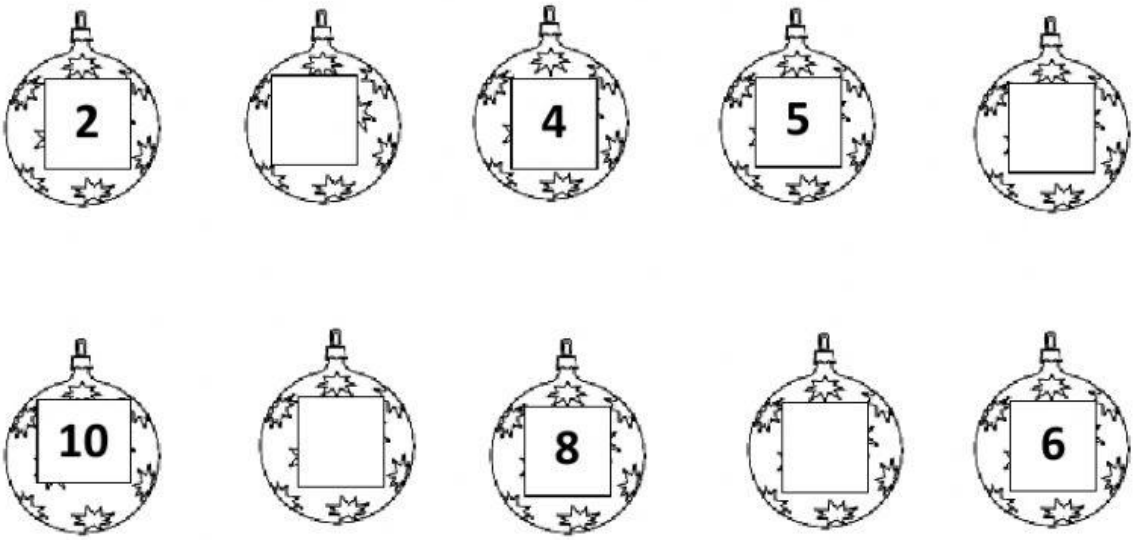

Egészítsd ki a számsorokat a hiányzó számokkal!