HOLY HEARTS SCHOOL
Varanasi

How Many Are...

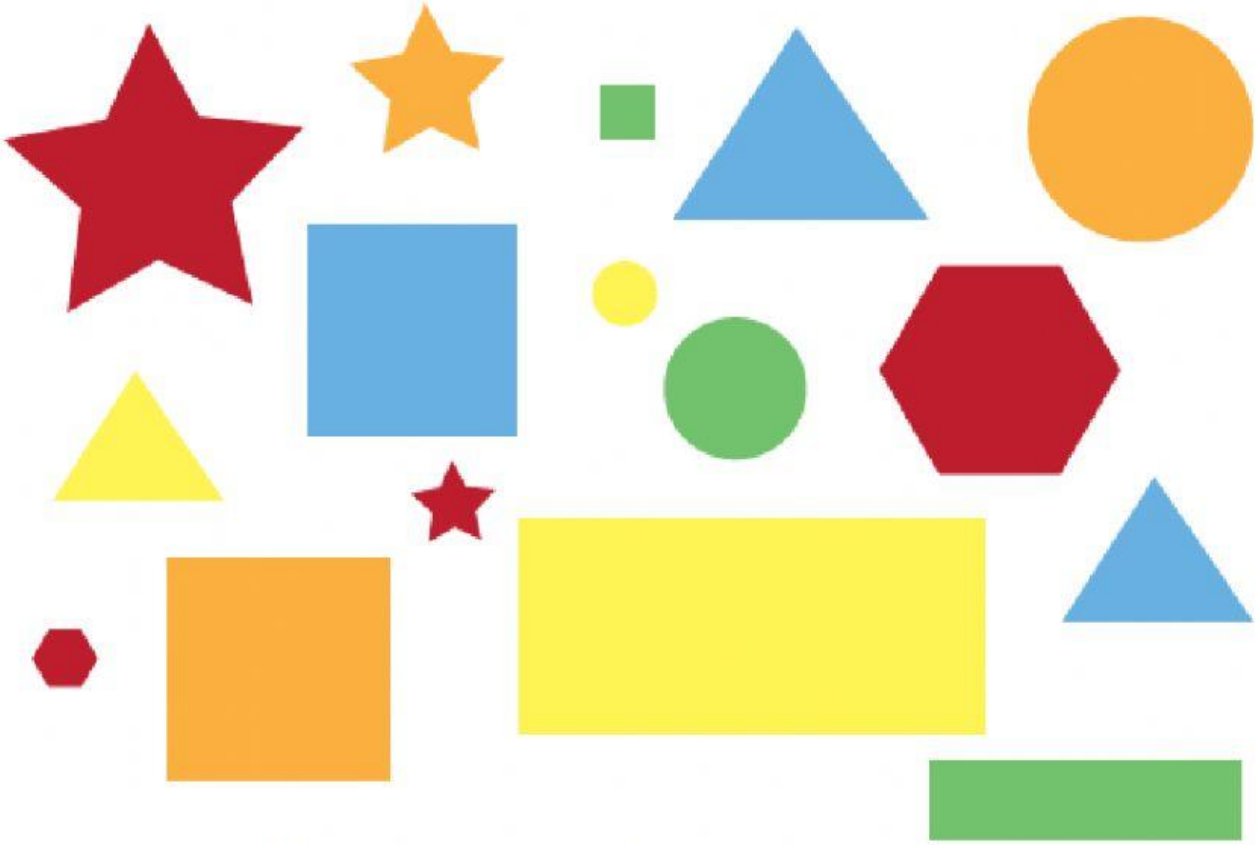

Observe and count the shapes below to answer the following questions.

How Many?

are red? _____

are blue? _____

are triangles? _____

are four-sided? _____

are big? _____

are small? _____

Circle the biggest object in each group

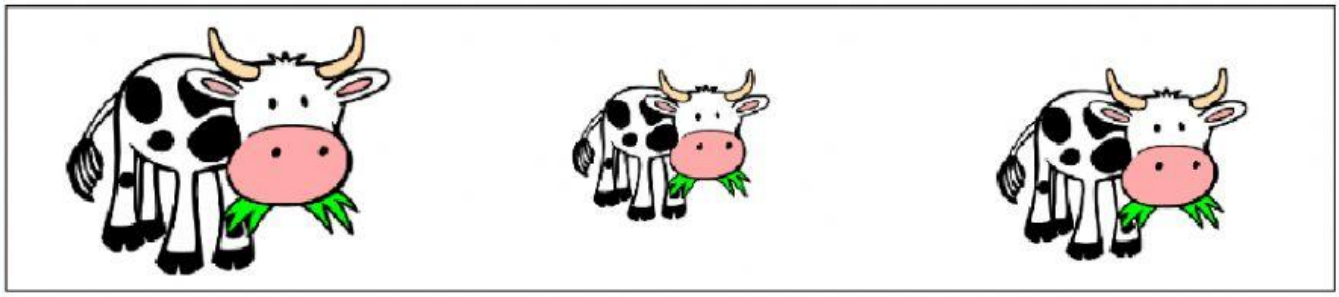

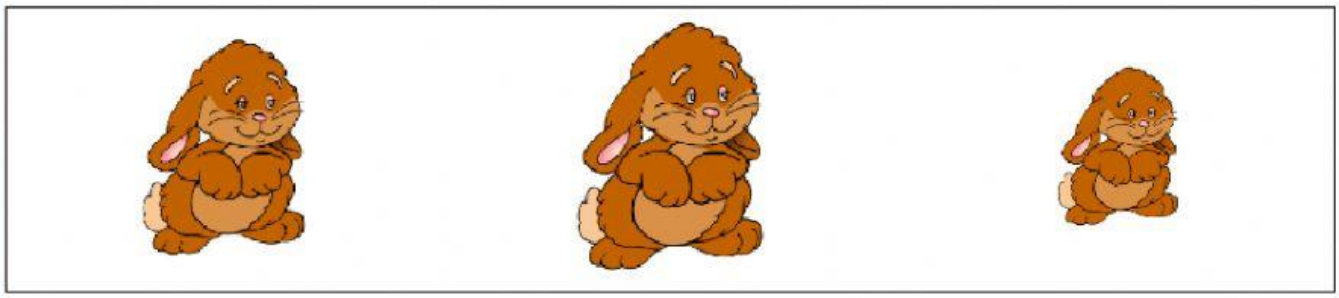

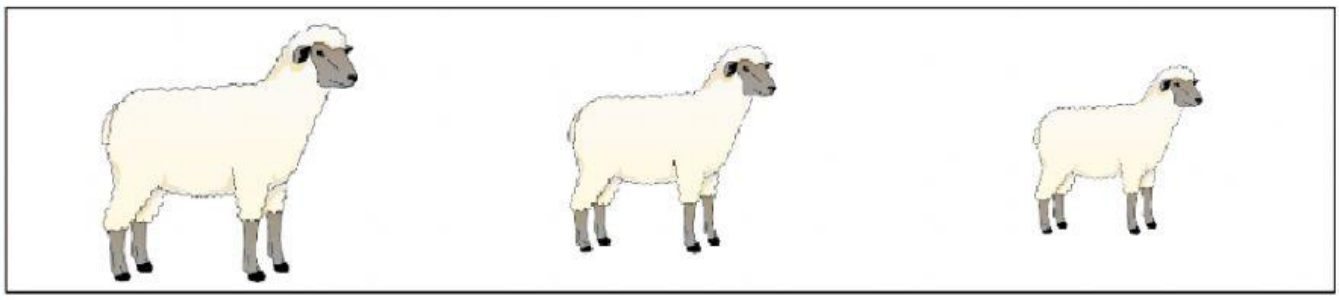

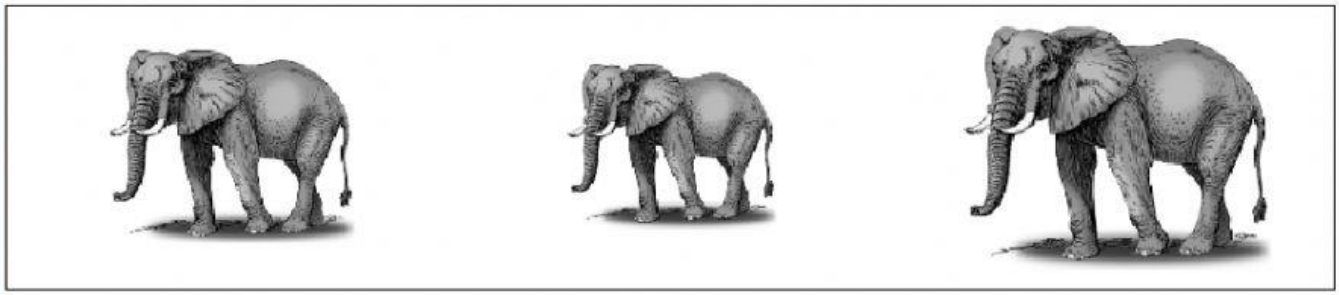

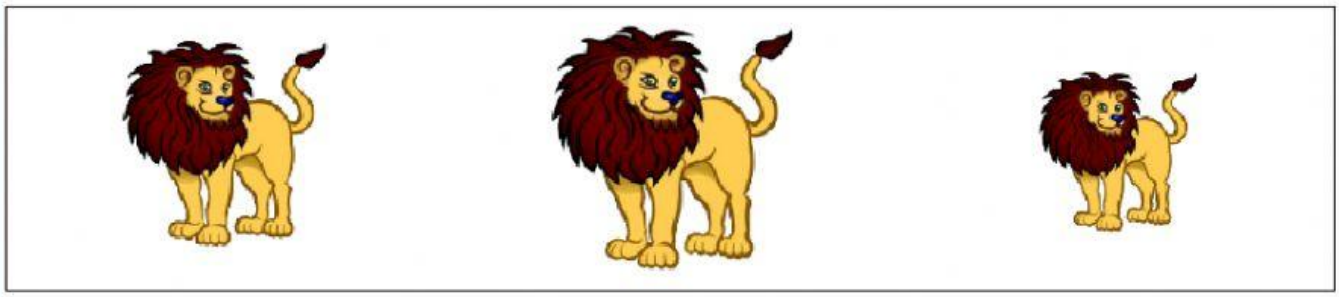

Picture Matching

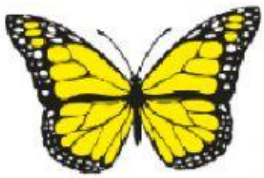

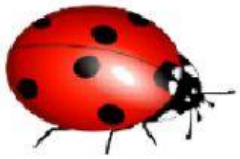

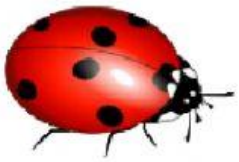

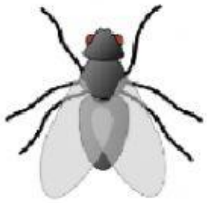

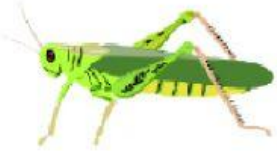

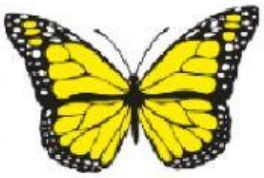

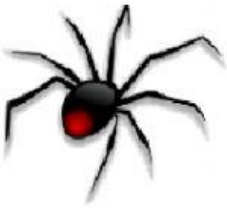

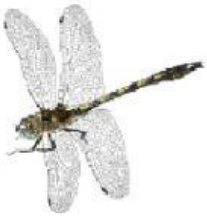

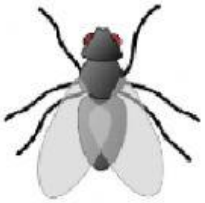

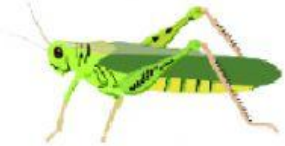

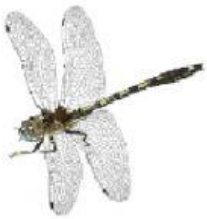

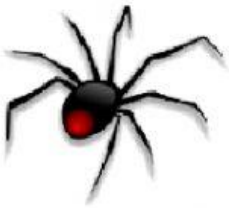

Draw a line from picture on the left to the matching picture on the right.

Match the shapes with objects

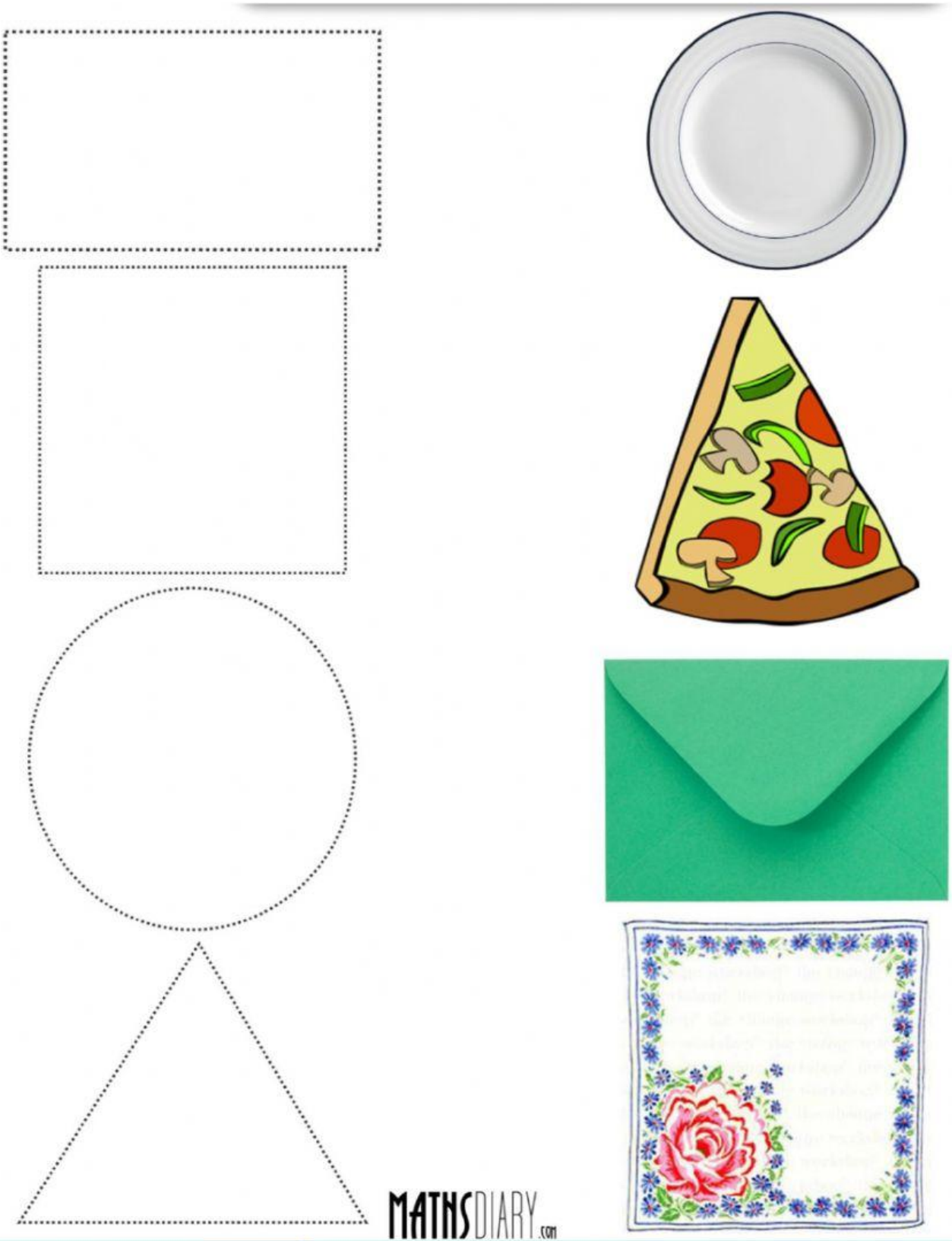

Click on finish → Check my Answer and see your result.