LIVE WORKSHEET

Evolution

VIDEO: Darwin's Finches

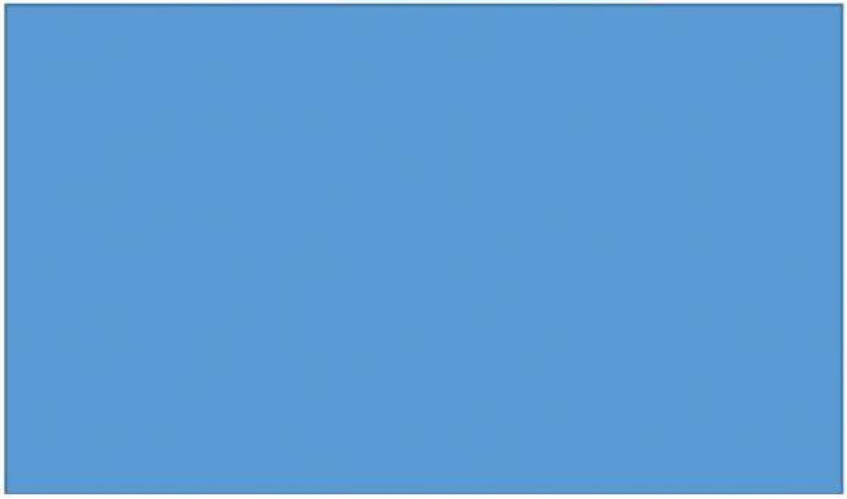

Choose the environment in which each finch is BEST suited to survive and reproduce.

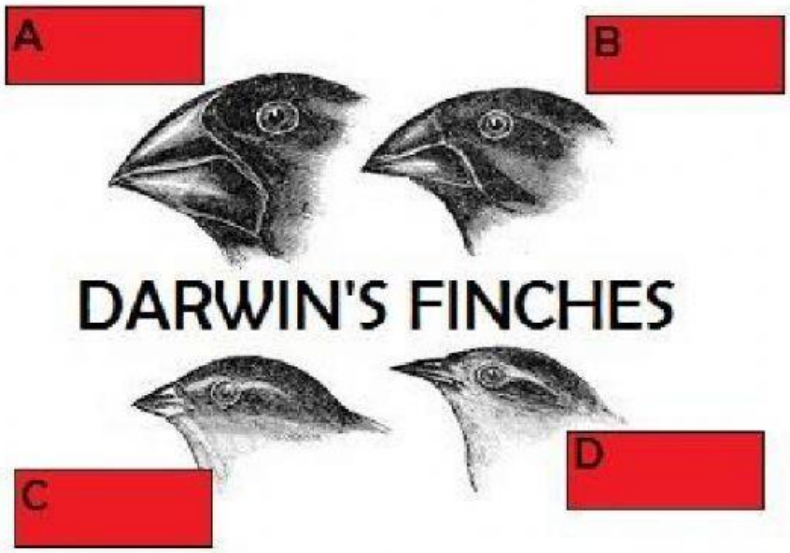

LIVEWORKSHEETS

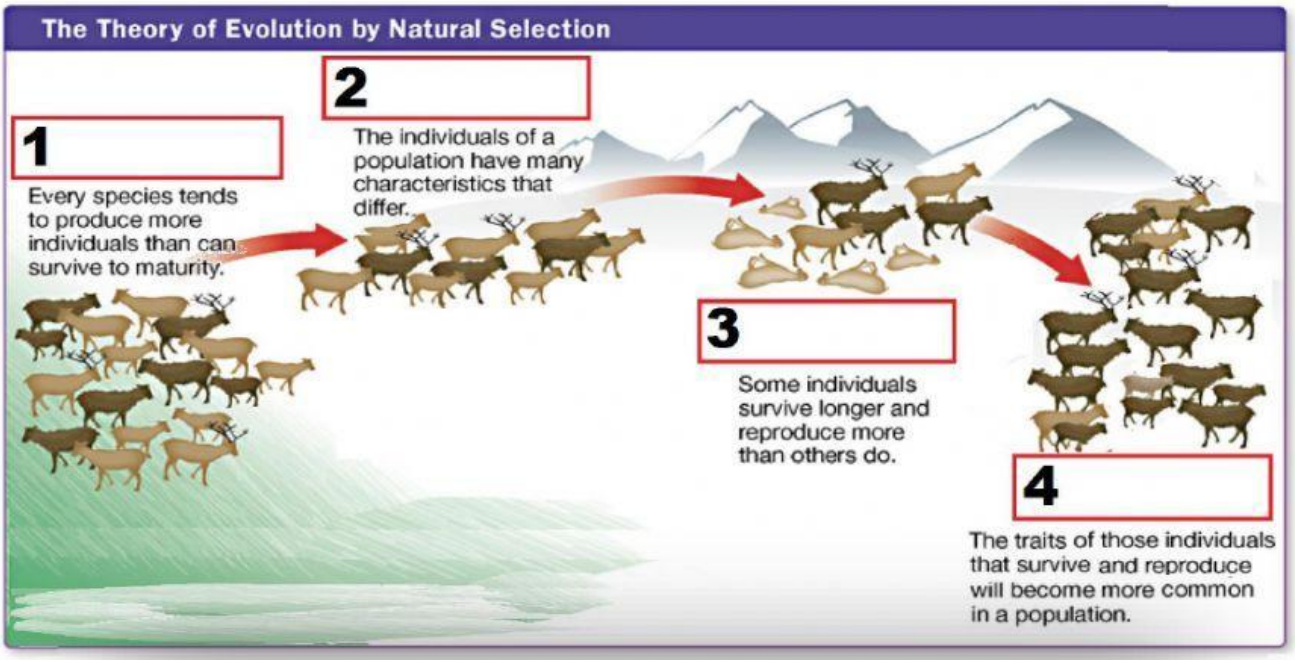

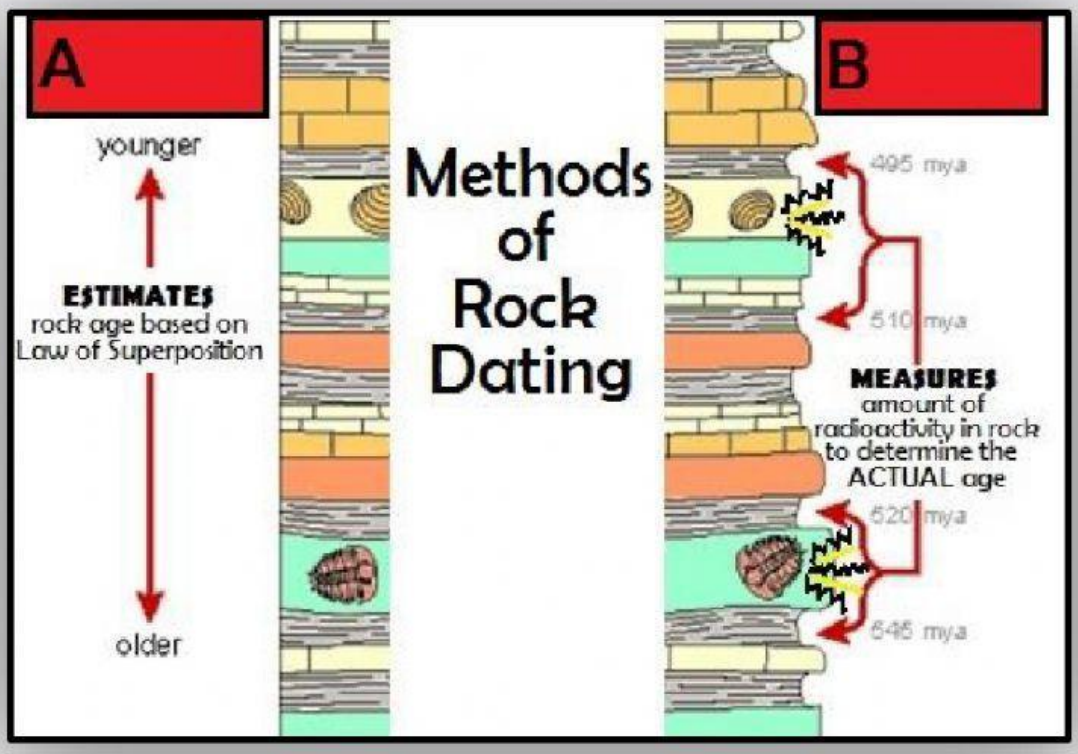

Choose the term that BEST matches the description.

LIVEWORKSHEETS

FILL IN THE BLANKS

1. **The Law of Superposition** states that in undisturbed rock layers the _____ rocks are at the **top** and the _____ layers are at the **bottom**.

2. You would MOST likely find fossils of _____ organisms in the **lowest** layers of rock and fossils of _____organisms in the **top** layers of rock.

3. Scientists use _____ to find an **estimate** of a rock's age. They use _____ to measure the **actual age** of rock.

4. If a species **does NOT adapt** to a **changing environment**, the species will MOST likely _____.

5. The **evolution** of **complex organisms** like giraffes, chimpanzees and whales can **BEST** be described as _____.

LIVEWORKSHEETS