NAME: CLASS : 3 VALLUVAR

Write 'YES' for regular shape and"NO" for irregular shapes.

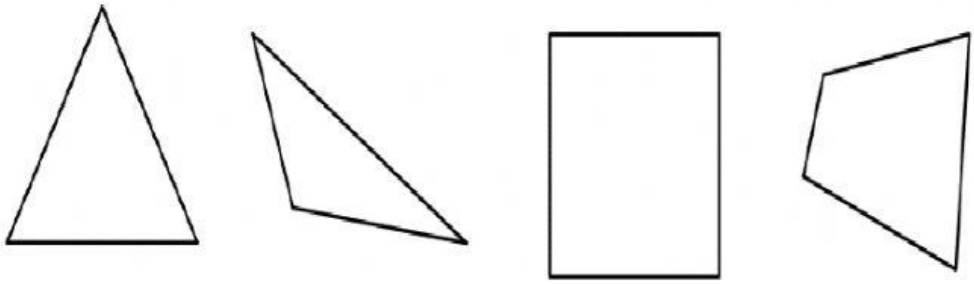

| | | | |
|---|---|---|---|
| | | | |

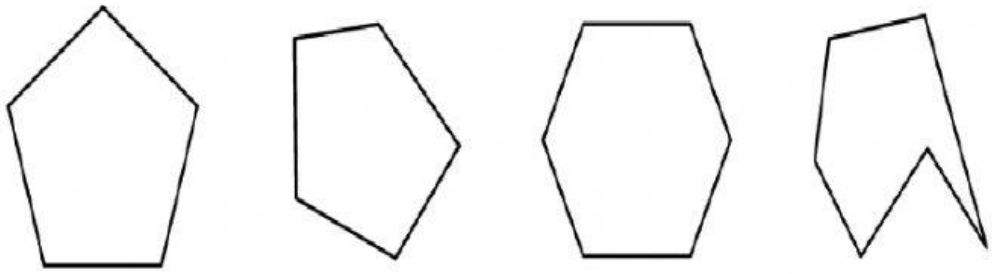

| | | | |
|---|---|---|---|
| | | | |

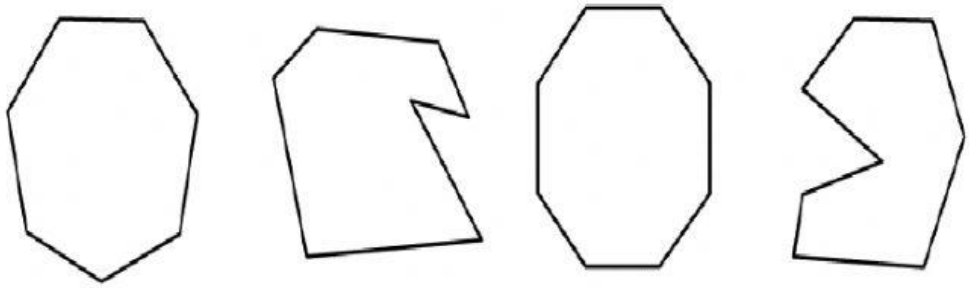

| | | | |
|---|---|---|---|
| | | | |

# Recognize the line of symmetry

Sheet 1

Is the dotted line on each shape a line of symmetry? Write yes or no.

1)

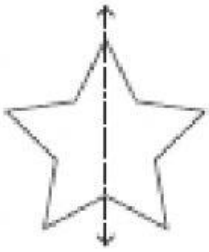

_____

2)

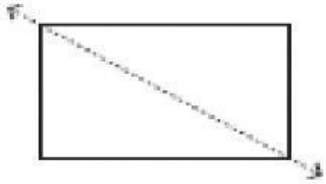

_____

3)

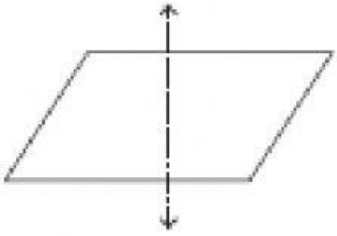

_____

4)

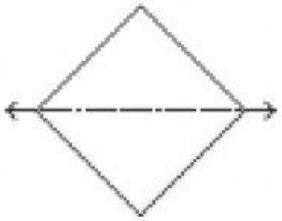

_____

5)

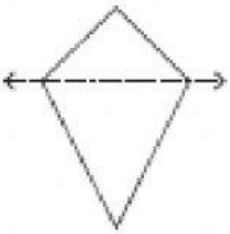

_____

6)

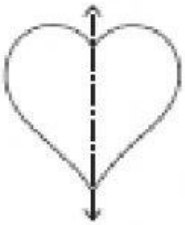

_____

7)

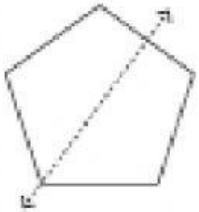

_____

8)

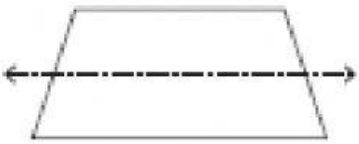

_____