Name: _____

Joining Sets to 10

Count the objects in each set. Then, count them all together. Write how many objects are there <u>altogether</u>.

1.

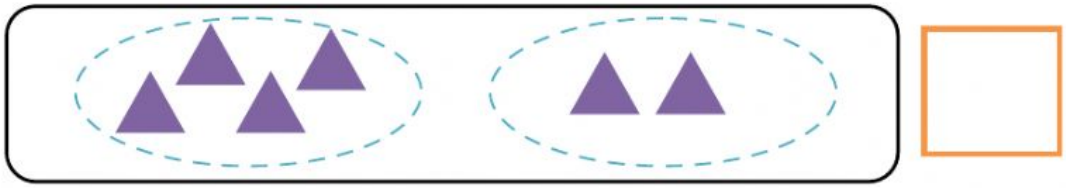

2.

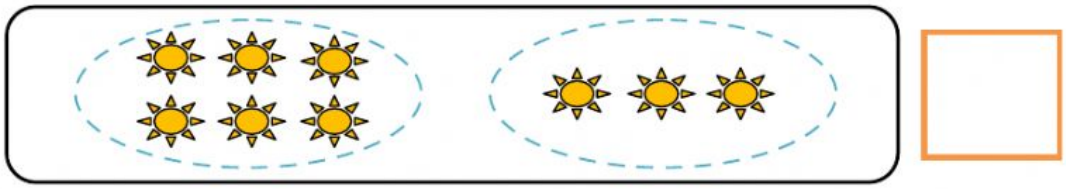

3.

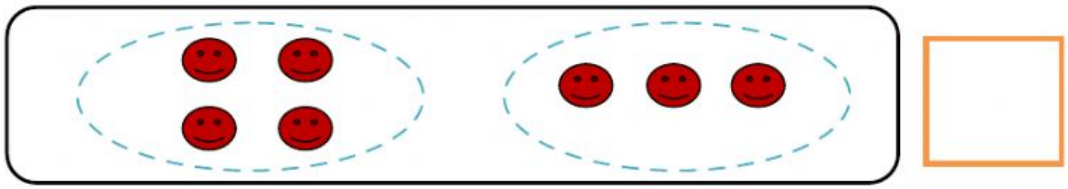

4.

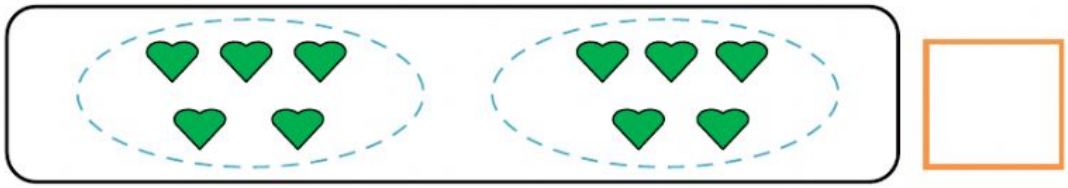

5.

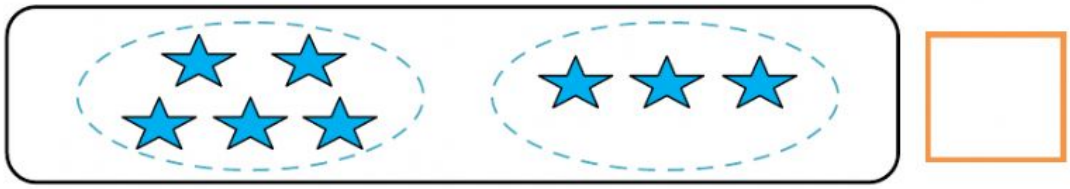

By Ms. A Flowers