Arrastra las figuras del segundo tablero para completar el primero, posteriormente completa los números que faltan en las sumas.

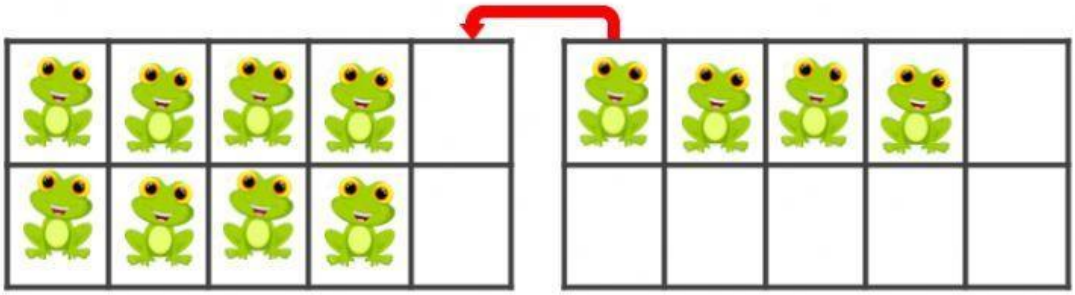

8+4=___

10+___=___

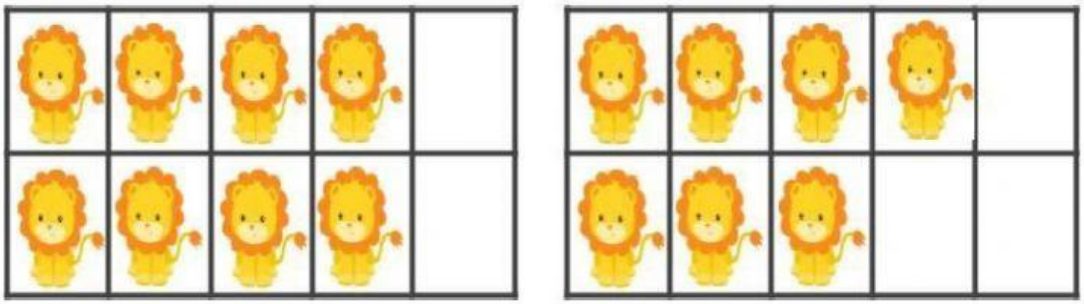

8+7=___

10+___=___

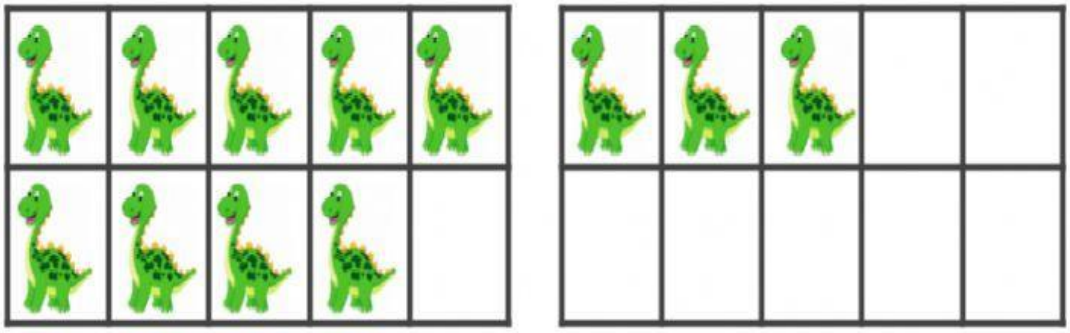

9+3=___

10+___=___

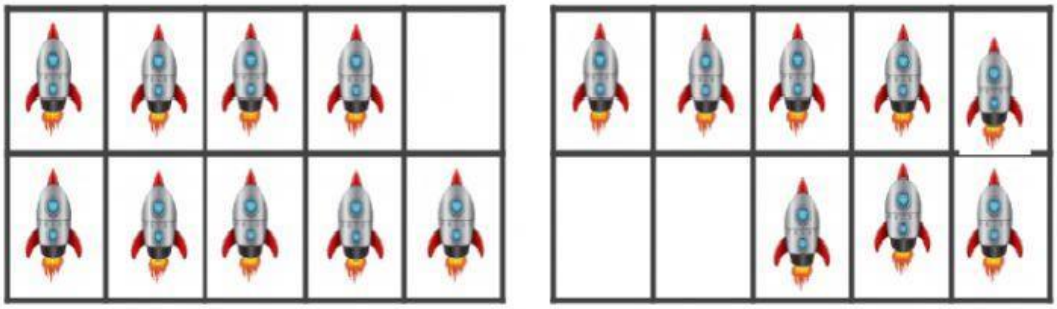

9+8=___

10+___=___

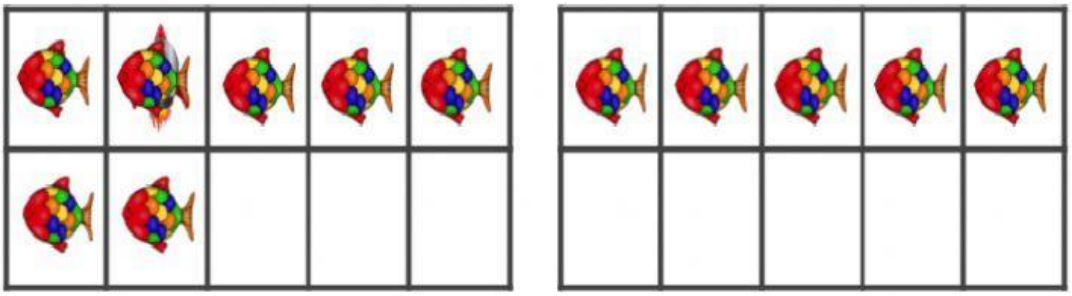

7+5=___

10+___=___

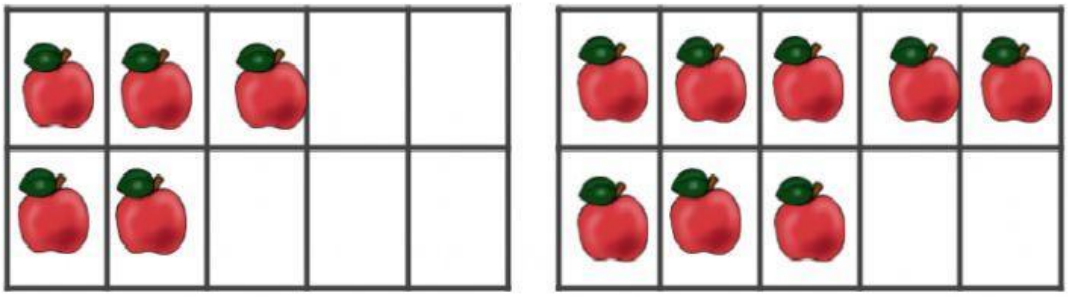

5+8=___

10+___=___