La centena

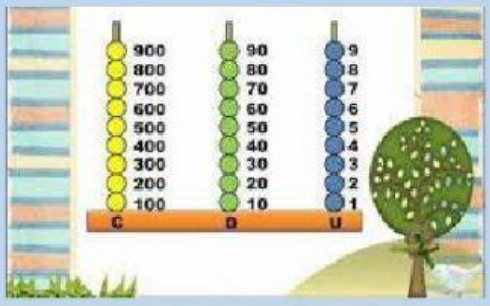

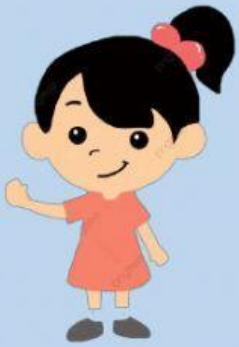

1.

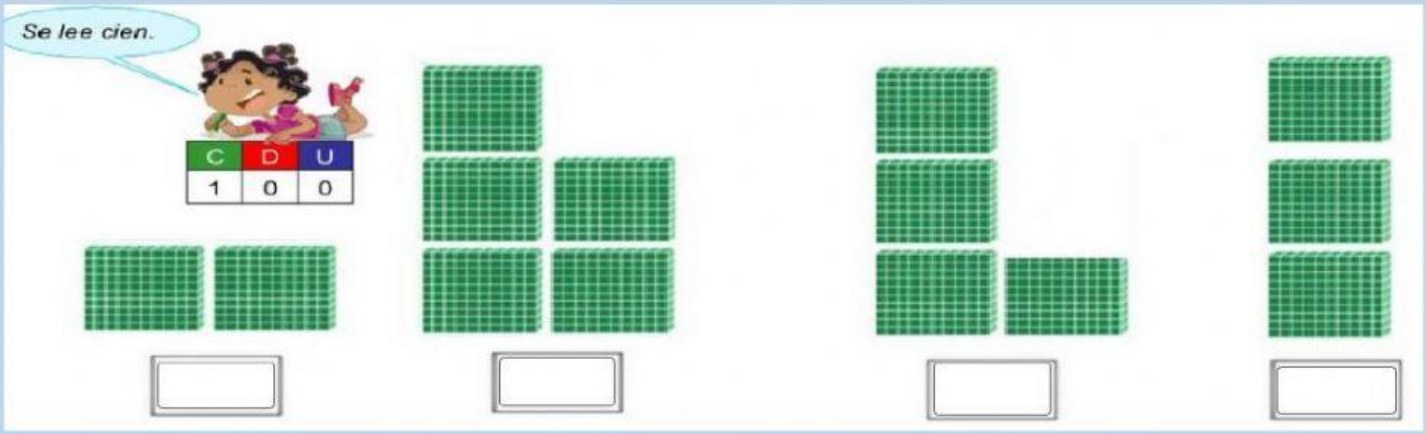

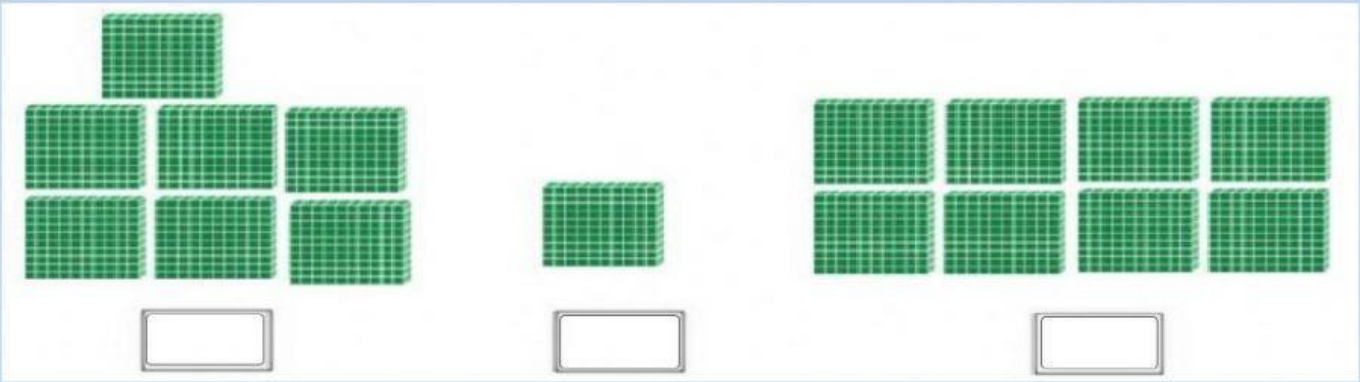

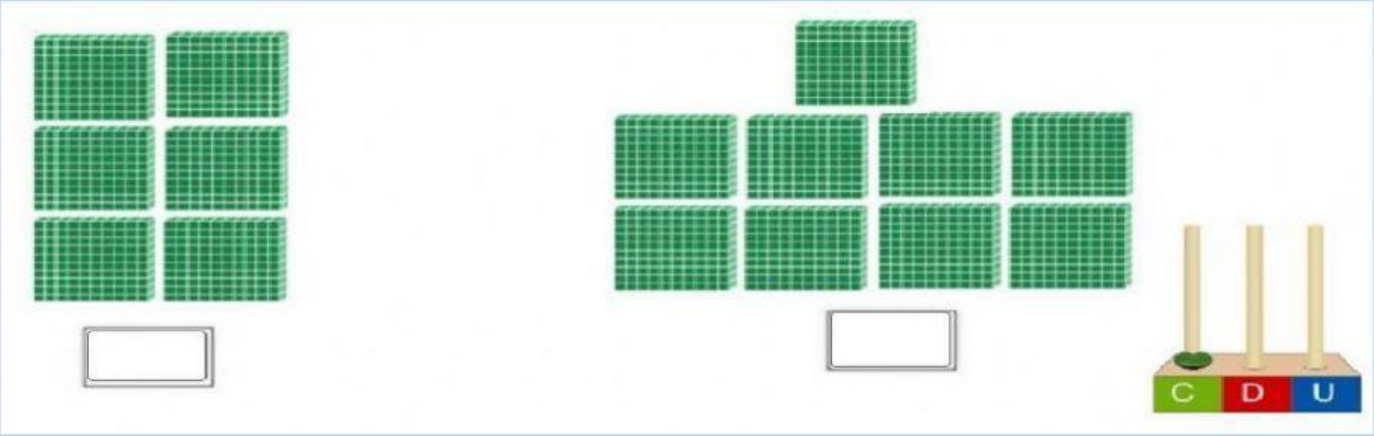

Escribe en el recuadro el número que corresponda a cada centena.

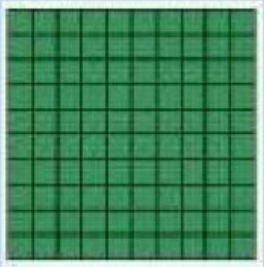	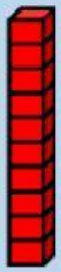	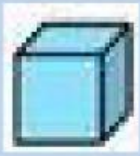
Centenas	**Decenas**	**Unidad**

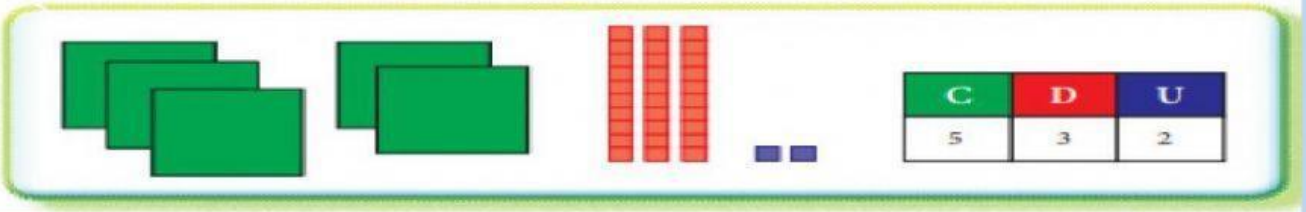

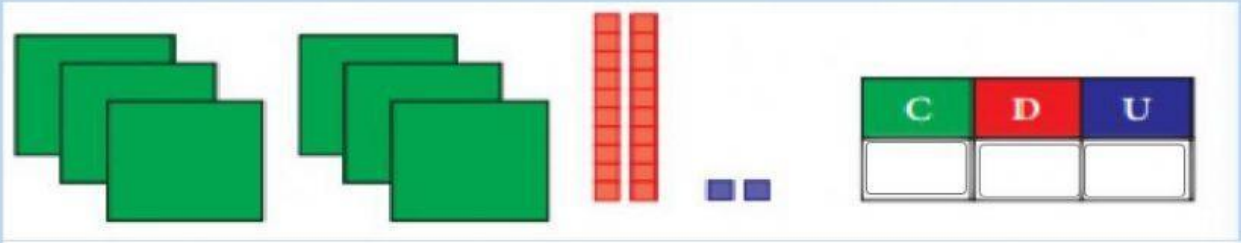

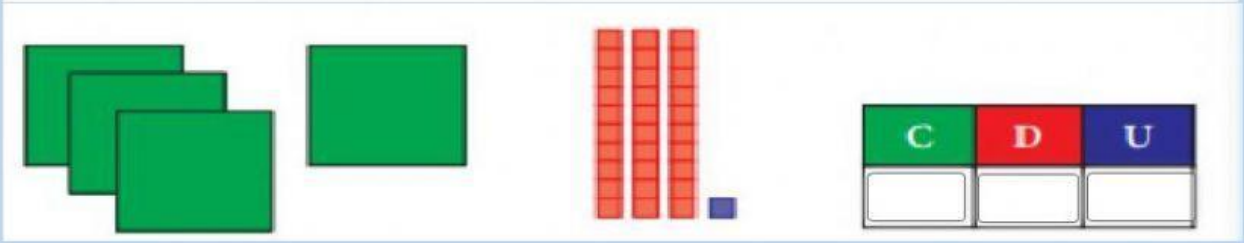

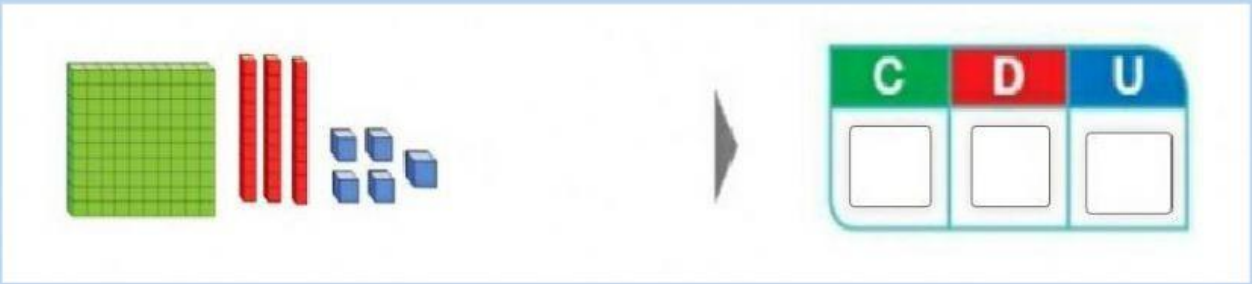

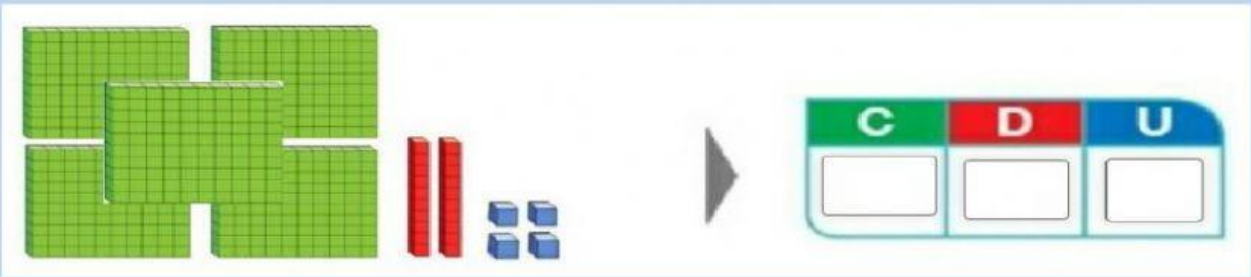

Observa el ejemplo del gráfico y completa los demás.