Transformation of electric energy

Complete the chart:

Initial Energy	Device	Final Energy
Electric energy	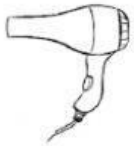	1._____ 2._____
	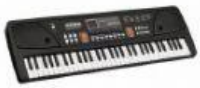	
	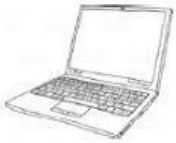	1._____ 2._____
	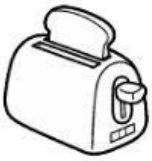	
	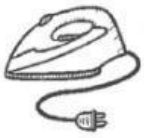	
	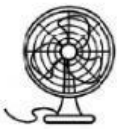	1._____ 2._____