# Class – 1

# EVS

# WORKSHEET

**Name :** **class: I** **Group no.:**

## Q1. Identify the following means of transport

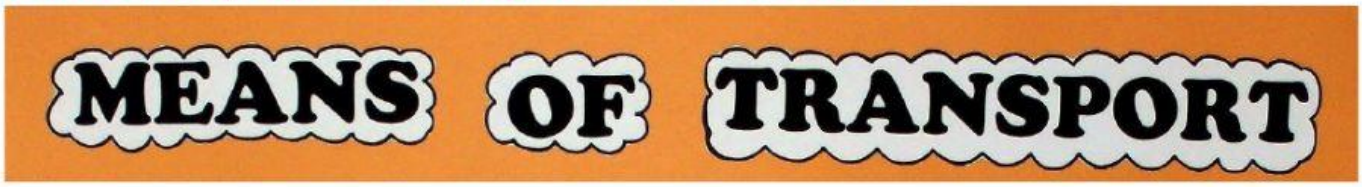


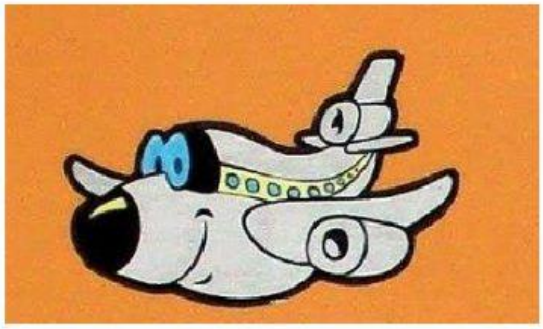

| | | | | |
|---|---|---|---|---|
| P | | | | E |

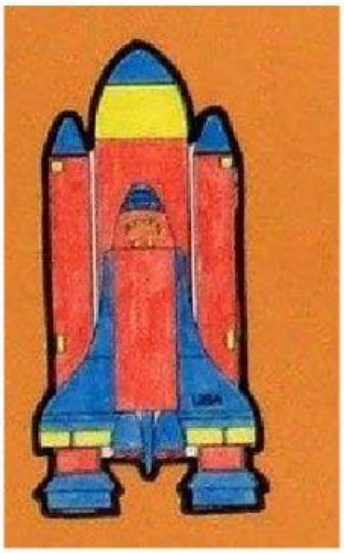

| | | | | | |
|---|---|---|---|---|---|
| R | | | | | T |

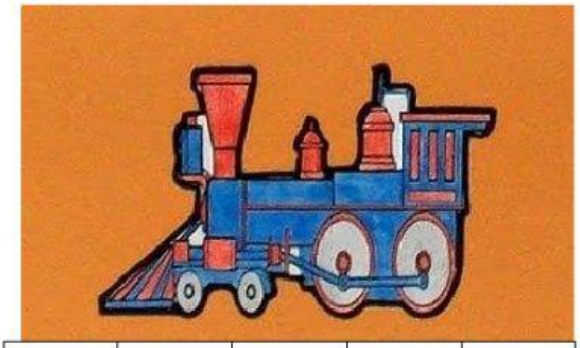

| | | | | |
|---|---|---|---|---|
| T | | | | N |

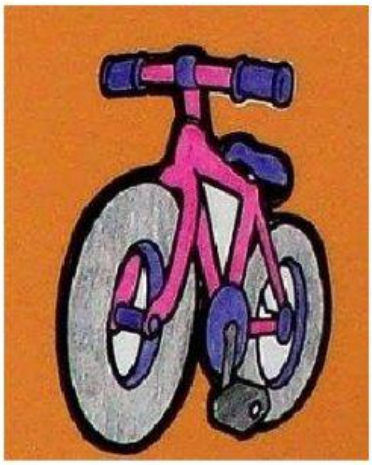

| | | | | | | |
|---|---|---|---|---|---|---|
| B | | | | | | E |

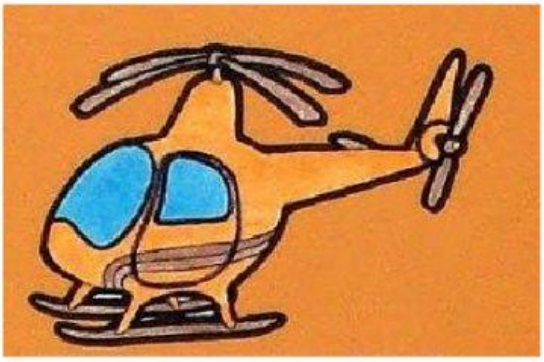

| | | | | | | | | | |
|---|---|---|---|---|---|---|---|---|---|
| H | | | | | | | | | R |