Fractions

1.Write the unshaded and shaded part of each fraction

Fraction	What part is shaded?	What part is unshaded?
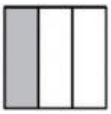		
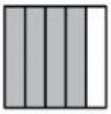		
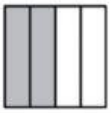		
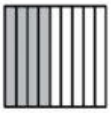		
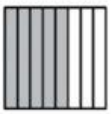		
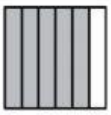		

Fraction	What part is shaded?	What part is unshaded?
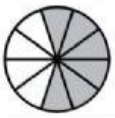		
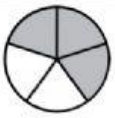		
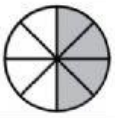		
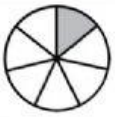		
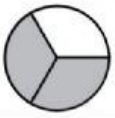		
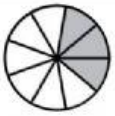		

2. Write the shaded part of each fraction

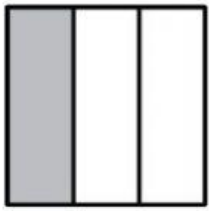 _____	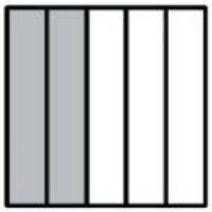 _____	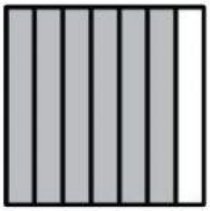 _____
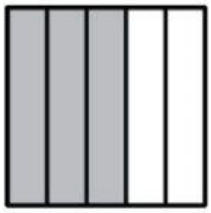 _____	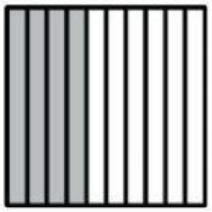 _____	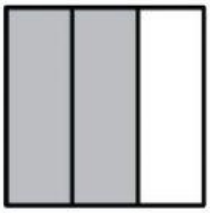 _____
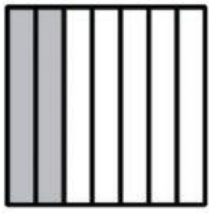 _____	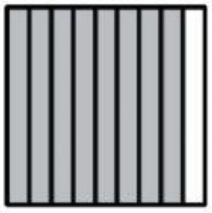 _____	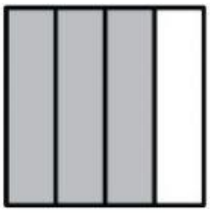 _____