Match the Shapes with their names !

triangle	cube	cone
circle	cylinder	rectangle
sphere	square	cuboid

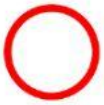	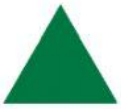	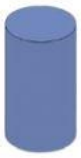
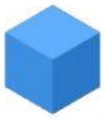	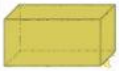	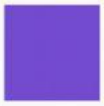
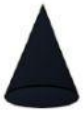	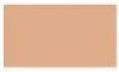	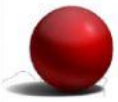

Give check ✓ to the correct following shapes !

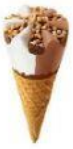

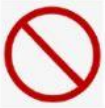

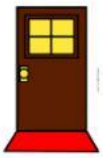

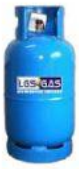

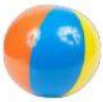

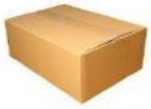

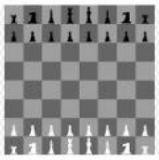

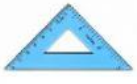

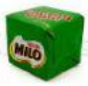

Plane figure

Solid figure