SE DESARMARON LOS CUERPOS

Pensá cómo quedaría cada cuerpo si lo desarmamos.
Uní como corresponde.

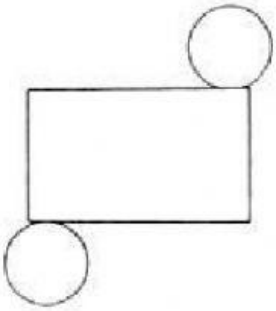

CONO

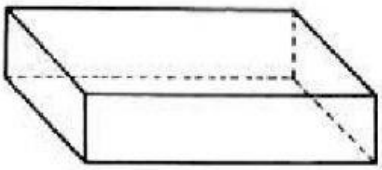

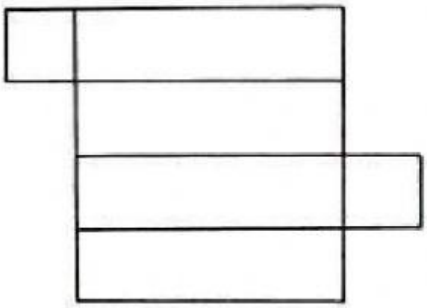

CILINDRO

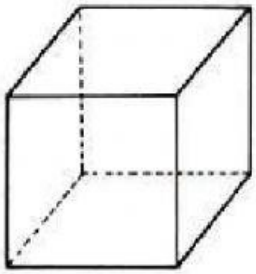

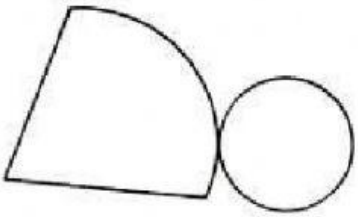

PIRÁMIDE

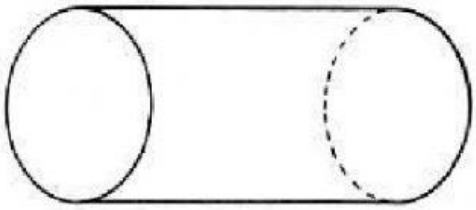

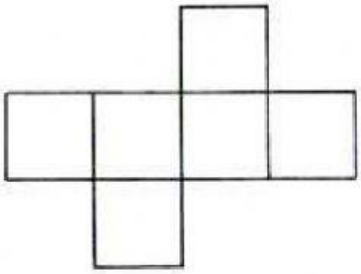

CUBO

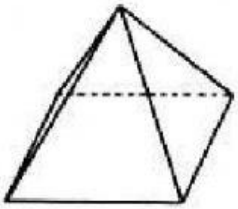

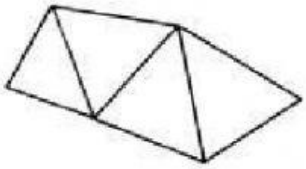

PRISMA

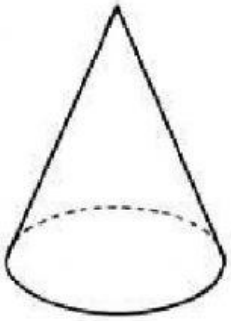

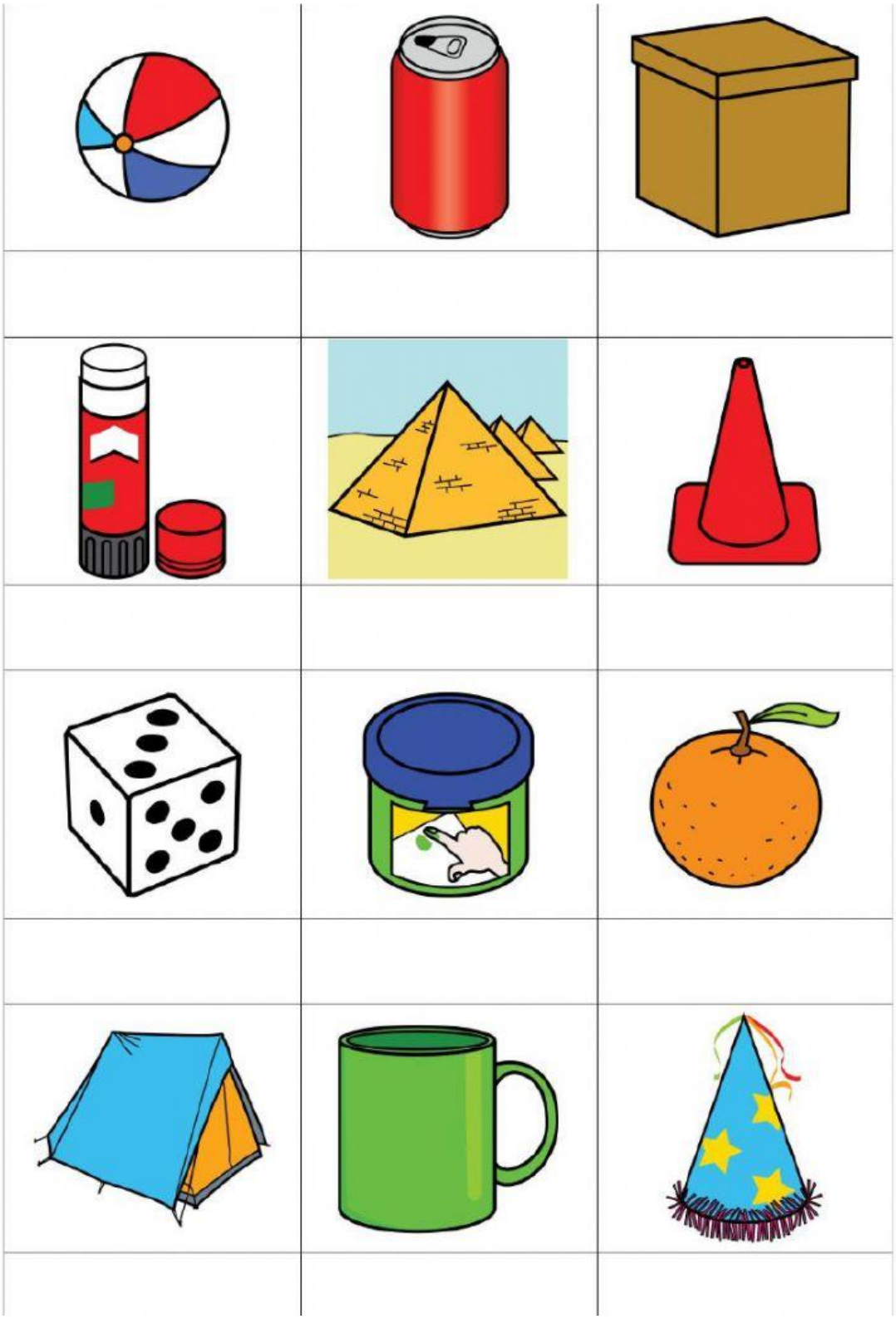

Escribe que cuerpo geométrico es:

cilindro cono cubo esfera prisma pirámide