Name _____

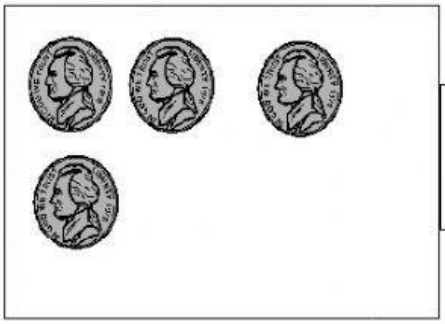

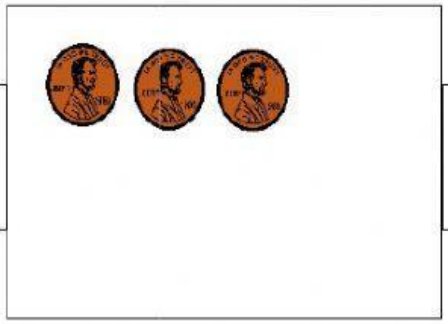

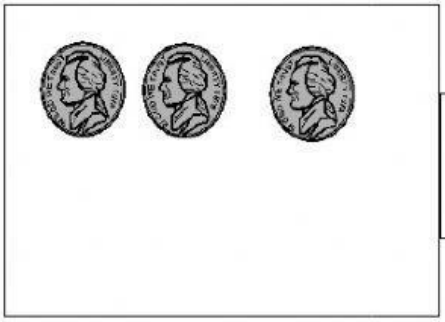

Add the two groups of coins.

plus

+

equal

=

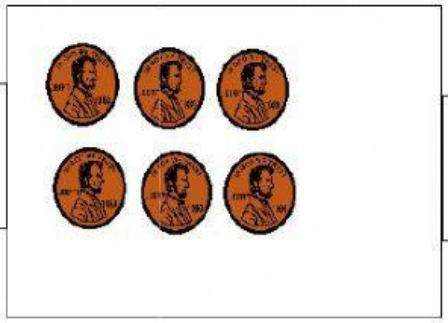

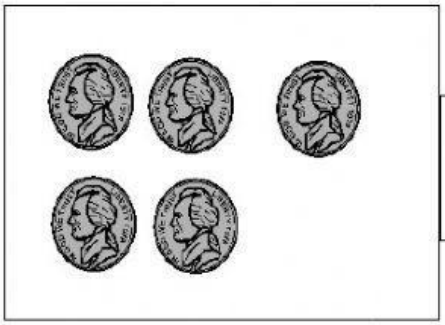

plus

+

equal

=

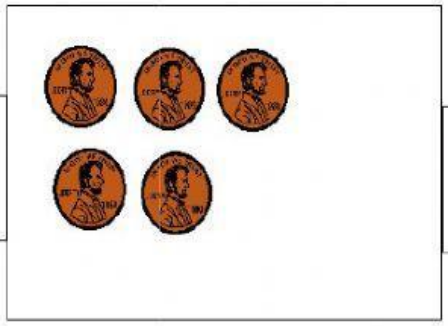

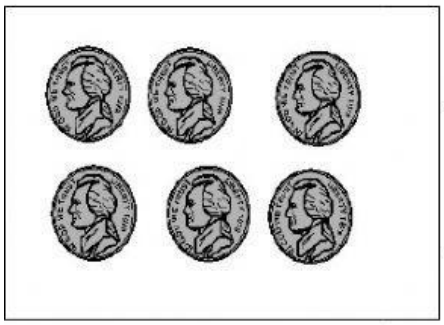

plus

+

equal

=

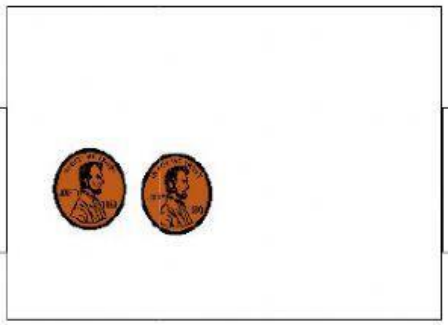

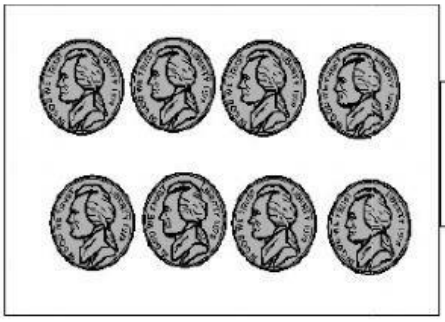

plus

+

equal

=

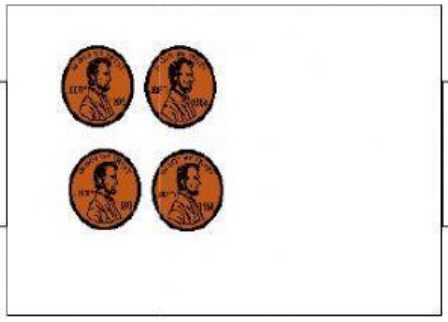

plus

+

equal

=