Name _____

Polygons Quiz

1.

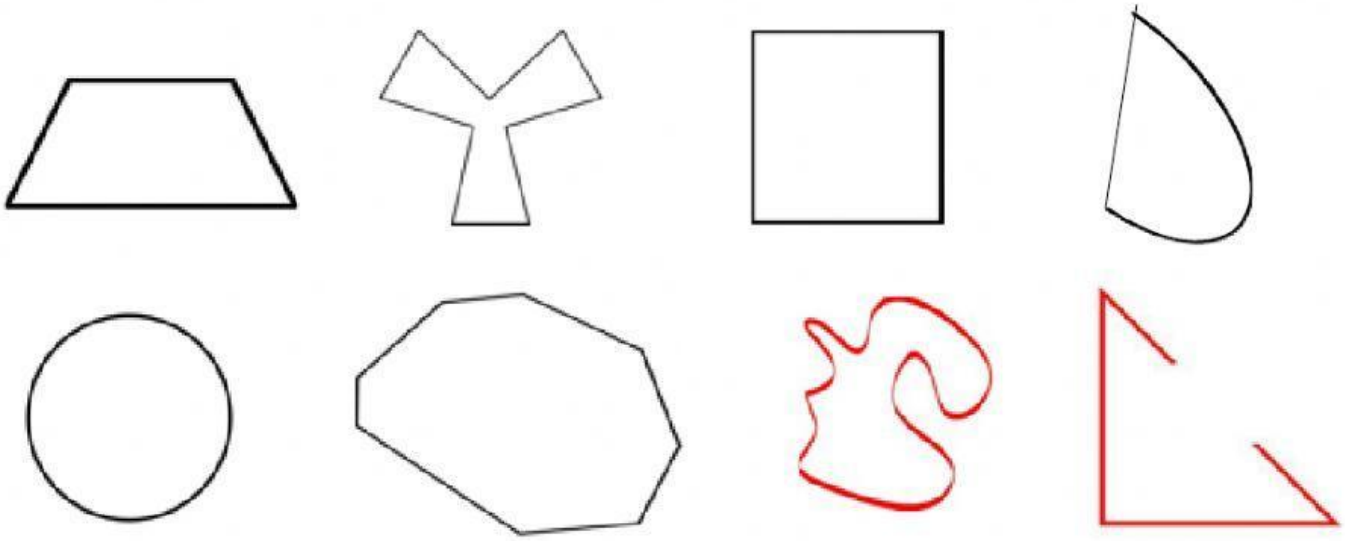

Circle the polygons.

2. What are three properties of polygons?

- _____
- _____
- _____

3.

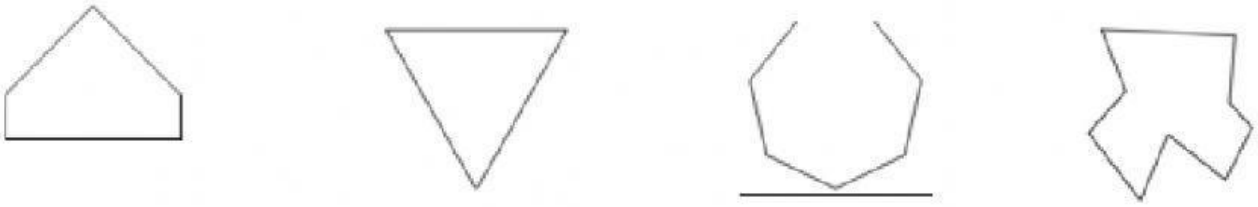

Label the polygon as regular or irregular.

_____ _____ _____ _____

Name _____

4. What's the difference between regular and irregular polygons?

_____

_____

5. Quadrilateral means a shape having _____ sides.

6.

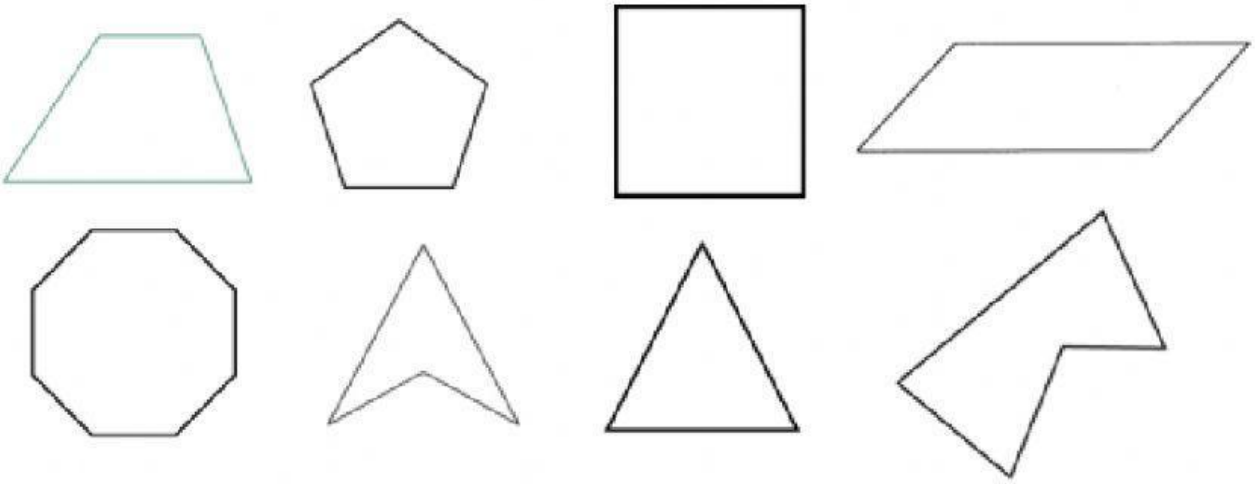

Circle the quadrilaterals.

7. Fill out the chart below.

Shape	Number of Sides	Number of Vertices	Number of Angles
Octagon			
Triangle			
Pentagon			
Quadrilateral			