Money Worksheet

Please complete the table below by writing the values of the missing coins on the right of the equal sign to match the set of coins on the left.

1	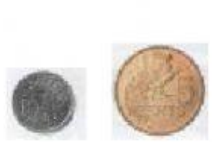	=	5¢ ¢ ¢
2	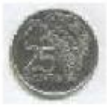	=	¢ 10¢ ¢
3	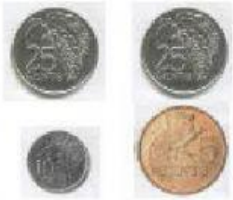	=	5¢ 25¢ 5¢ ¢ ¢ ¢
4	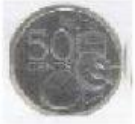	=	25¢ ¢
5	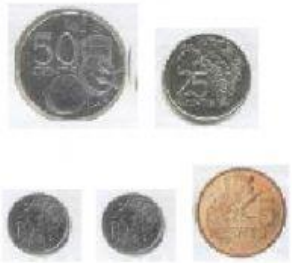	=	25¢ ¢ 25¢ ¢