How many Squares?

Ques.: How many squares do each shape cover? Tick the Correct Answer.

Q.1

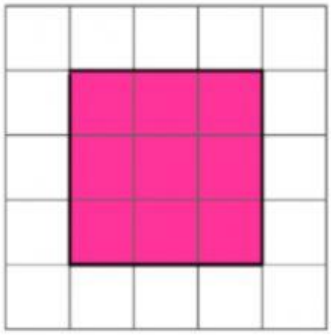

9 **8**

Q. 2

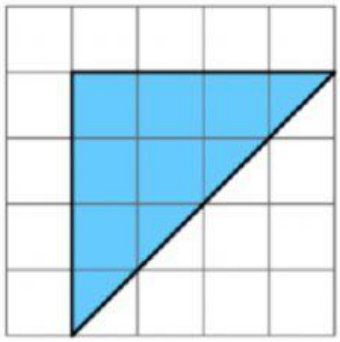

8 **7**

Q.3

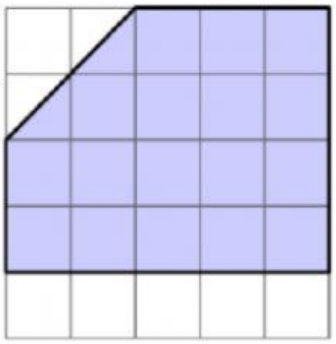

16 **18**

Q.4

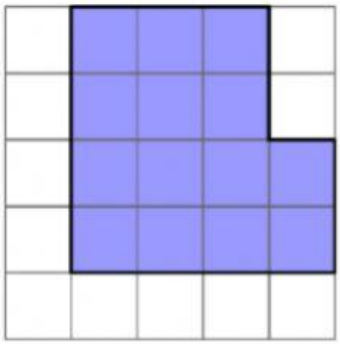

14 **16**

Q. 5

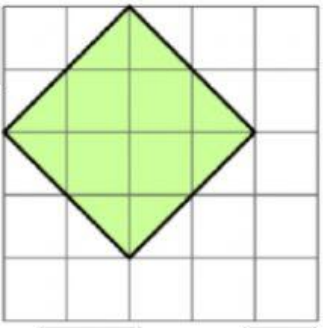

12 **8**

Sample Worksheet prepared for :
KVSRO Jabalpur CBL 05 days workshop for Mathematics
By: Alka Rana (PRT) KV No. 3 Sagar