Mathematics

Volume and Capacity

Friday

2. Write the volume of water for each container.

a)

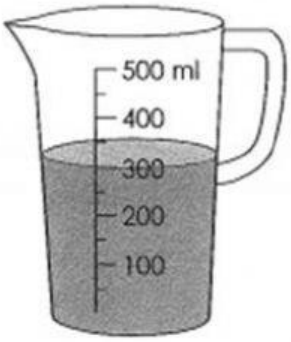

_____ ml

b)

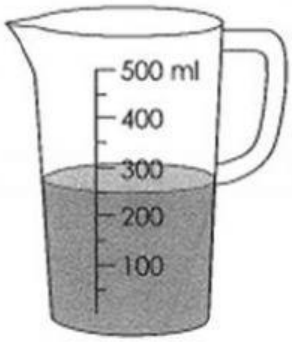

_____ ml

c)

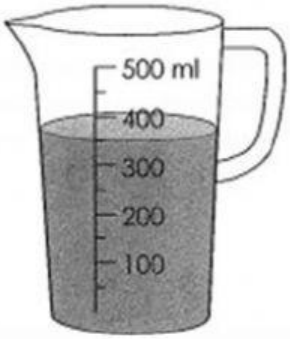

_____ ml

d)

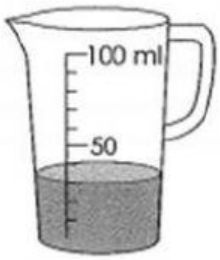

_____ ml

e)

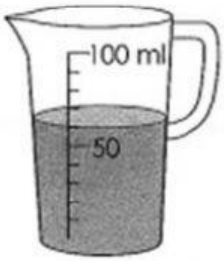

_____ ml

f)

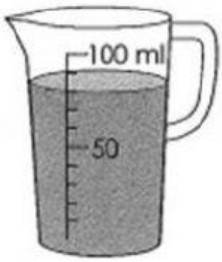

_____ ml

Exercise 7 Liters and Milliliters

1.

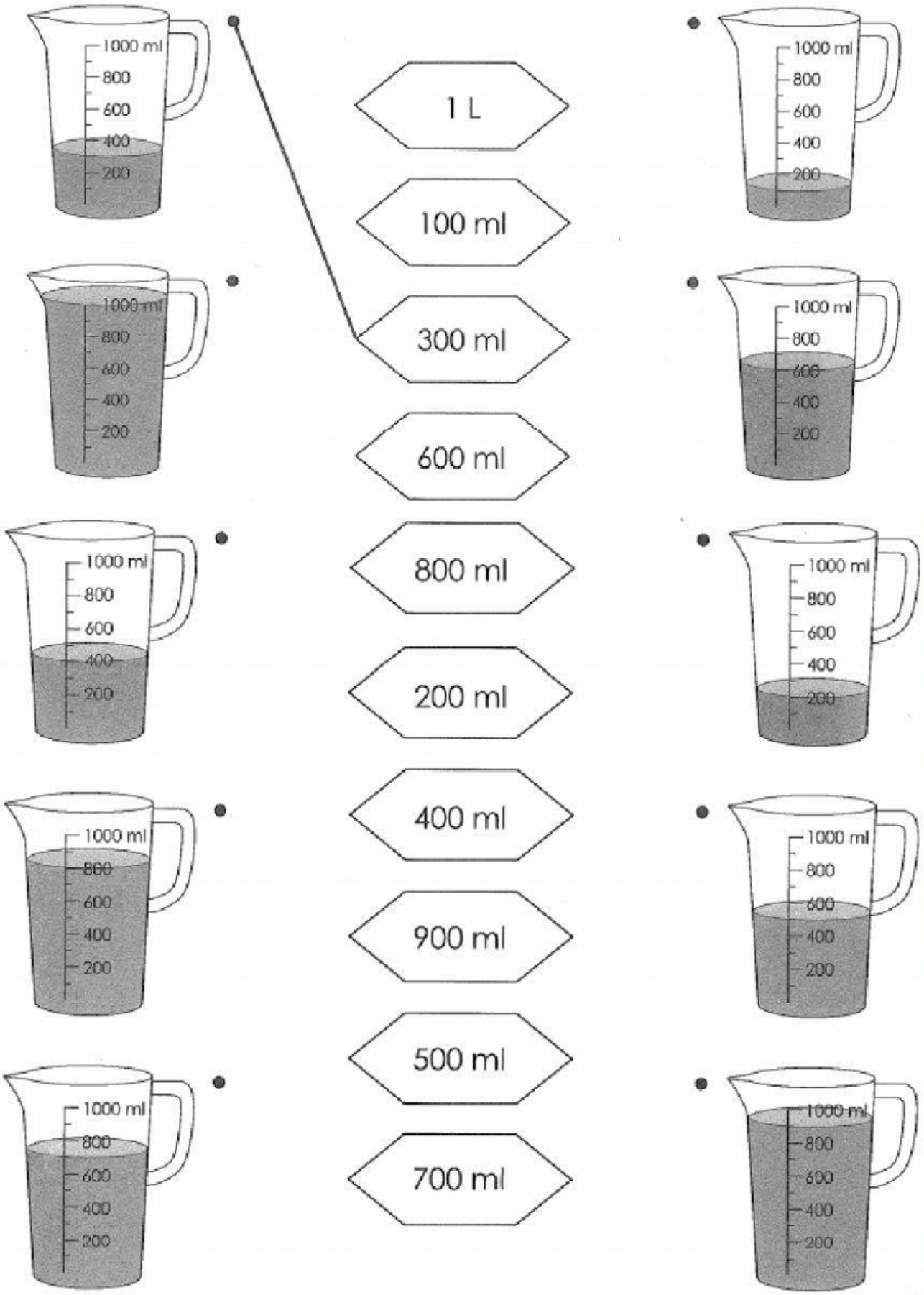

Match.