Sorting and Classifying

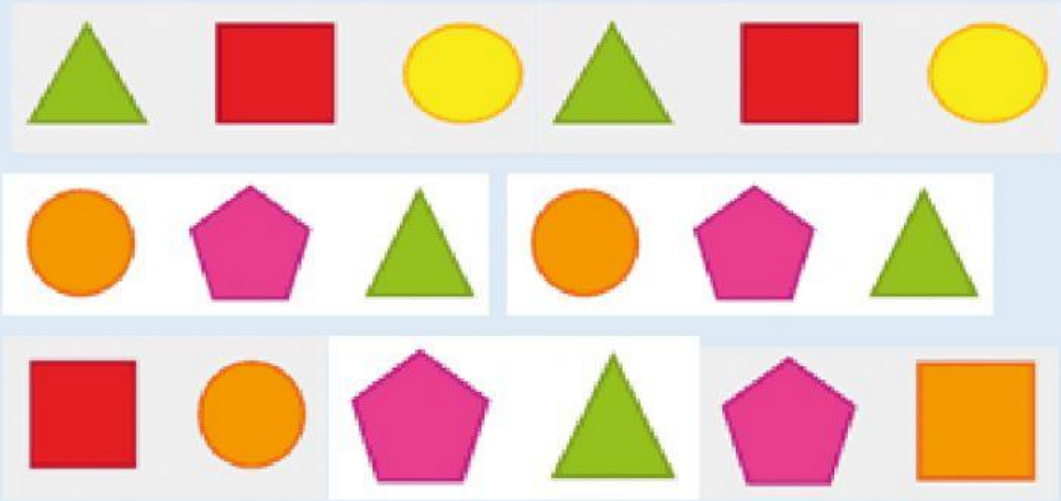

Drag each shape from above to complete the picture chart.

Shapes	Number of Shapes
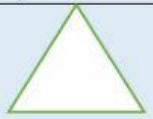	
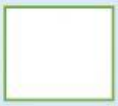	
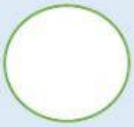	
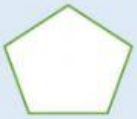	

Complete the sentences below based on the picture chart on the page before.

1. There are _____ triangles.

2. There are _____ squares.

3. There are _____ circles.

4. There are _____ pentagons.

5. There are _____ shapes in all.