ورقة عمل تفاعلية للصف الأول

مُدْ خَطاً بَين اَلعَددَ وَبَين الكَمِيَّة التى تمثله:

5 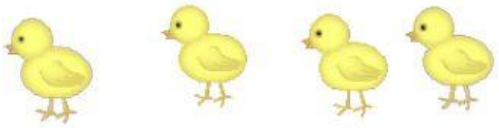

2 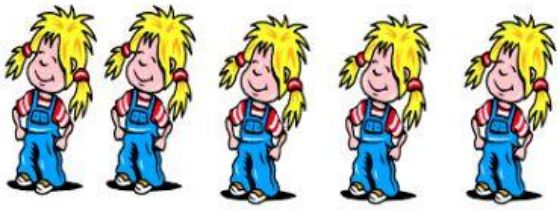

4 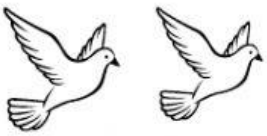

6 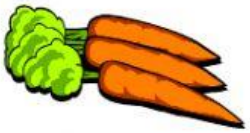

1 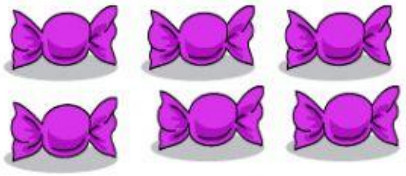

3 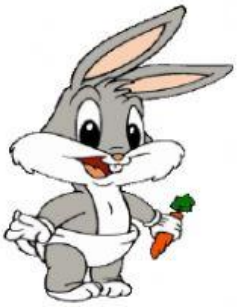

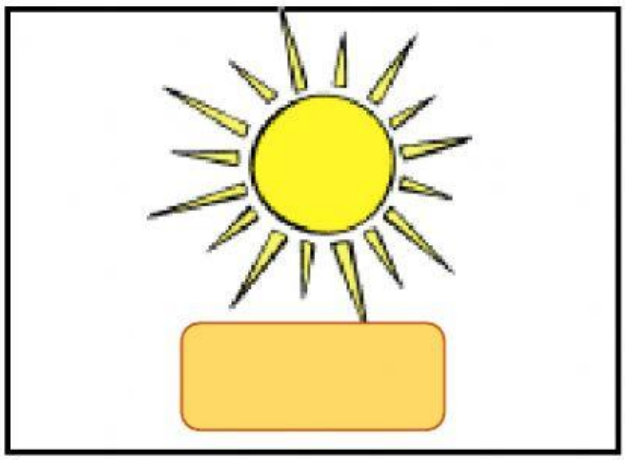

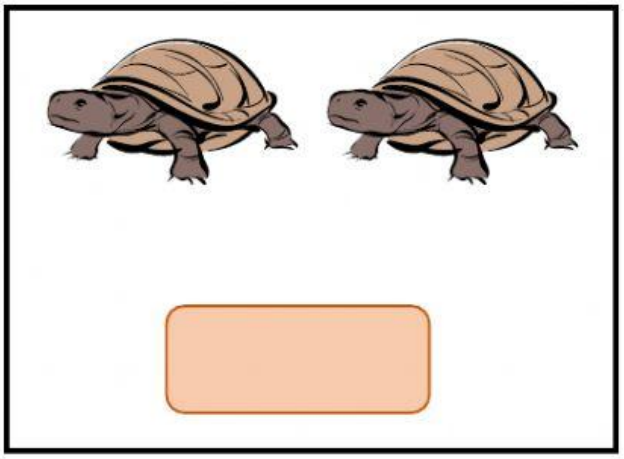

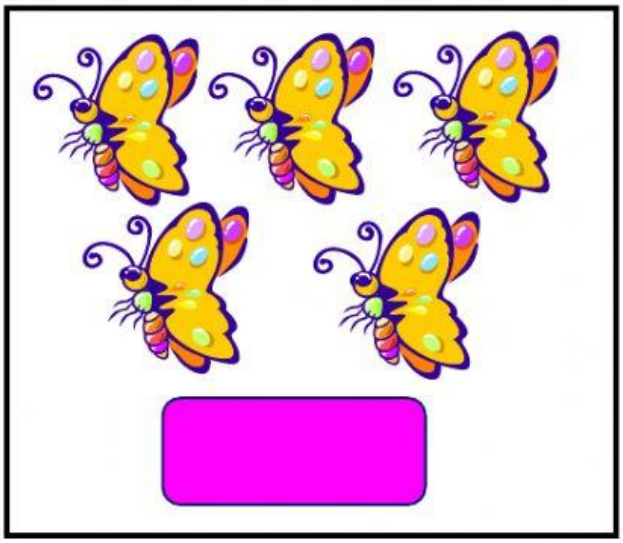

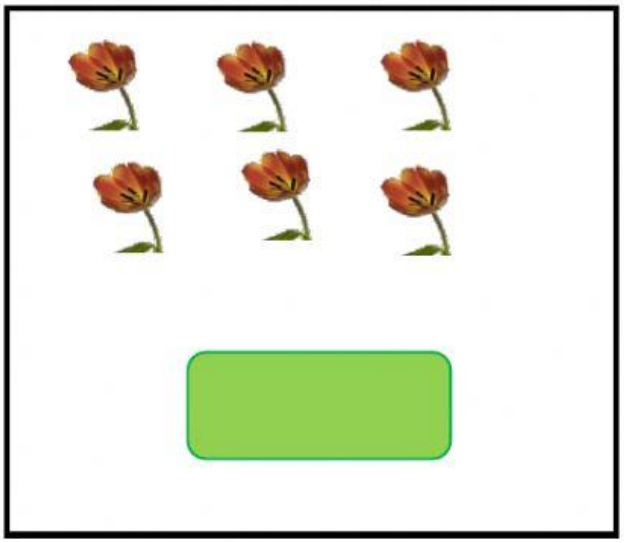

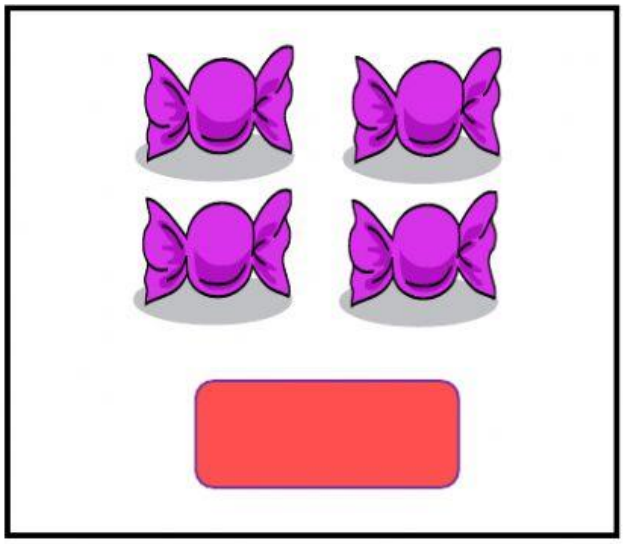

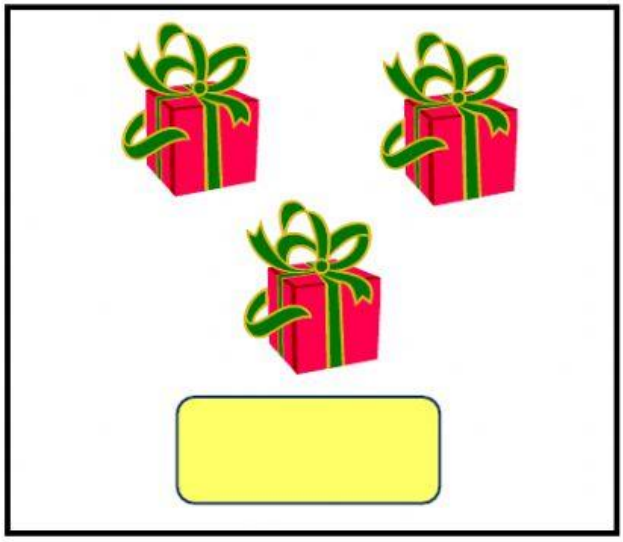

- **جُر العدد الى الكمية الملائمة له:**

6	5	4	3	2	1