9) QUANTOS DOCES APARECEM NA IMAGEM? MARQUE E CONTE.

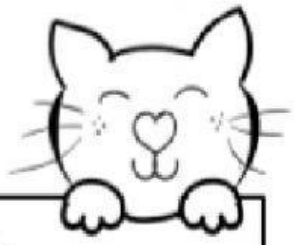

QUANTOS DOCES VOCÊ ENCONTROU? _____

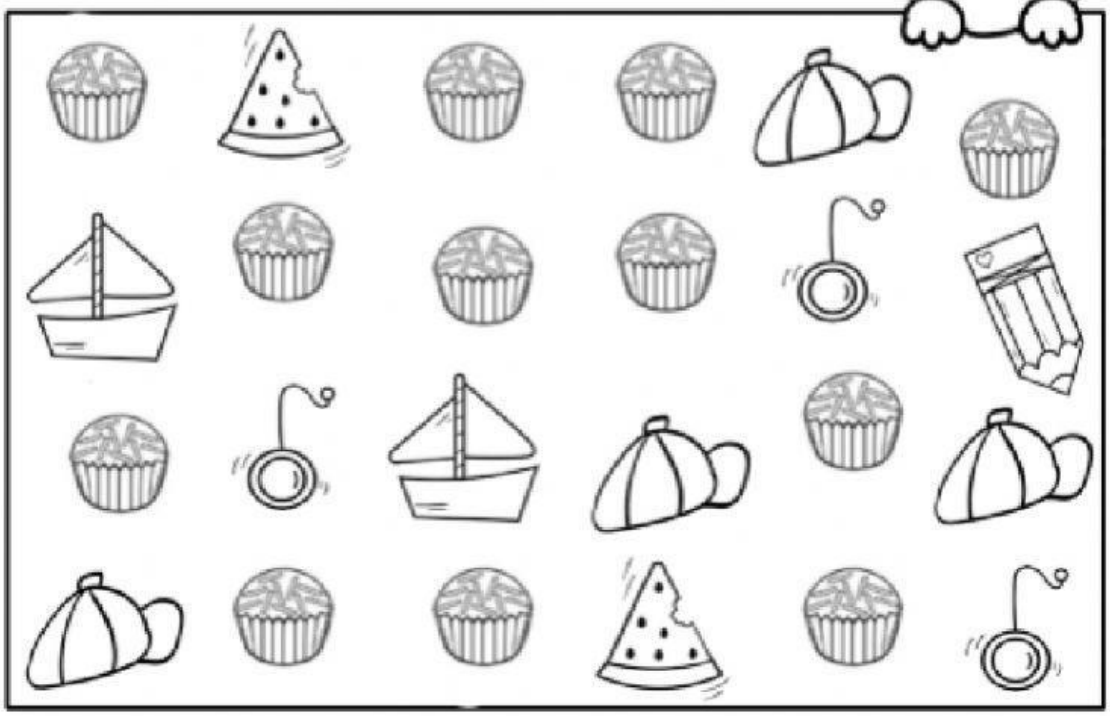

10)

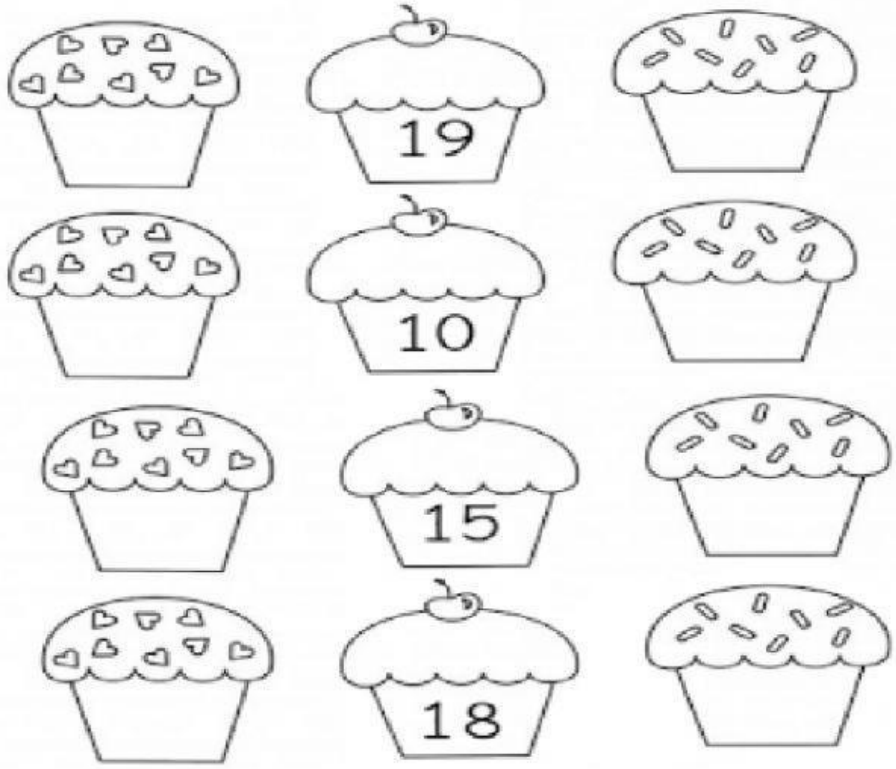

COMPLETE COM OS VIZINHOS.

12)

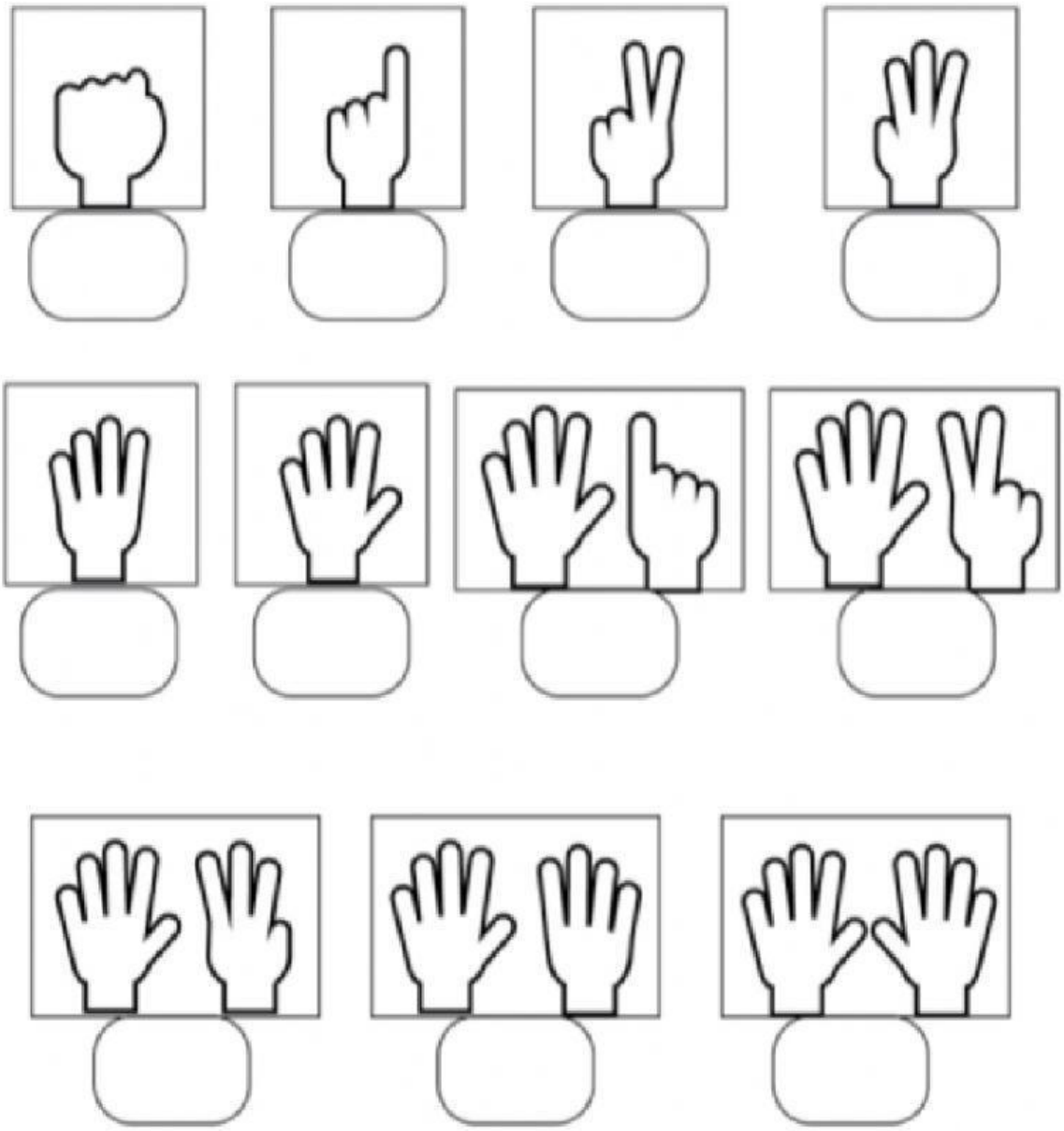

CONTE QUANTOS DEDINHOS ESTÃO LEVANTADOS E ANOTE.

13) AGORA VAMOS REPRESENTAR AS QUANTIDADES COM MONTINHOS E SOLTOS. ATENÇÃO! FAÇA ESSA REPRESENTAÇÃO NO SEU CADERNO.

15	
MONTINHOS	SOLTOS
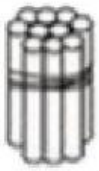	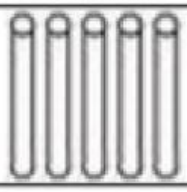

16	
MONTINHOS	SOLTOS

17	
MONTINHOS	SOLTOS

18	
MONTINHOS	SOLTOS

19	
MONTINHOS	SOLTOS

20	
MONTINHOS	SOLTOS

14)

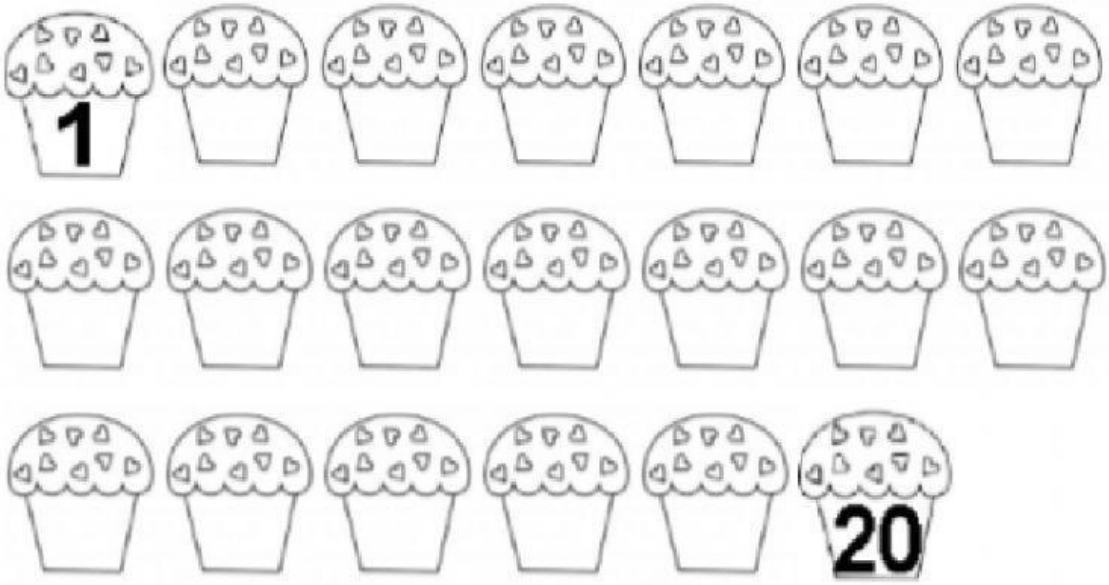

COMPLETE A SEQUÊNCIA.