MATHEMATICS

Look at the picture.

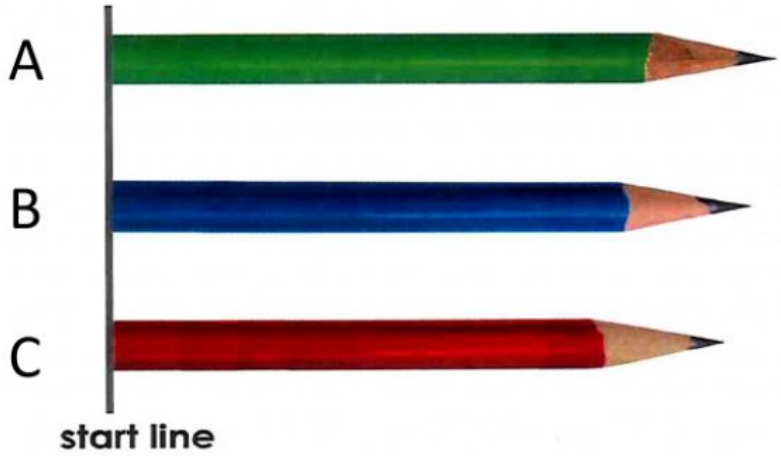

Which pencil is the longest? _____

Which tape is the shortest? _____

Look at the picture.

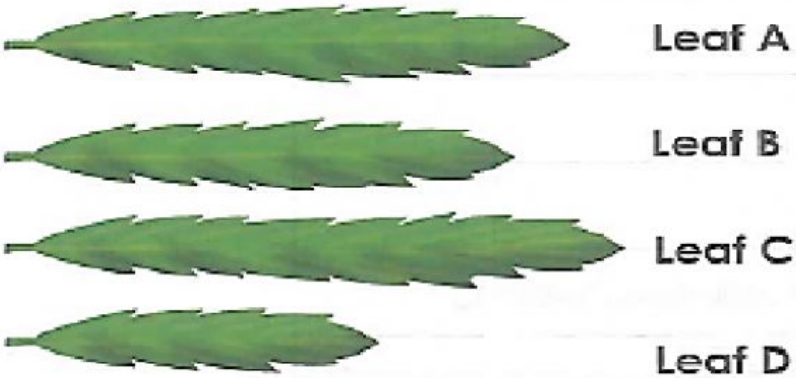

a) Which leaf is the shortest? _____

b) Which leaf is the longest? _____

c) Arrange the leaves in order.
Begin with the shortest.

_____, _____, _____, _____
(shortest)

MATHEMATICS

Look at the picture.

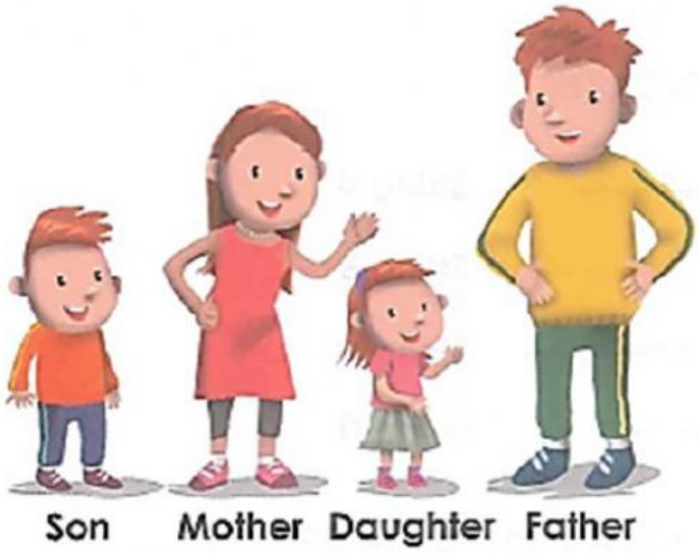

a) Who is the shortest?

b) Who is the tallest?

Look at the picture.

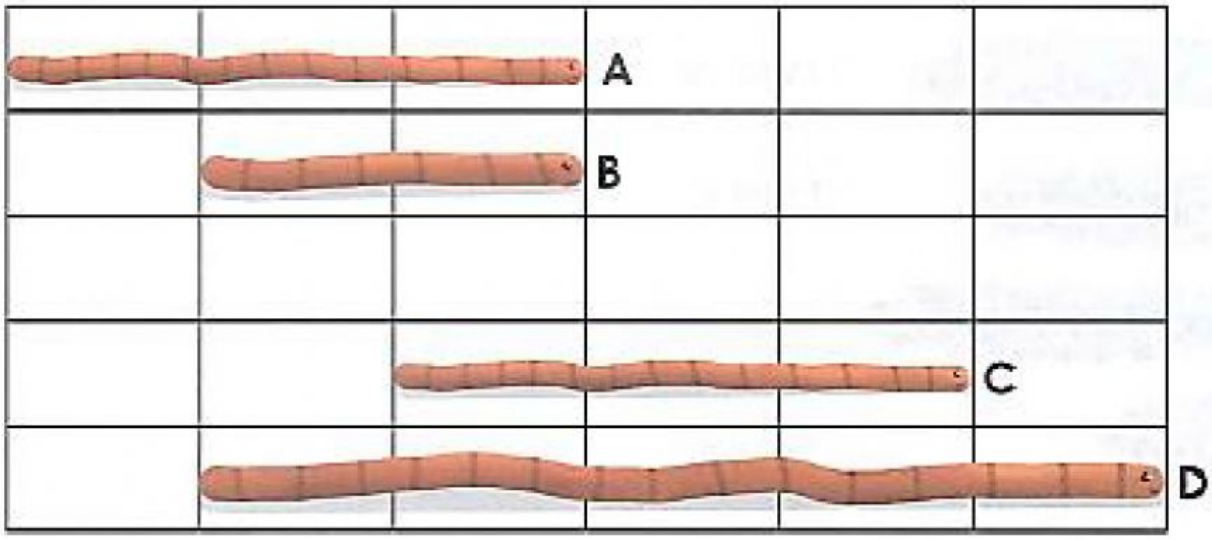

a) Which worm is the longest?

b) Which worm is the shortest?

c) Which worm is as long as Worm C?

MATHEMATICS

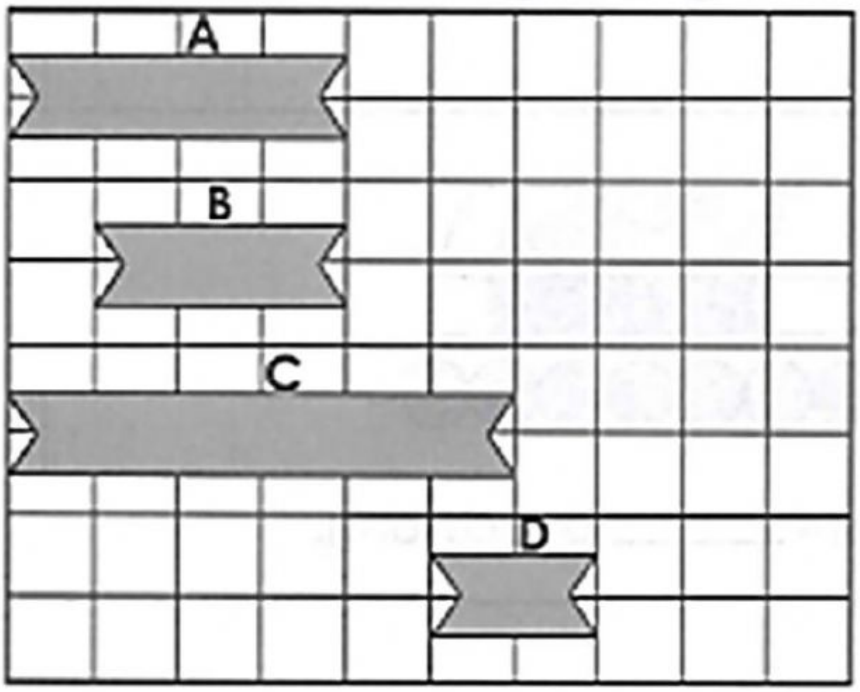

Fill in the blanks.

a) Ribbon _____ is the shortest.

b) Ribbon _____ is the longest.

c) Ribbon _____ is shorter than Ribbon B.

d) Arrange the ribbons in order.
Begin with the shortest.

_____, _____, _____, _____
(shortest)