ACTIVIDAD EN CLASE

TEMA: PLANO CARTESIANO

FECHA:.....

1.

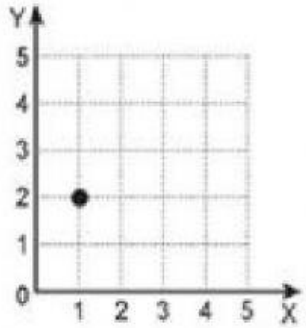

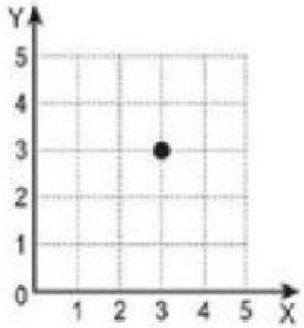

Escribe las coordenadas de los siguientes puntos:

_____ _____

2. Ubica los siguientes puntos en el plano cartesiano:

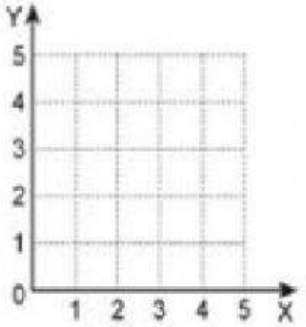

(2,4)

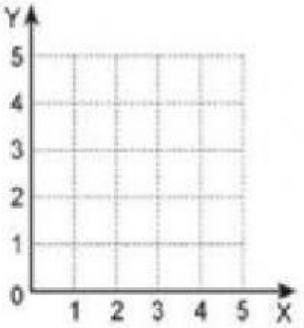

(0,2)

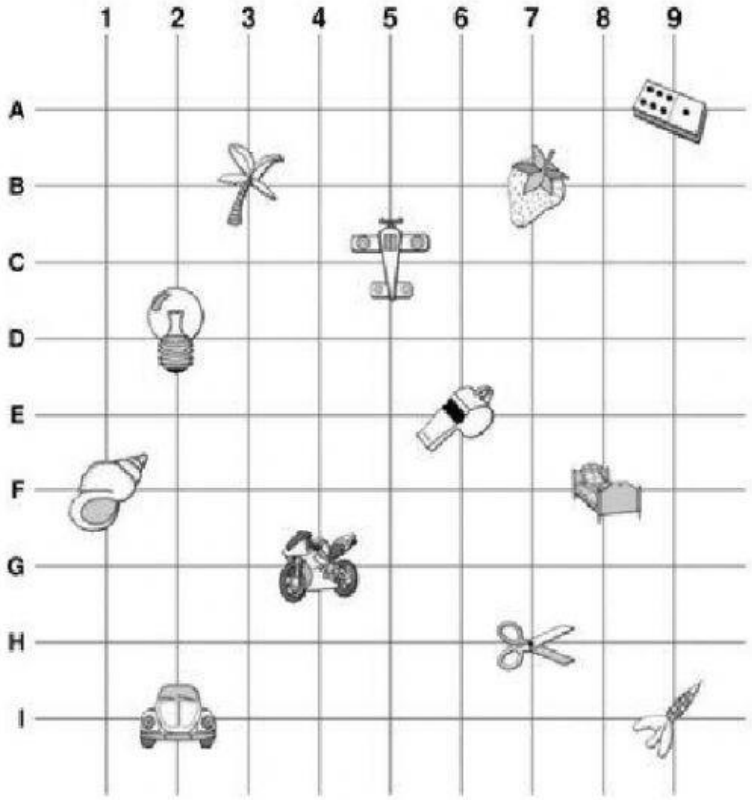
1 2 3 4 5 6 7 8 9
A
B
C
D
E
F
G
H
I

(___ , ___)	(___ , ___)	(___ , ___)
(___ , ___)	(___ , ___)	(___ , ___)
(___ , ___)	(___ , ___)	(___ , ___)
(___ , ___)	(___ , ___)	(___ , ___)