MATHS:

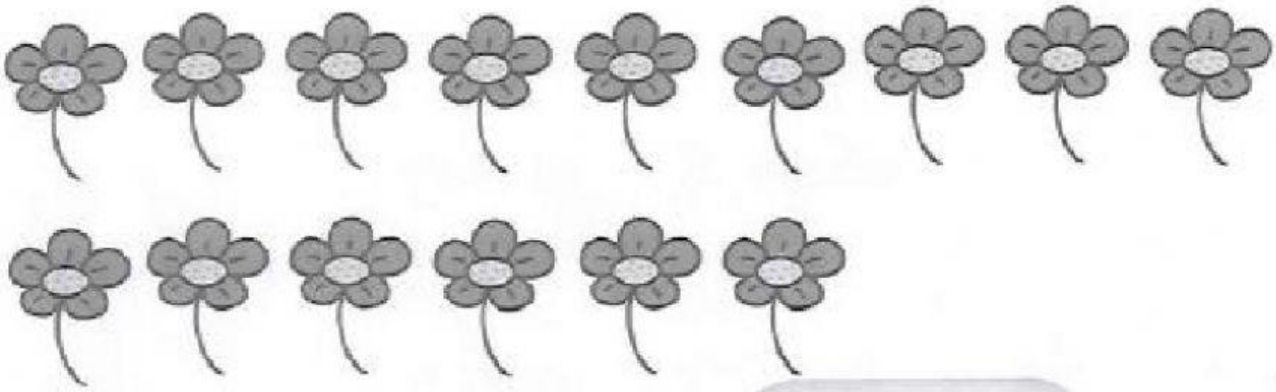

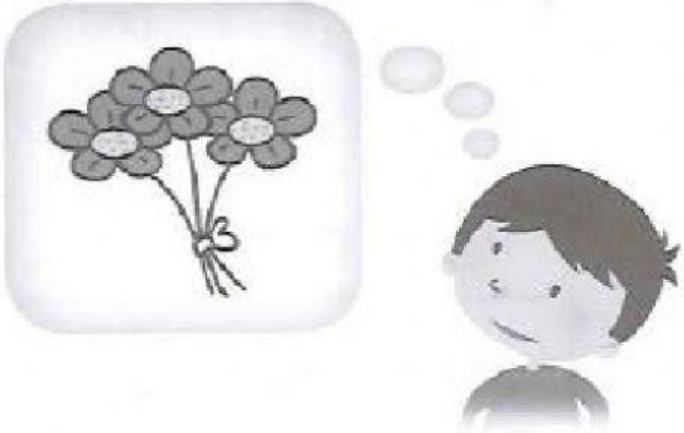

There are 15 flowers.
Tie 3 flowers in a bunch.
How many bunches are there?

There are _____ bunches.

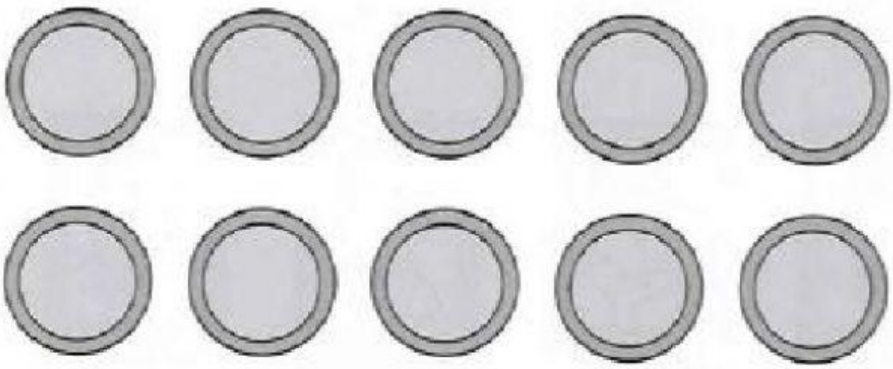

2 girls share 10 counters equally.
How many counters does each girl get?

MATHS:

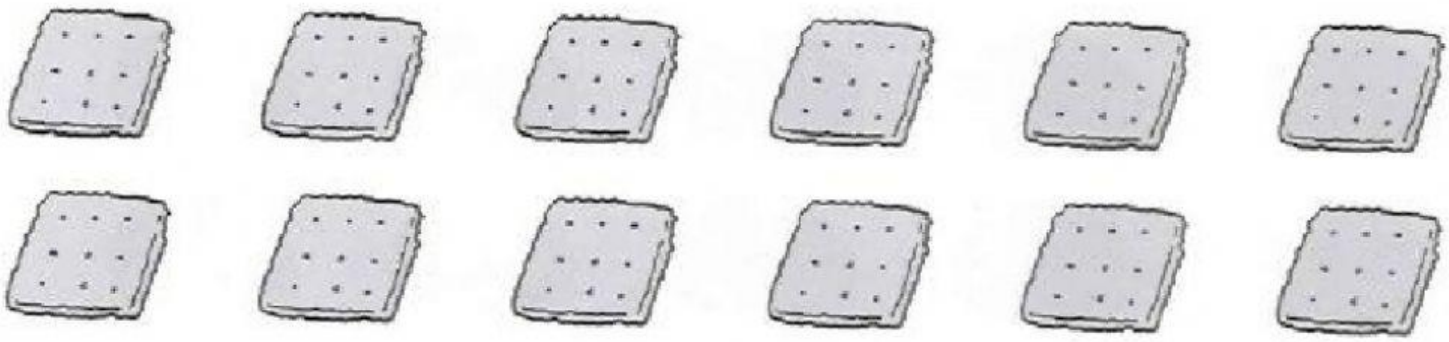

4 children share 12 crackers equally.
How many crackers does each child get?

Each child gets _____ crackers.

Click Here