MATHEMATICS

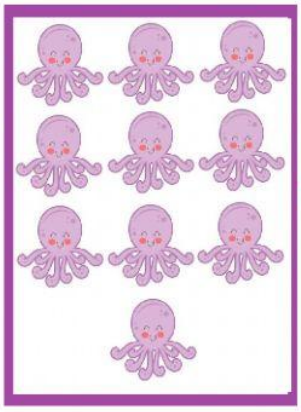

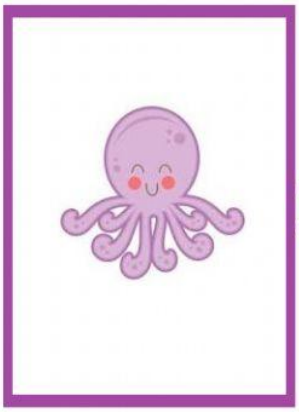

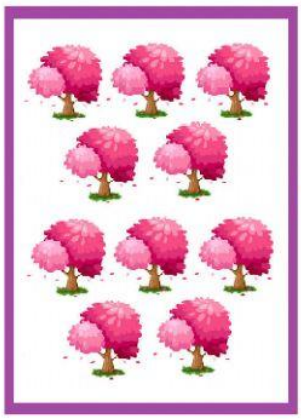

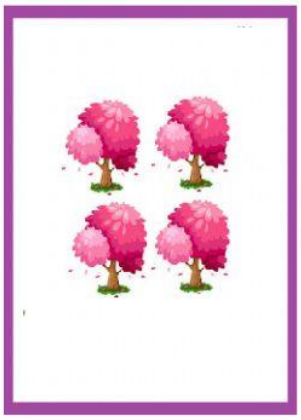

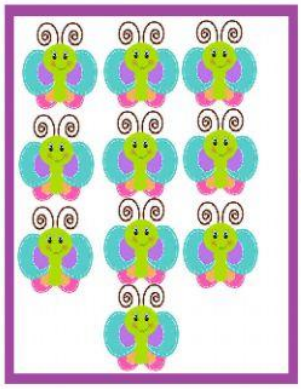

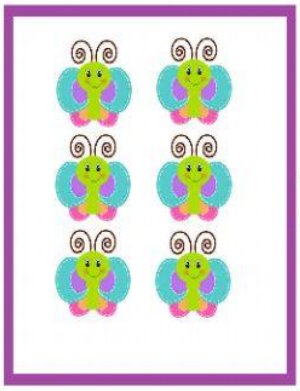

Find the difference. Drag your answer and drop it in the box.

6 4 9