Lindopark Primary: Mathematics: Grade 3 Term 2: Week 9: Home test: Friday

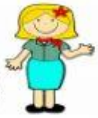

1. Count the coins

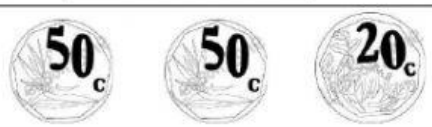	=
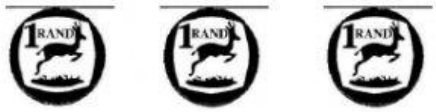	=
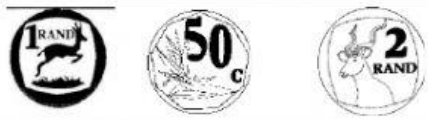	=
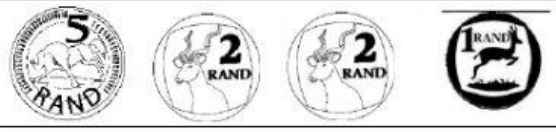	=
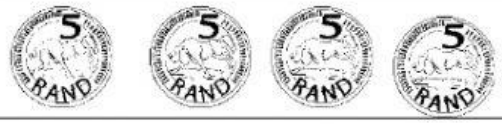	=

2. Count the money

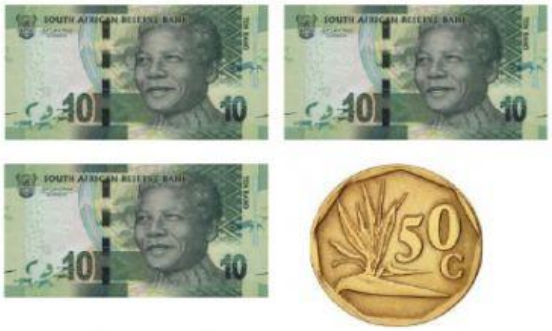	R_____,_____
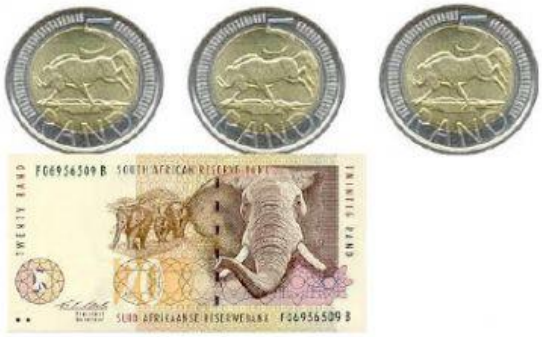	R_____,_____

3. Answer the following word problem:

It costs R20 to make 10 biscuits.

How much will it cost to make_____ 5 biscuits?