mcm (40,65) = ☐

40	☐
☐	☐
☐	☐
☐	☐
☐	

65	☐
☐	☐
☐	
☐	

mcd (40,65) = ☐

40	☐
☐	☐
☐	☐
☐	☐
☐	

65	☐
☐	☐
☐	
☐	

mcm(30 , 60)=

30	

60	

mcd(30 , 60)=

30	

60	