UNIT 1: Whole Numbers 1
Lessons: 1, 2, 3, 4, 5

Name: _____ **Date:** _____

Q1. Count and write the number in the box.

a.

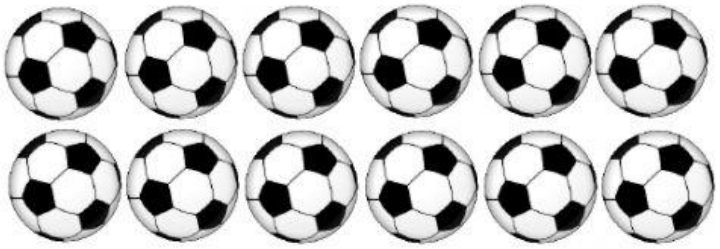

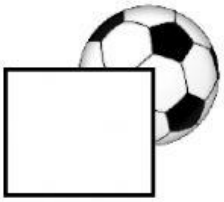

b.

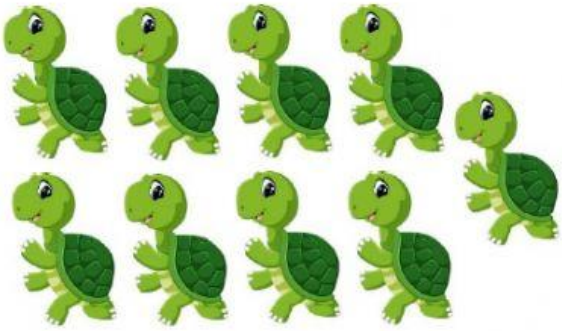

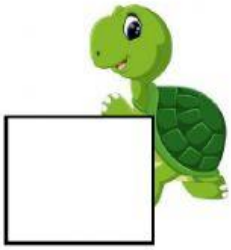

c.

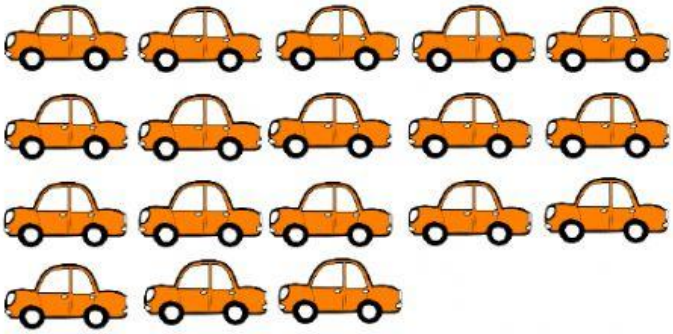

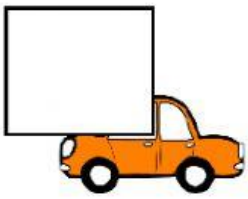

Q2.

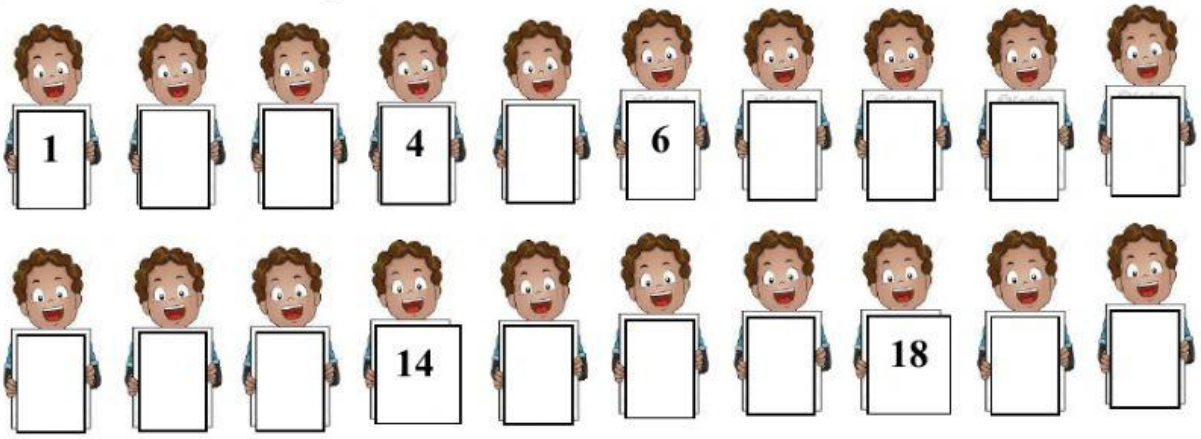

Fill in the missing numbers.

Q3.

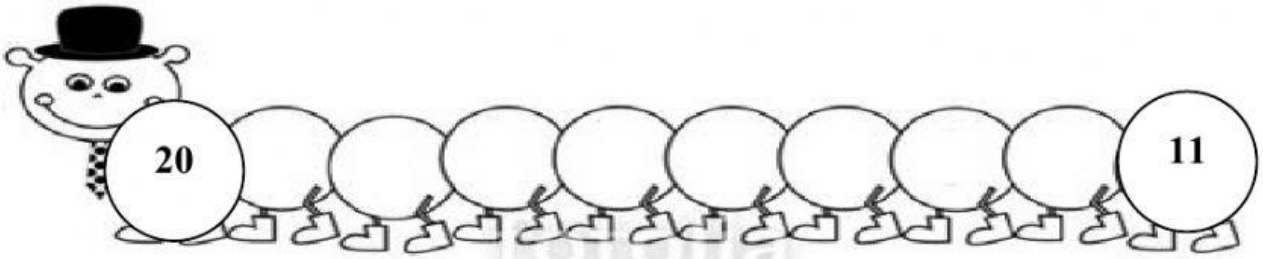

Write backward counting from 20 – 11.

Q4. Count in 2s and write the correct answer.

a.

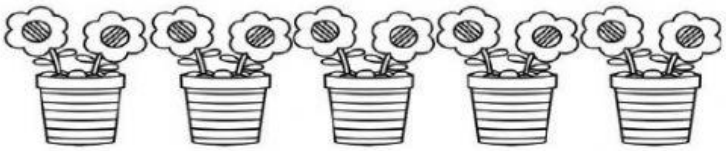

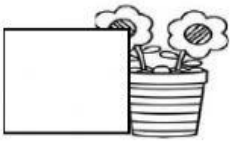

How many flowers are there?

b.

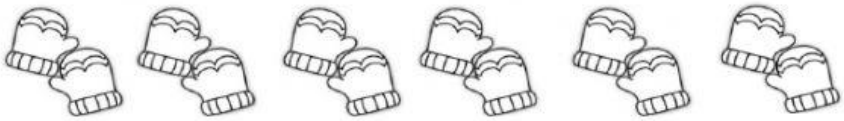

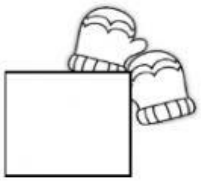

How many mittens are there?