Colegio San Ignacio
Sexto Grado _____
Nombre y Apellido: _____

ACTIVIDAD

Completa la información solicitada. Toma en cuenta el valor de cada cubo.

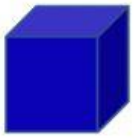

= 1 cm^3

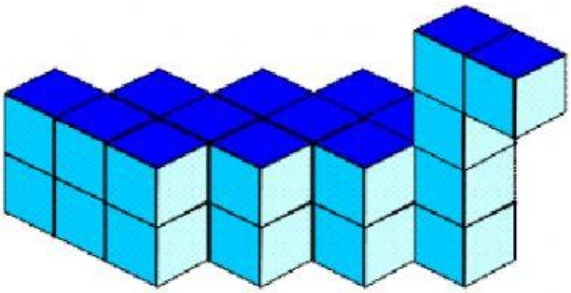

_____ cm^3

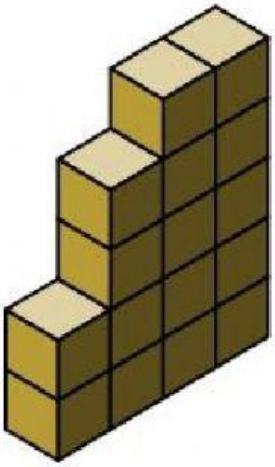

_____ cm^3

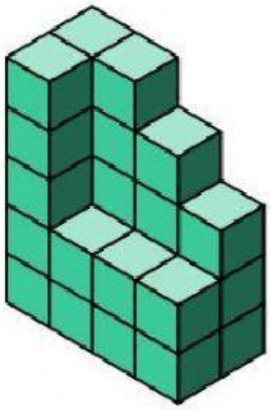

$\boxed{}$ cm^3

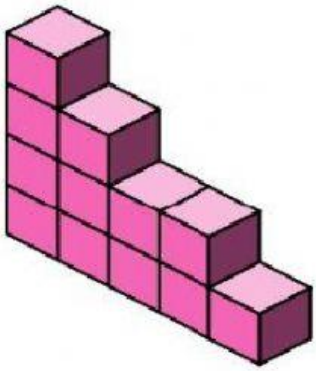

$\boxed{}$ cm^3

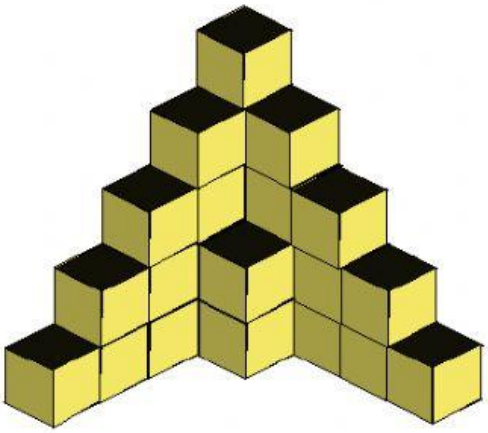

$\boxed{}$ cm^3

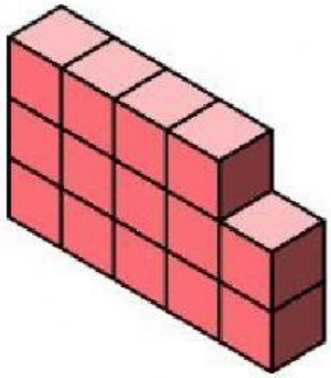

$\boxed{}$ cm^3

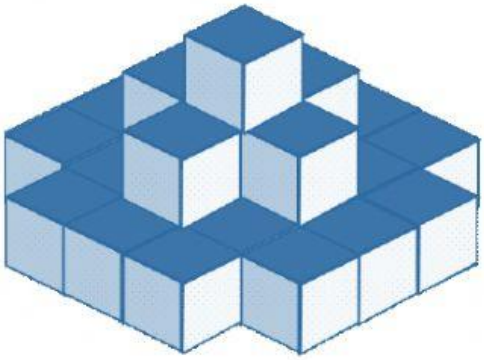

$\boxed{}$ cm^3

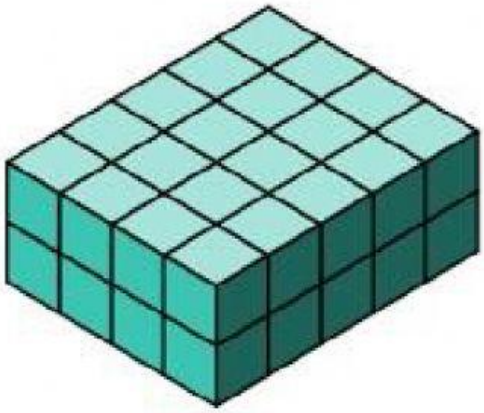

$\boxed{}$ cm^3

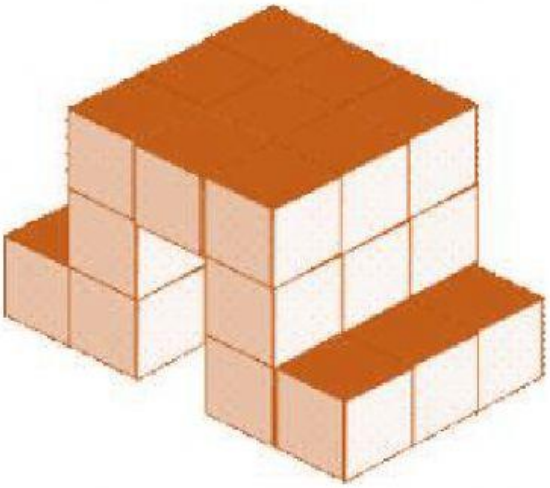

$\boxed{}$ cm^3

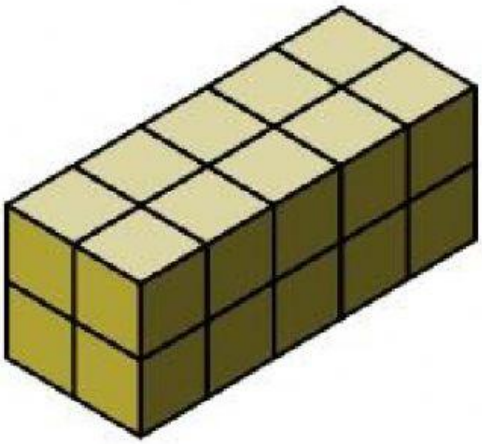

$\boxed{}$ cm^3