Look at the pictograph below

Plants At Home	**Number of Children**
Flowers 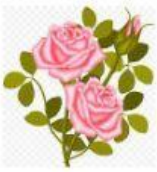	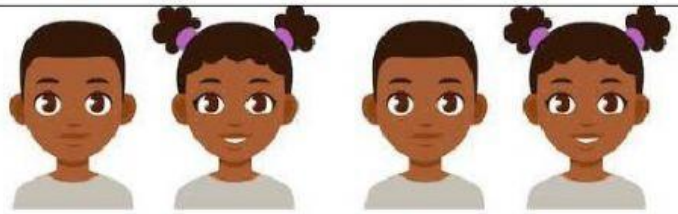
Trees 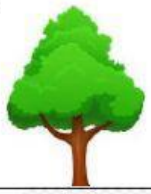	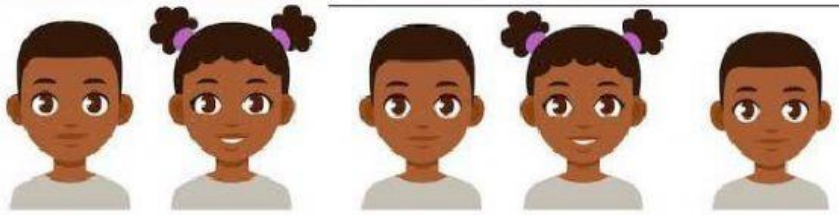
Shrubs 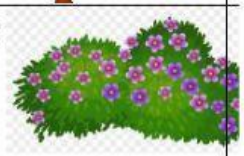	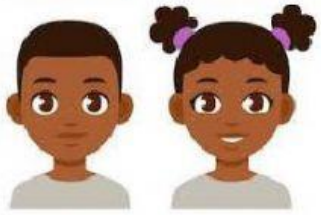
Bush 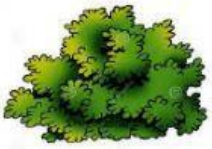	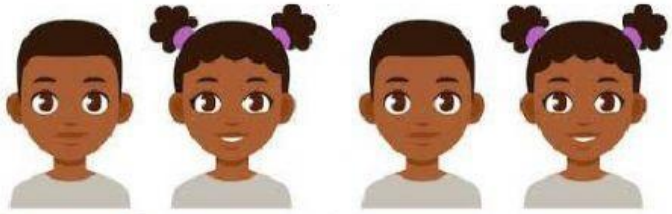
Vines 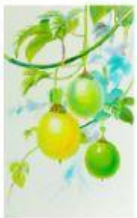	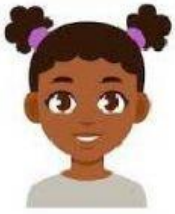

Use the pictograph to complete the sentences.

1. _____ children have bush at home.

2. _____ and _____ have the same number of children.

3. There are _____girls and _____boys in the class.

Choose the correct answer

4. (Flowers, Vines)_____ has the least number of children.

5. (Trees, Shrubs)_____ has the most number of children.