Count the candles on each cake.
Match with the correct number.

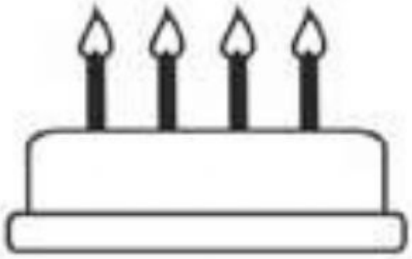

2

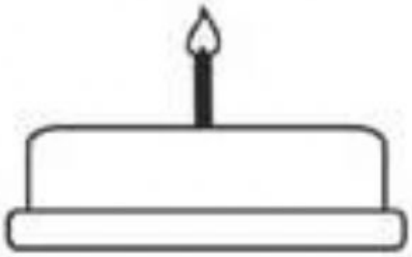

4

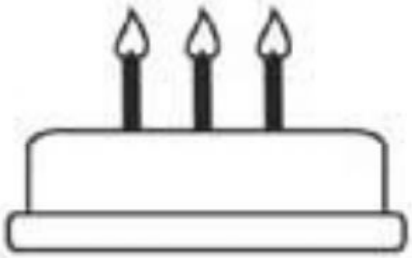

5

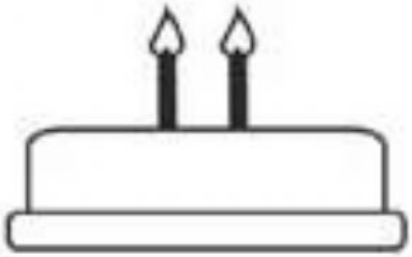

1

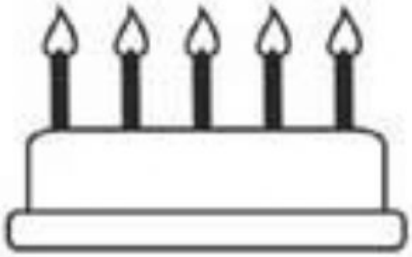

3