NOMBRE: _____

SUMA:

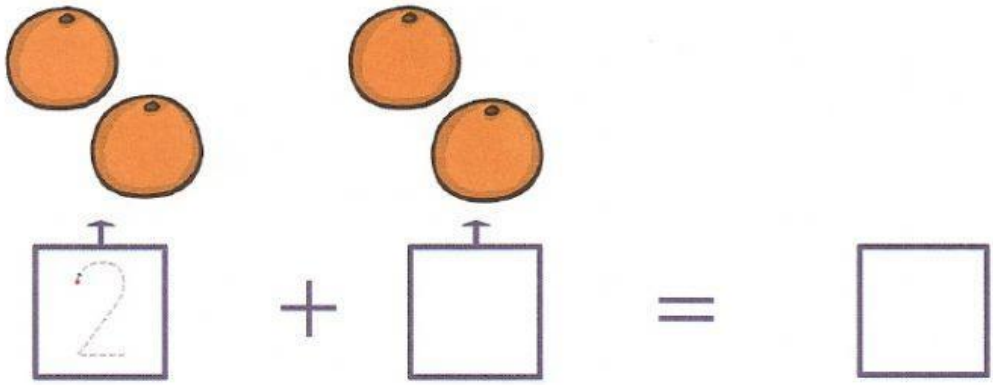

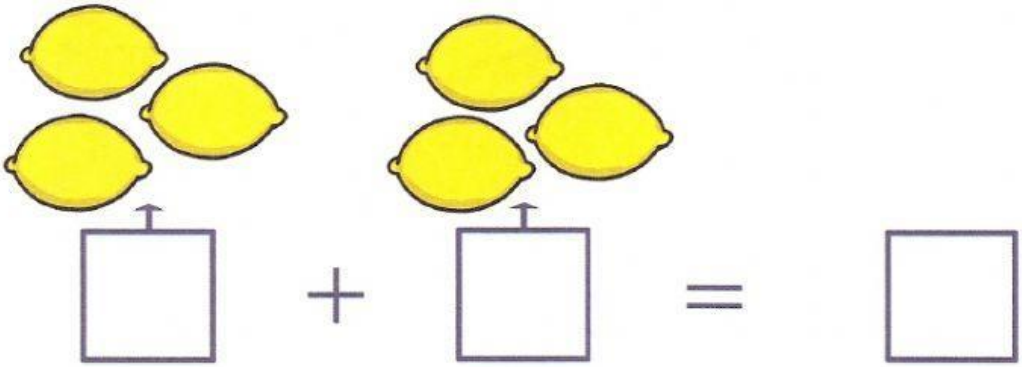

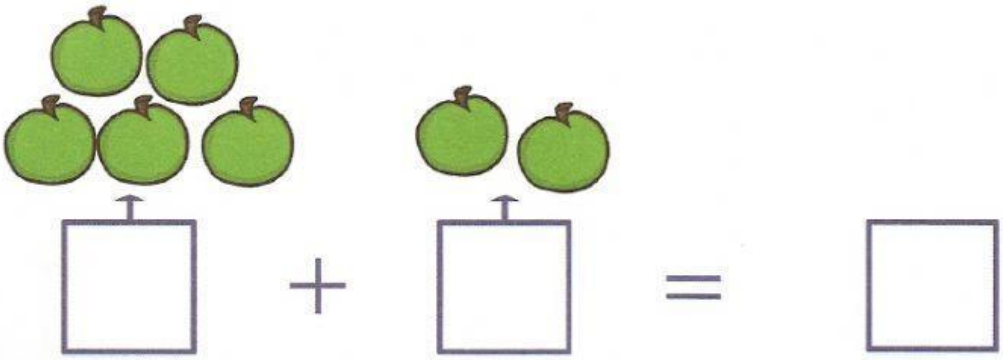