NOMBRE.....

Restas: completa, tacha y calcula cuántos quedan.

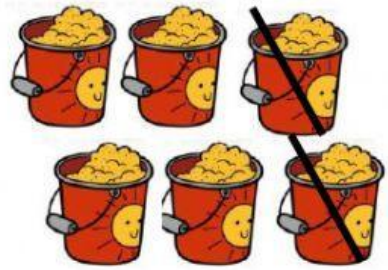

- 2 =

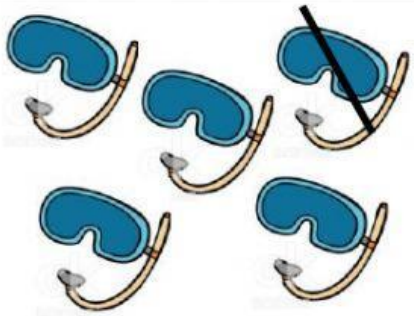

- 1 =

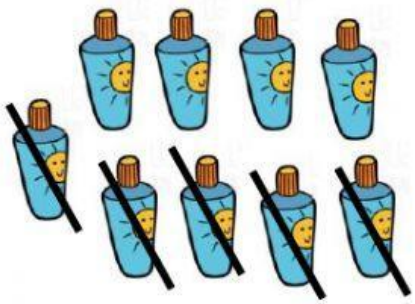

- 5 =

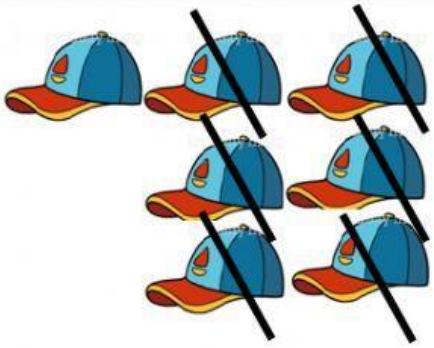

- 6 =

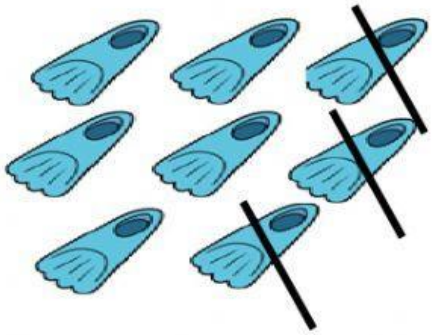

- 3 =

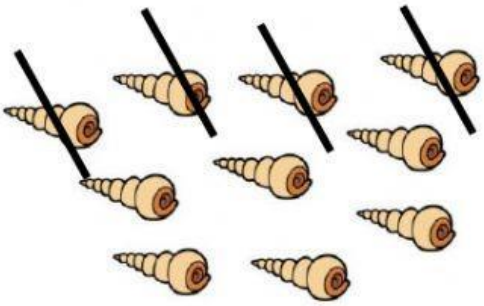

- 4 =