PRUEBA DIAGNÓSTICA

Completa la secuencia

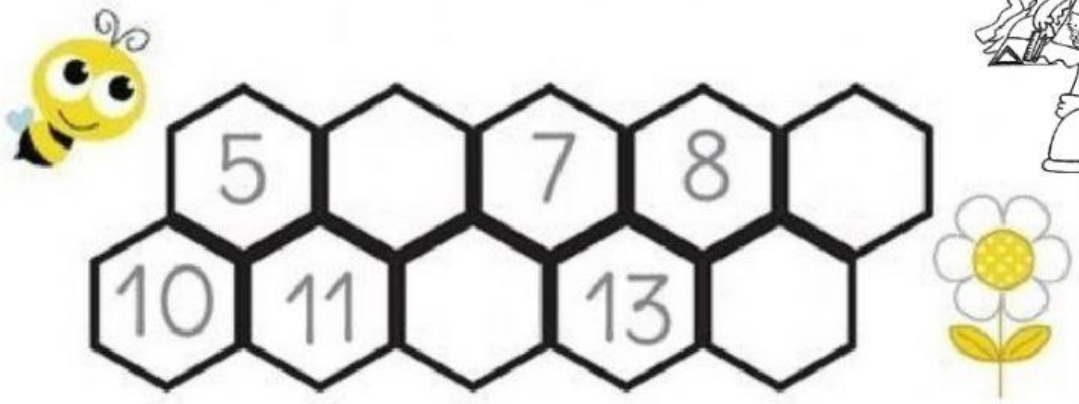

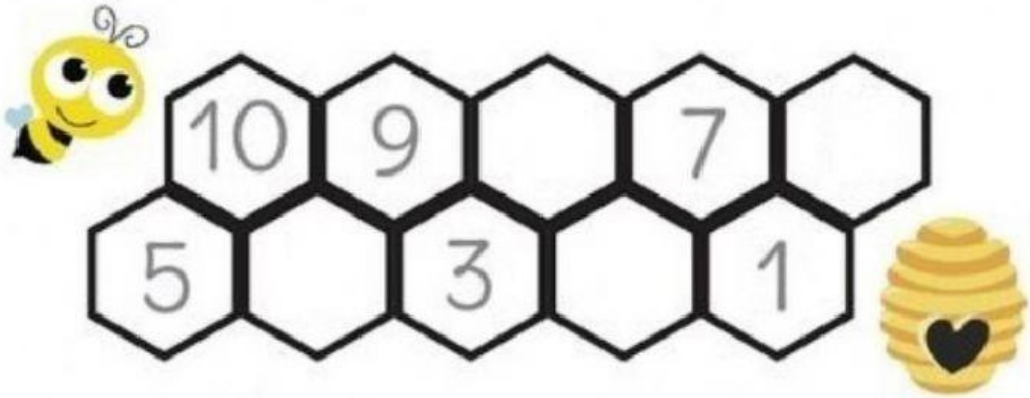

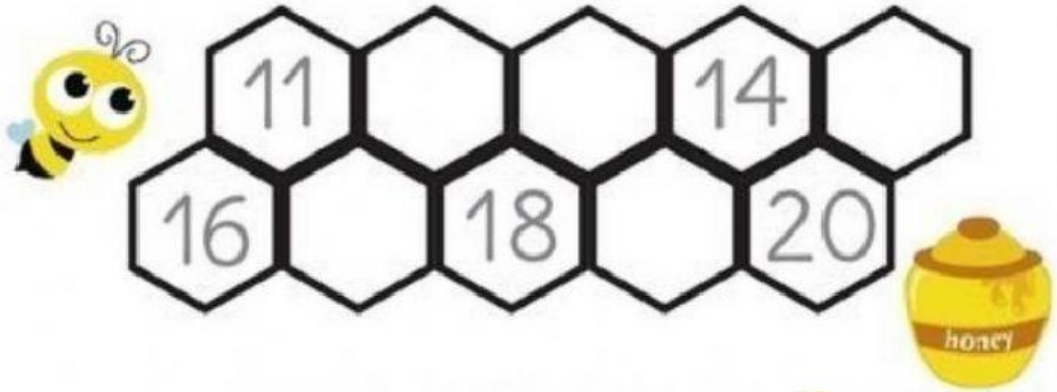

LIVEWORKSHEETS

señalo la cantidad correcta

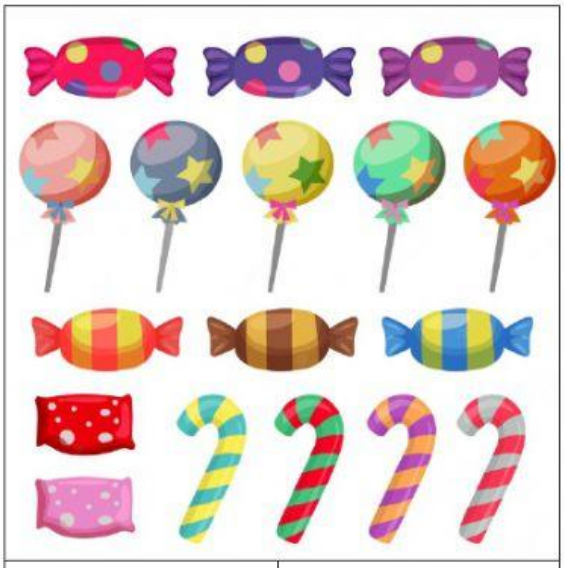

17	18

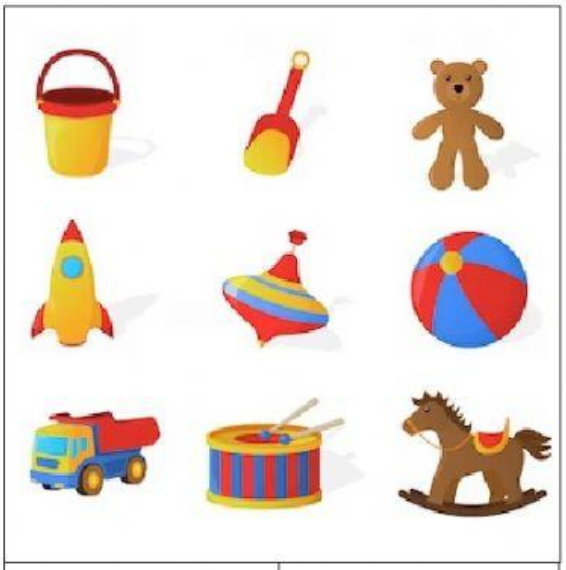

9	10

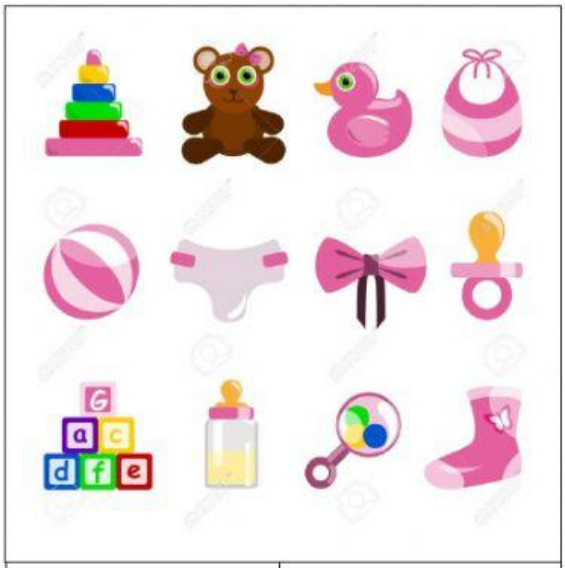

12	18

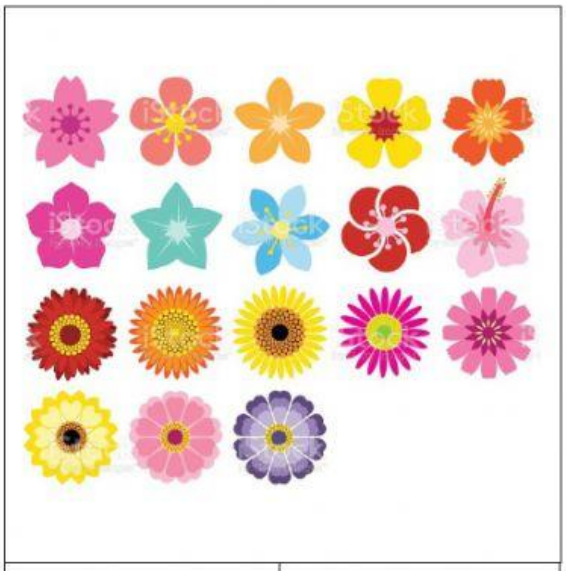

18	19

LIVEWORKSHEETS

Escucho y marco si el numero es correcto o no

12	9	18
X ✓	X ✓	X ✓

7	13	9
X ✓	X ✓	X ✓

15	19	6
X ✓	X ✓	X ✓

LIVEWORKSHEETS

Escribo las familias de 30, 50, 70 y 90

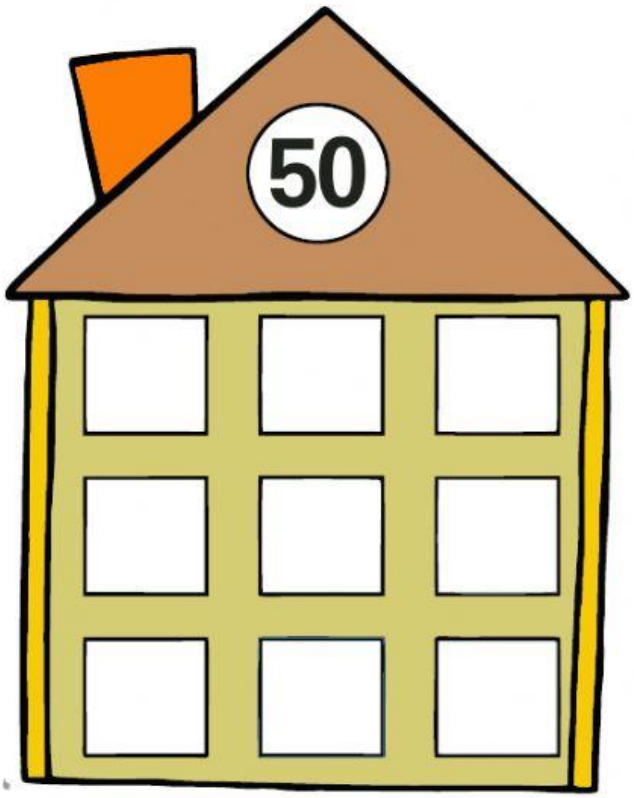

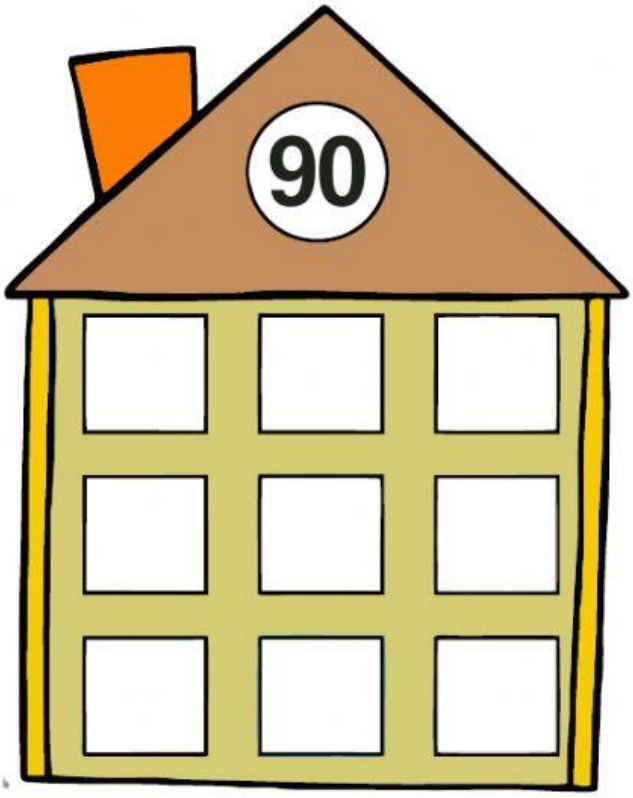

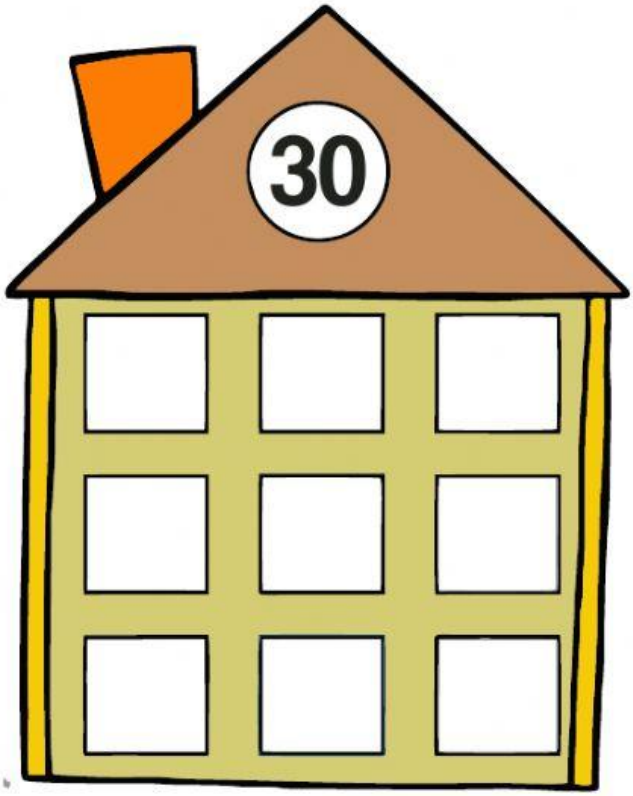

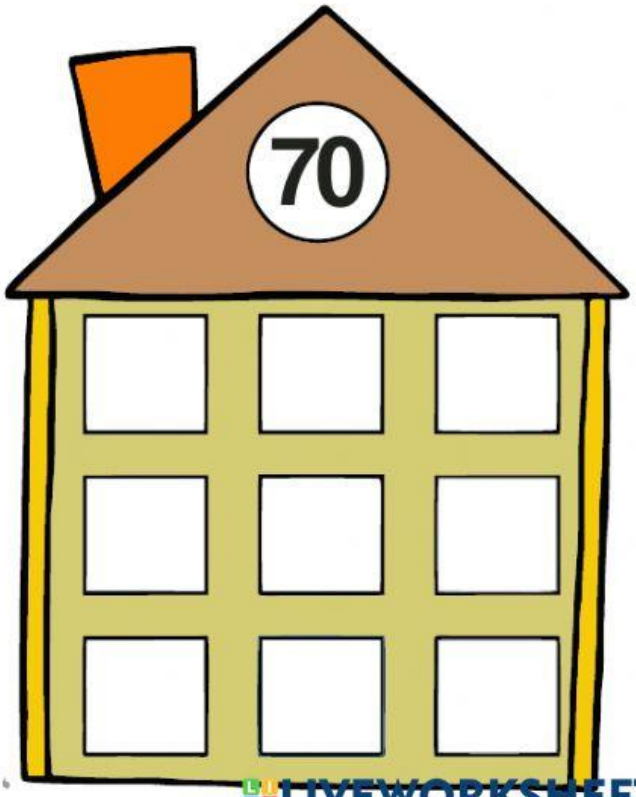

LIVEWORKSHEETS

Completo las secuencias

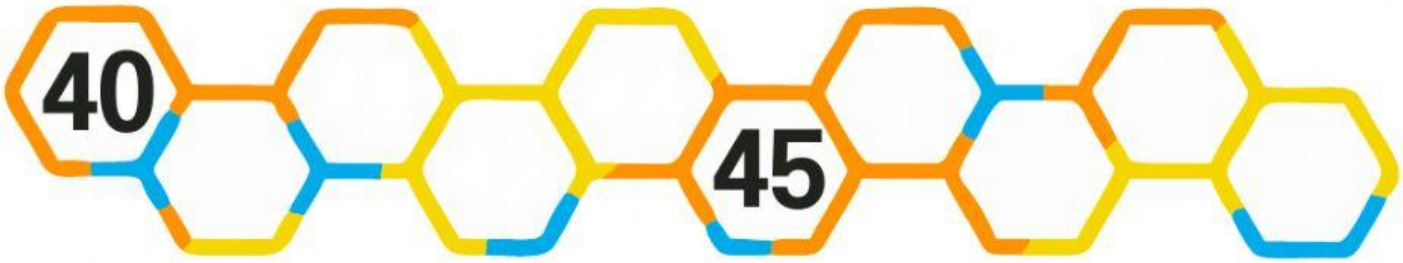

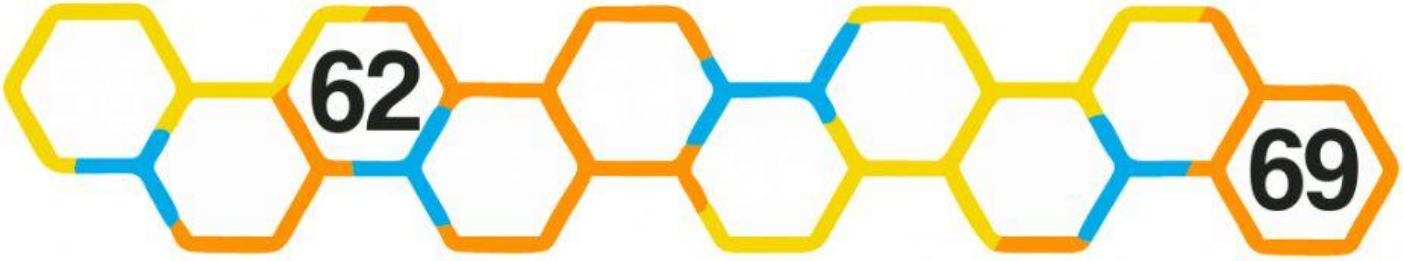

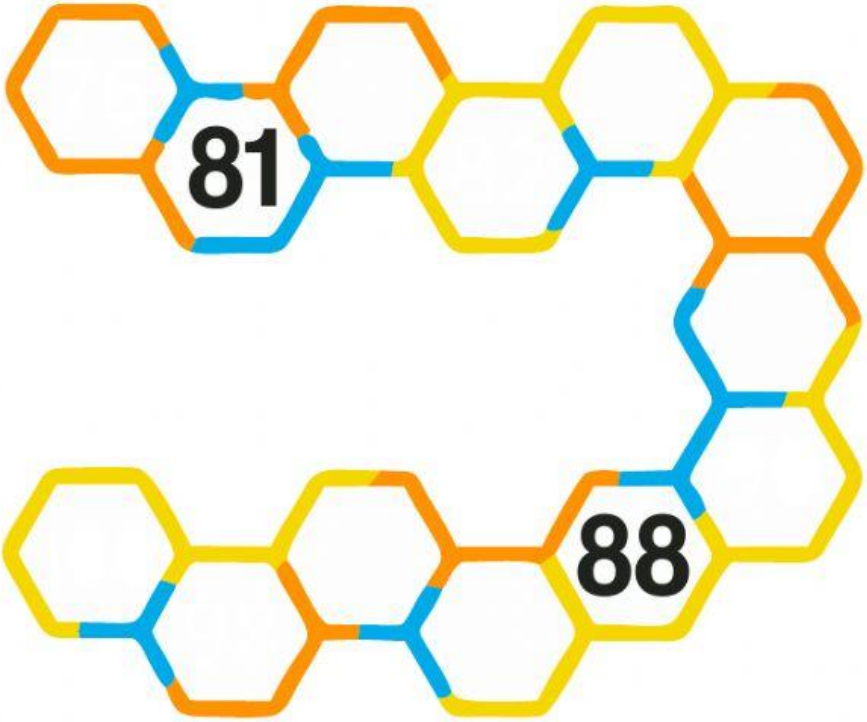

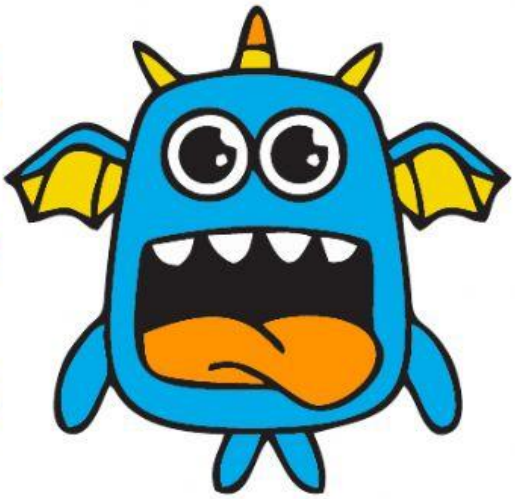

LIVEWORKSHEETS

Escribo el número anterior y posterior

Anterior		Posterior
	45	

Anterior		Posterior
	78	

Anterior		Posterior
	50	

Anterior		Posterior
	61	

Anterior		Posterior
	33	

Anterior		Posterior
	18	

Anterior		Posterior
	90	

Anterior		Posterior
	98	

Anterior		Posterior
	31	

Anterior		Posterior
	55	

Anterior		Posterior
	20	

Anterior		Posterior
	49	

LIVEWORKSHEETS

Cuento las unidades y las decenas y escribo el número.

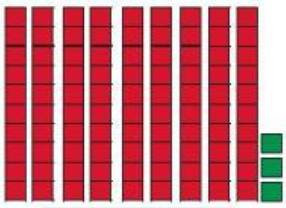

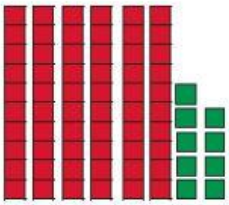

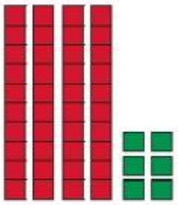

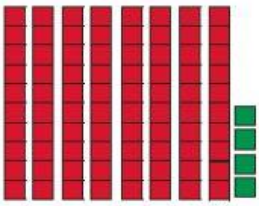

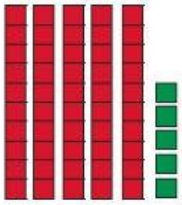

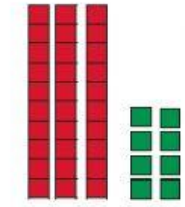

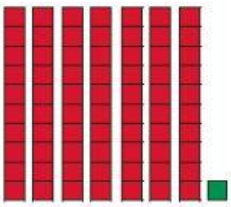

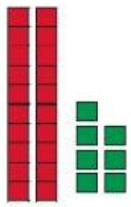

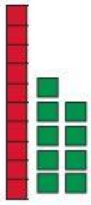

LIVEWORKSHEETS