What time is it? *(Write the time in two ways)*

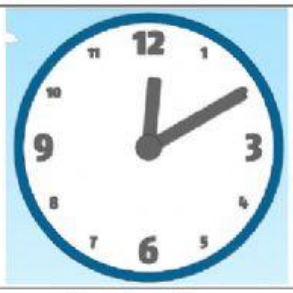	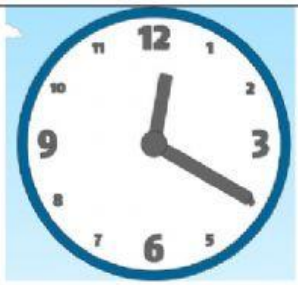	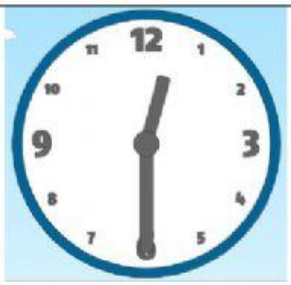	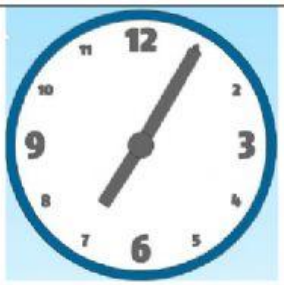
Twelve ten **Ten past twelve**			
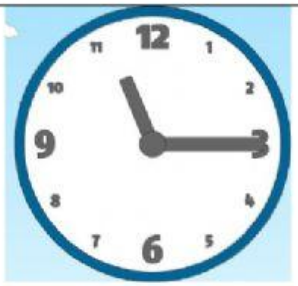	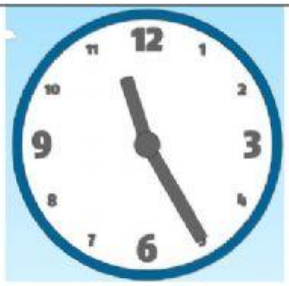	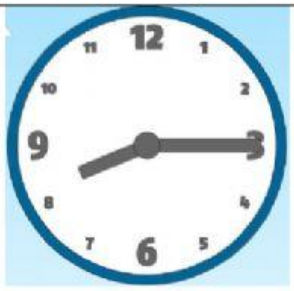	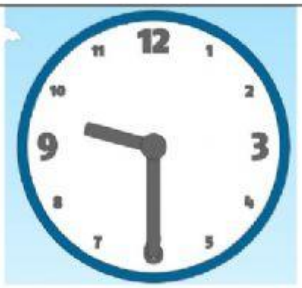

LIVEWORKSHEETS

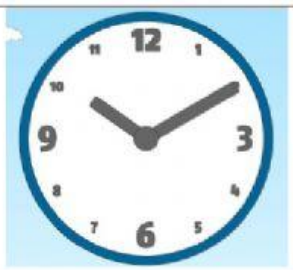	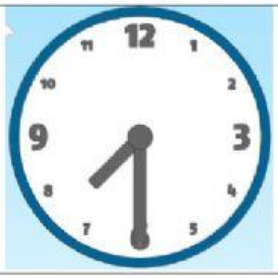	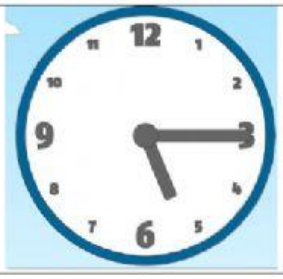	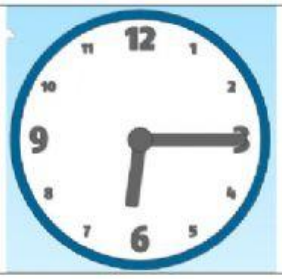

LIVEWORKSHEETS