POČÍTÁNÍ S DOMINEM

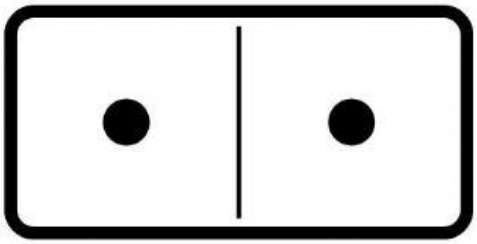

1 + 1 = ☐

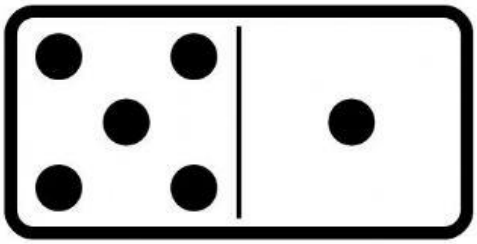

5 + 1 = ☐

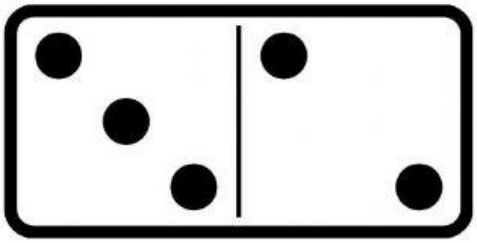

3 + 2 = ☐

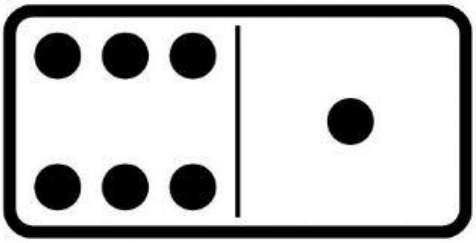

6 + 1 = ☐

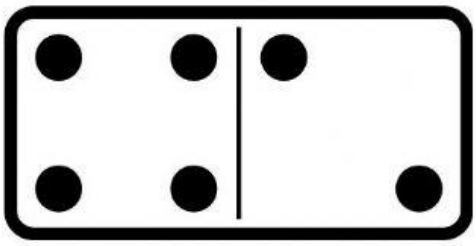

4 + 2 = ☐

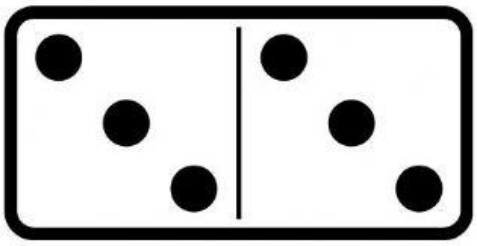

3 + 3 = ☐

LIVEWORKSHEETS