COMPUTER STUDIES TEST

PROGRAMMING 3RD GRADE

1.

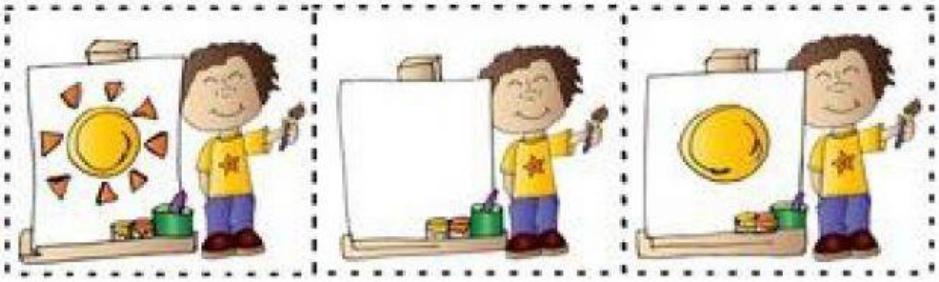

Algorithm: Drag the pictures in the correct order.

1	2	3

2.

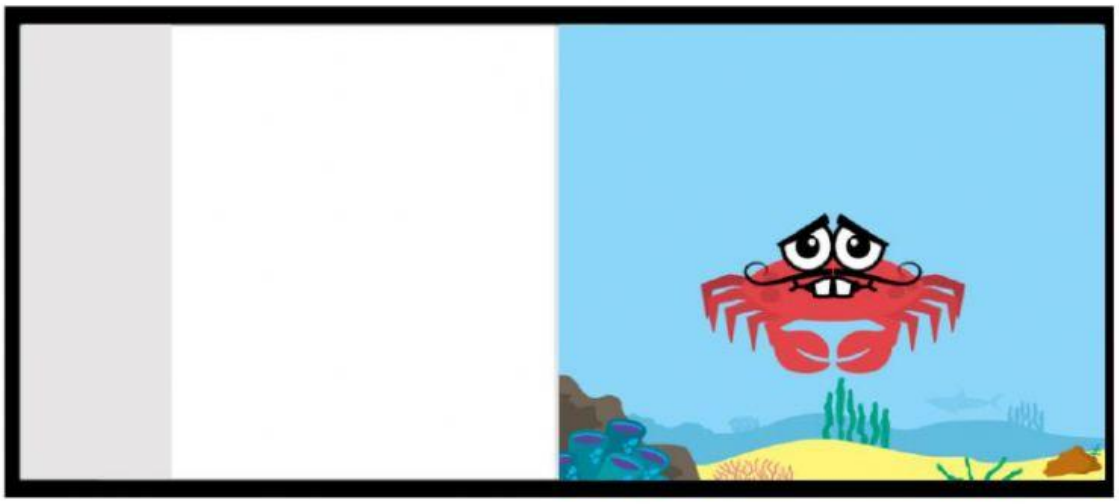

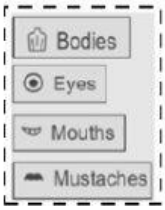

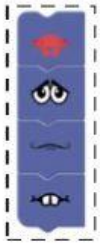

Drag the Blocky environment missing parts to the correct place

LIVEWORKSHEETS

3.

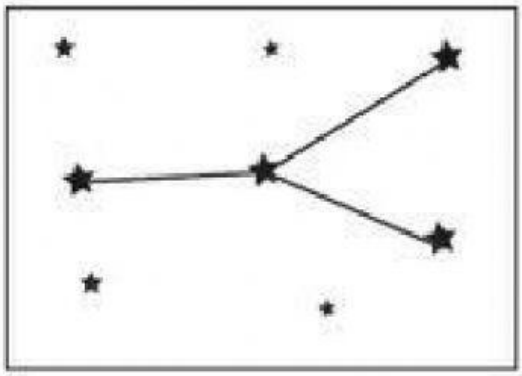

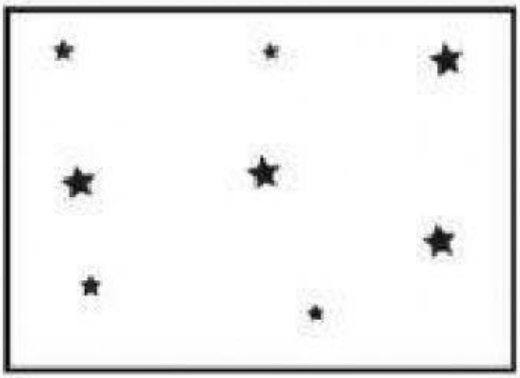

Recreate the constellation matching the stars on the box on the right.

4.

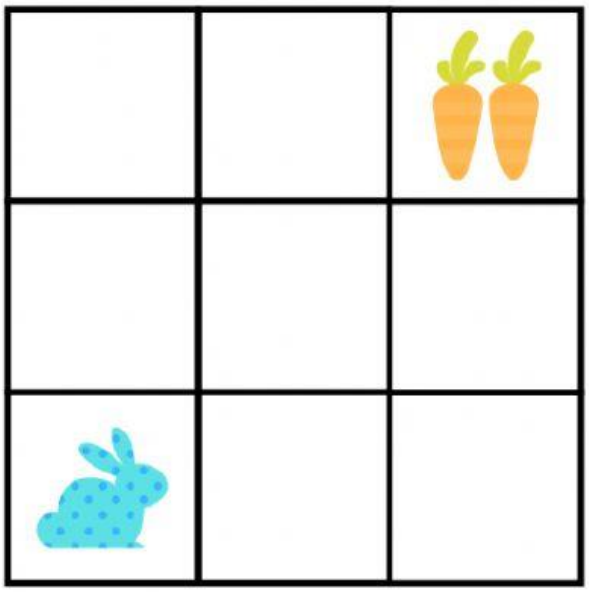

Look at the grid. Choose the correct sequence on the right for the hen to reach her chicks.

1) ➔🡻🡻➔

2) ➔➔🡹🡹

LIVEWORKSHEETS

5. Write the name of the square where the fish are located.

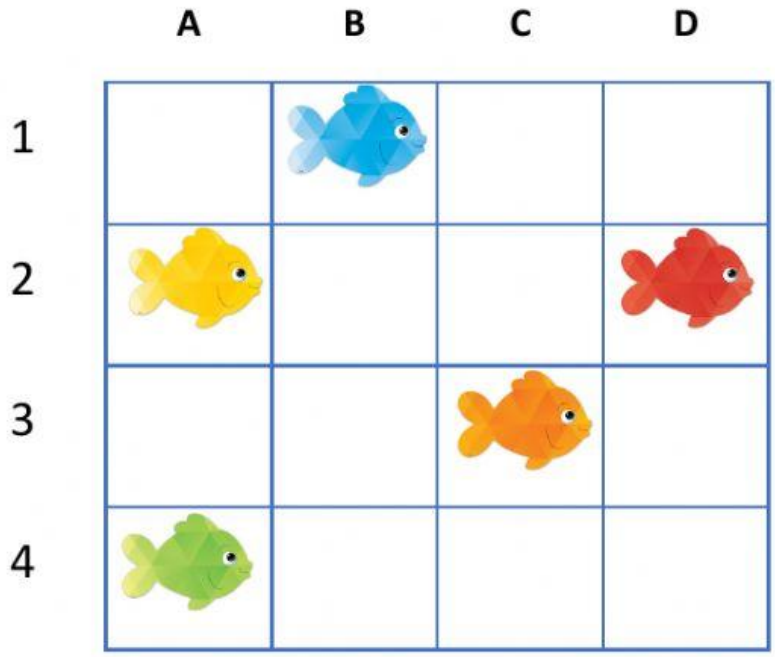

Answers:

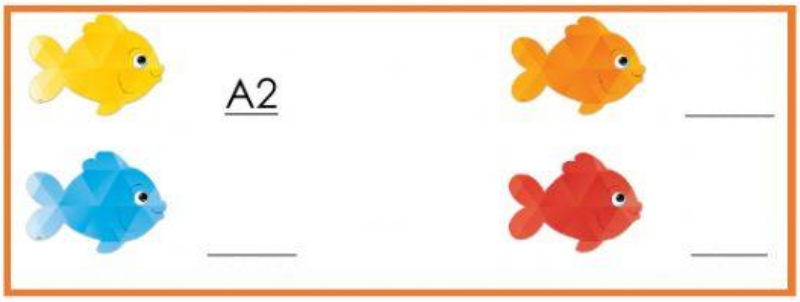

LIVEWORKSHEETS