Nom..... Data:.....

SUMES

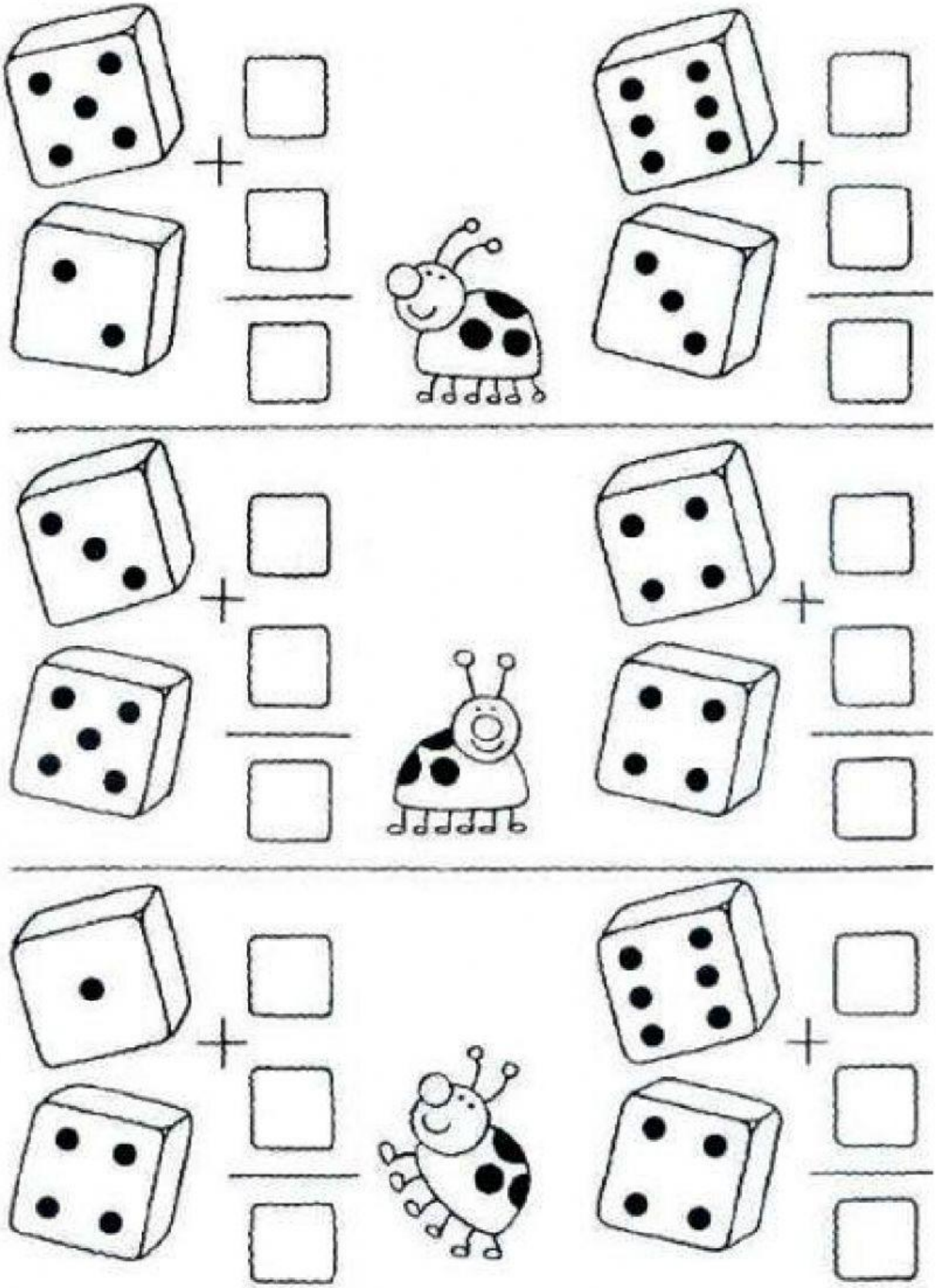

LIVEWORKSHEETS

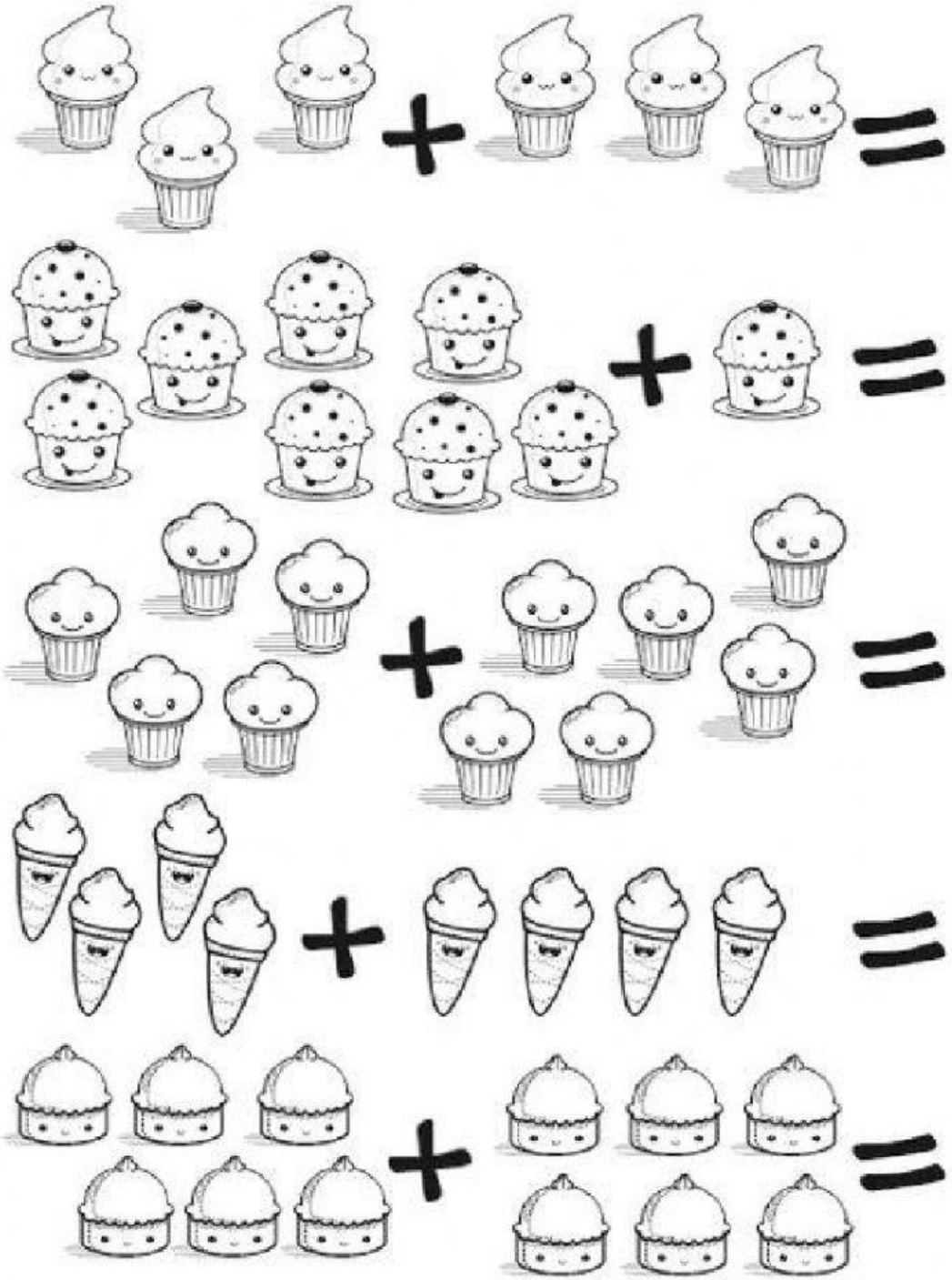

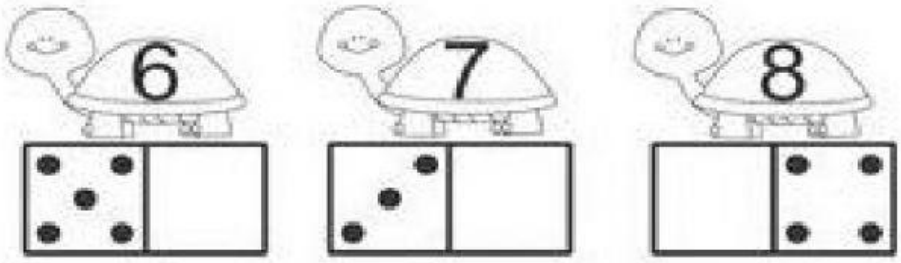

Quants puntets falten:

LIVEWORKSHEETS