Worksheet 2: Rotational Symmetry and order of turn symmetry

Shape	Name	Does the shapes have rotational symmetry?	Number of Order of turn symmetry
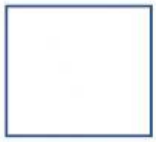	Square		
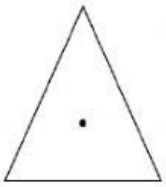	Isosceles triangle		
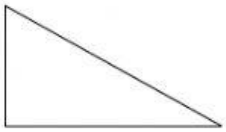	Scalene Triangle		
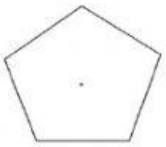	Regular pentagon		
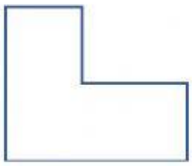	Composite shape 1		
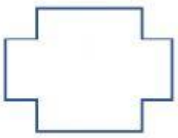	Composite shape 2		

LIVEWORKSHEETS