## CALCULA EL ÁREA Y PERÍMETRO DE ESTAS FIGURAS

MODELO DE RESPUESTA : 23

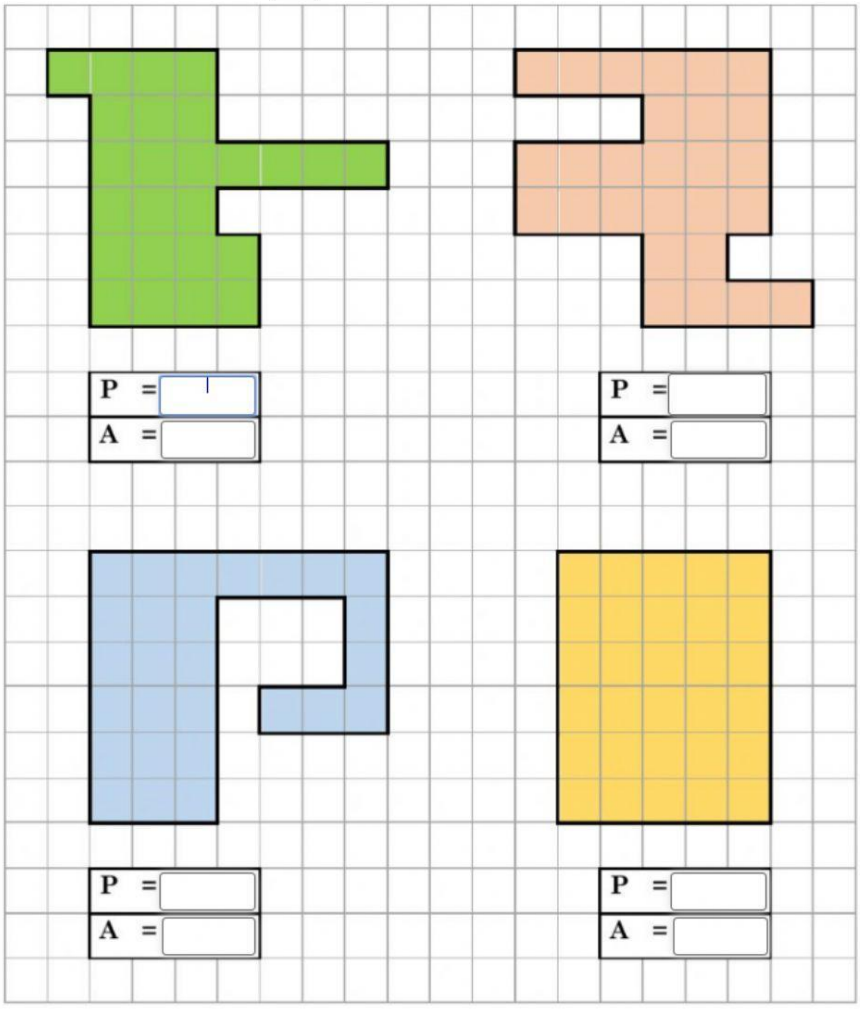


**Cuenta y escribe el área de cada figura.**

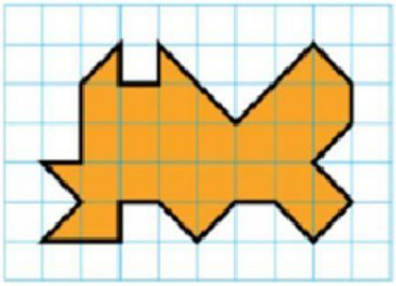

... y ...

Área = ...

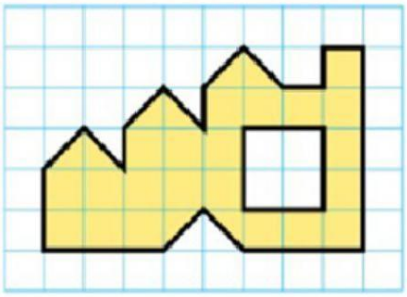

... y ...

Área = ...

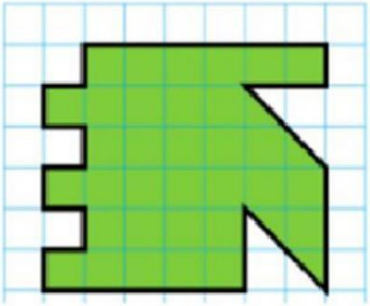

**Área=**