DATE: _____ NAME _____

Teacher: Sergey GROUP E1

Lesson topic: Introducing area. Area of a rectangle.

SCIENCE HOMEWORK (*Due in a week*)

_____ of 17

1. Please, learn the new words and revise the old ones.

Area	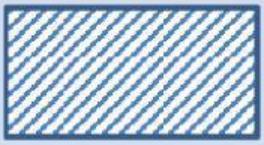	**Length**	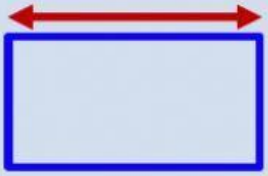
1 cm²	**1 square centimeter**	**Width**	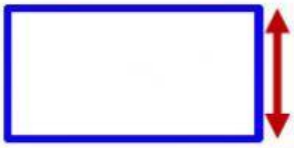

2. Find the **area** of each shape in square units. [9]

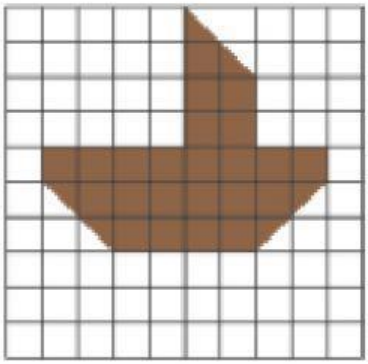

Area = _____ square units

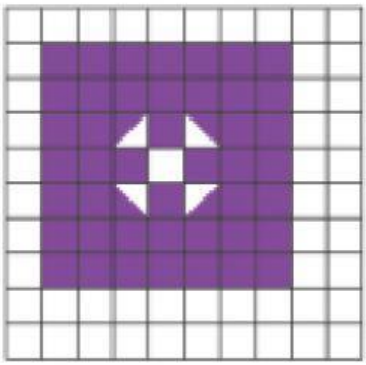

Area = _____ square units

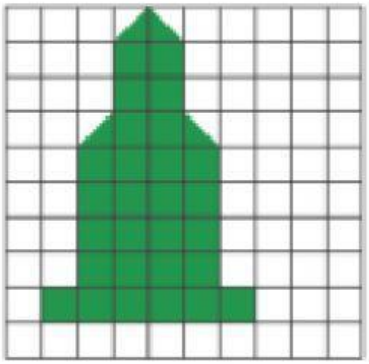

Area = _____ square units

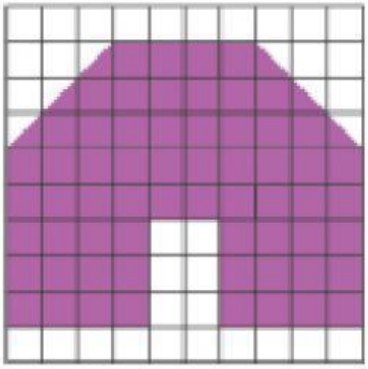

Area = _____ square units

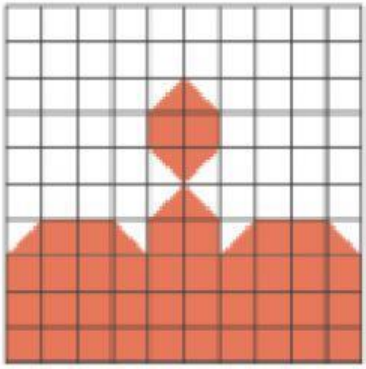

Area = _____ square units

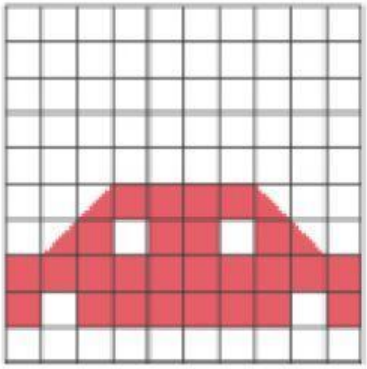

Area = _____ square units

PLEASE, TURN THE PAGE TO CONTINUE

LIVEWORKSHEETS

DATE: _____ NAME _____

Teacher: Sergey GROUP E1

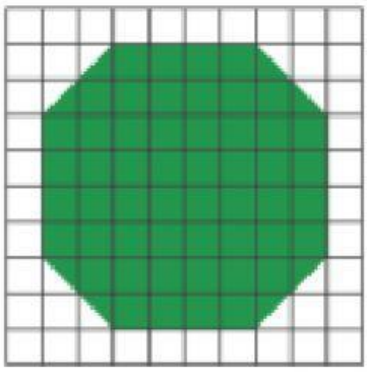

Area = ( ) square units

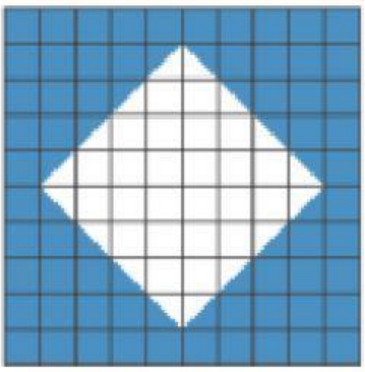

Area = ( ) square units

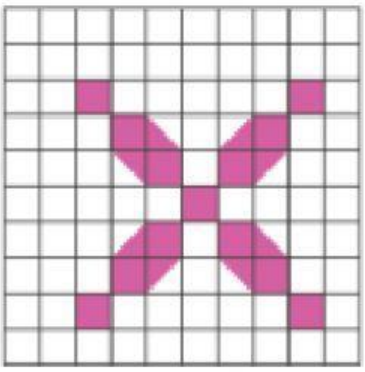

Area = ( ) square units

3. Find the **area** of each shape. [8]

1)

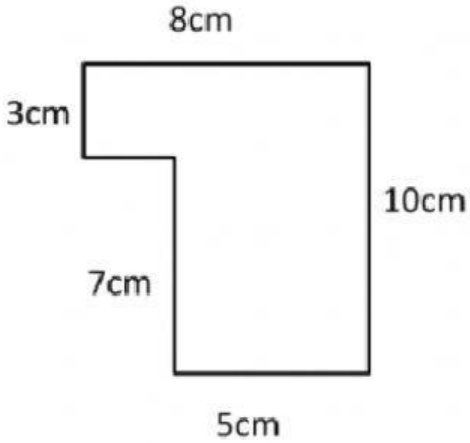

Area = _____ square cm (cm^2)

2)

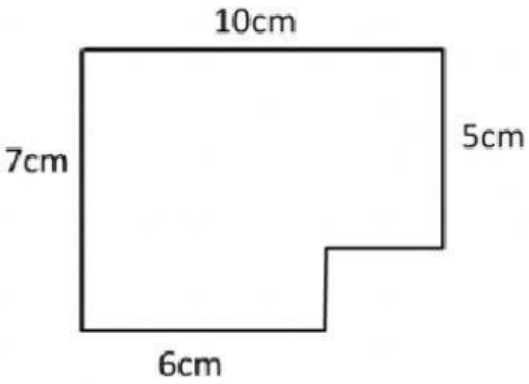

Area = _____ square cm (cm^2)

3)

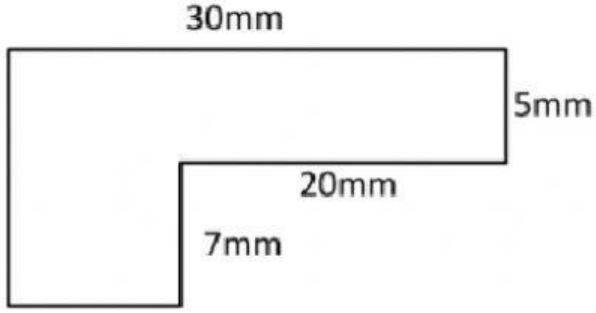

Area = _____ square mm (mm^2)

4)

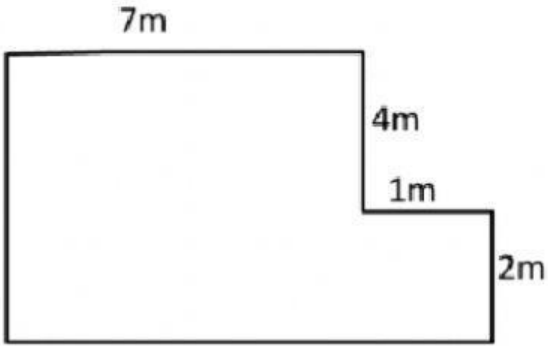

Area = _____ square m (m^2)

LIVEWORKSHEETS