# TEMA 2 - FRACCIONES

## INTRODUCCIÓN A LAS FRACCIONES

### FICHA - 23

1.

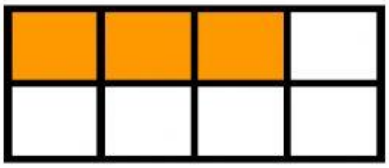

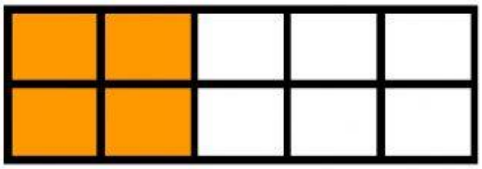

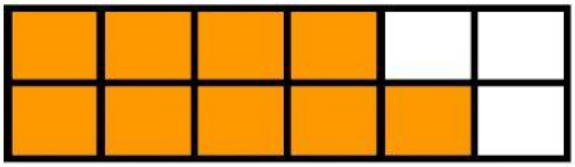

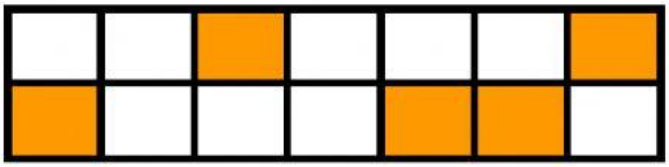

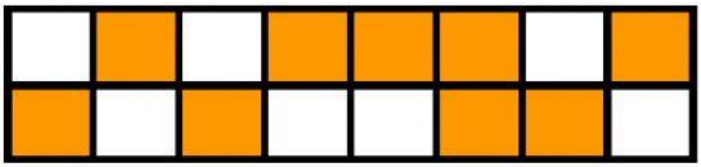

**Escribe con letras cómo se leen estas fracciones:**

LIVEWORKSHEETS

2.

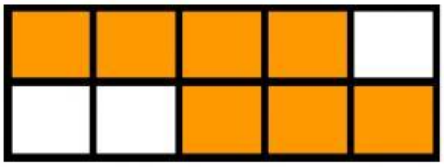

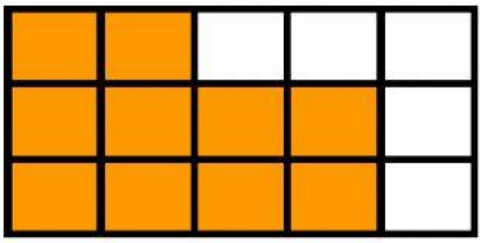

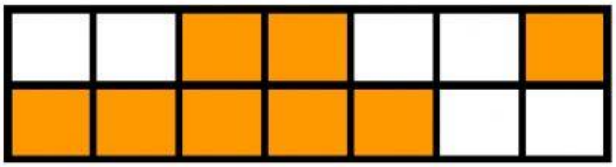

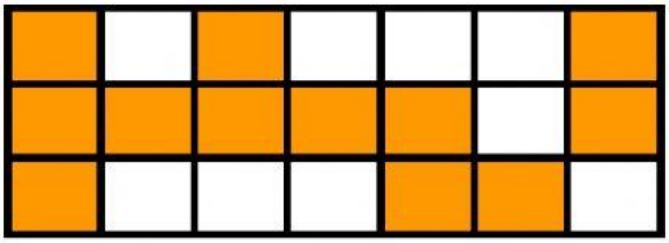

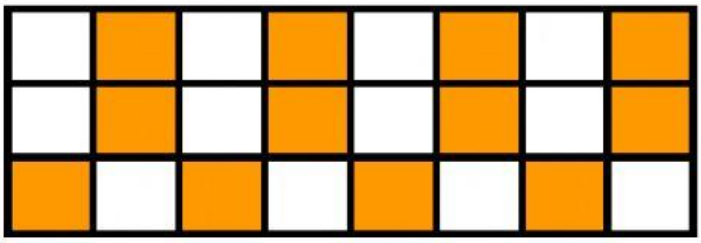

**Escribe la fracción que corresponde a cada dibujo:**

LIVEWORKSHEETS