# Music and Maths

Your task is to write the correct answer under each equation

1

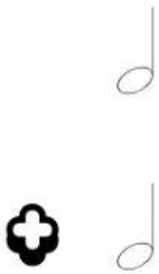

2

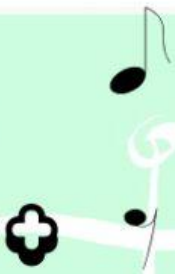

3

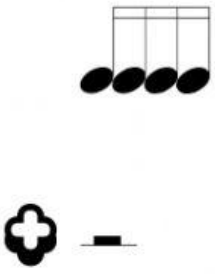

4♥

4

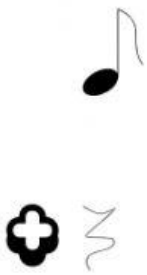

5

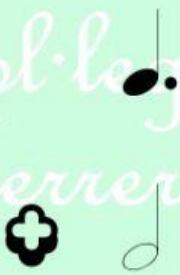

6

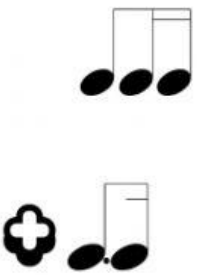

Col·legi Herrero

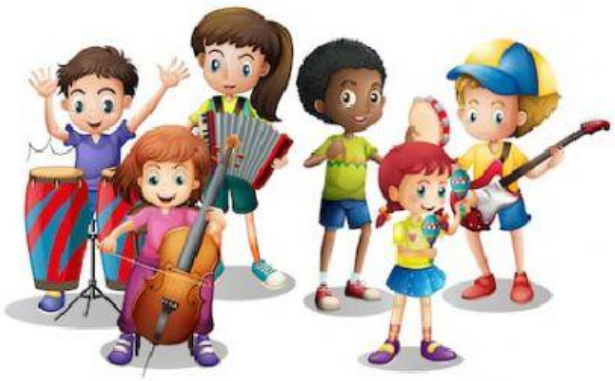