¿CUÁNTOS HAY?

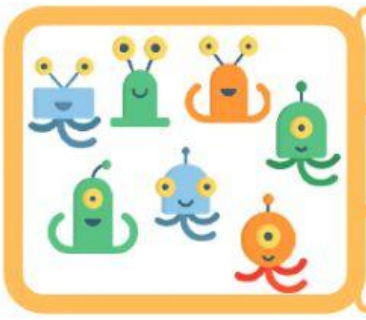

3
7
6

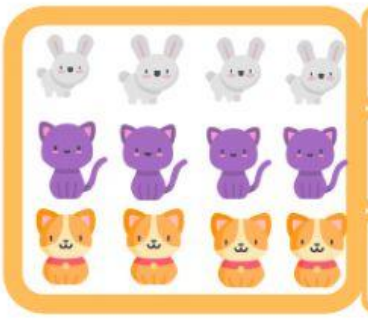

12
5
6

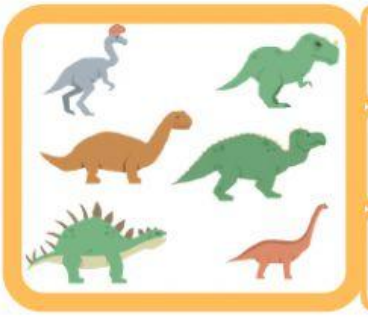

10
9
6

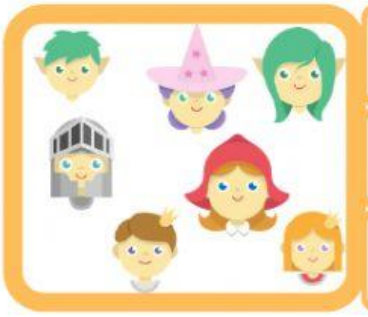

7
8
5

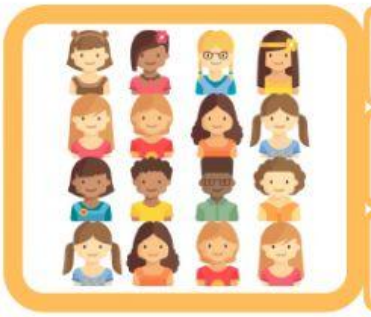

13
17
16

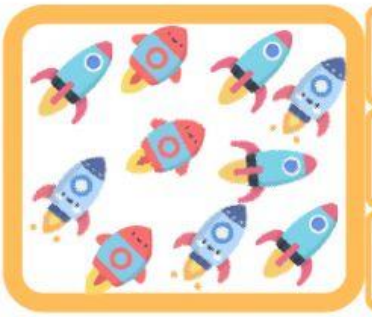

13
10
11

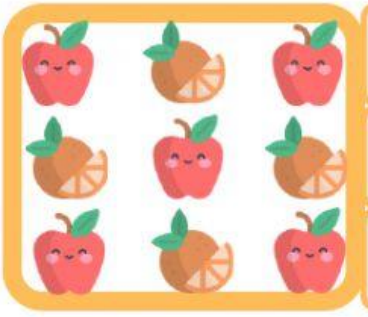

10
9
12

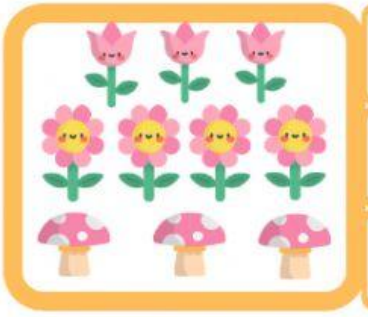

18
9
10

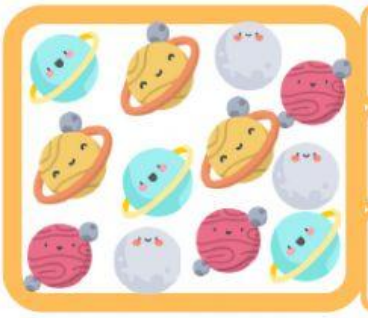

12
14
11

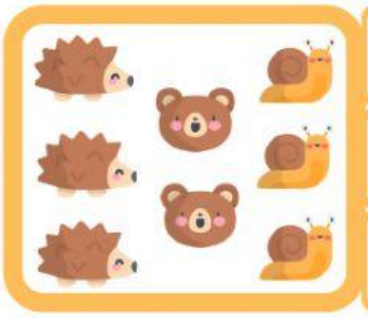

8
7
9

<ahref="https://www.freepik.es/fotos-vectores-gratis/personas">Vectorde Personas creado por freepik - www.freepik.es