Telling Time

Name

Class

Match the clock with the correct written time.

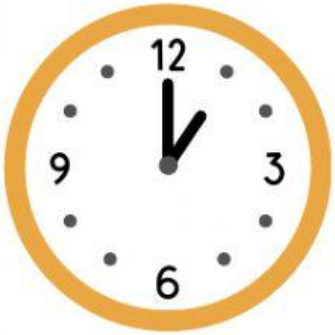

It's quarter to ten.

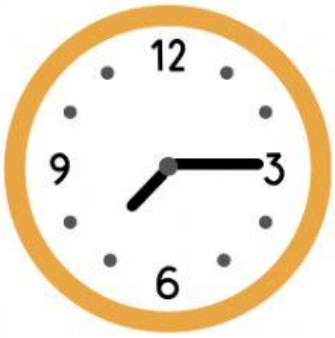

It's quarter past seven.

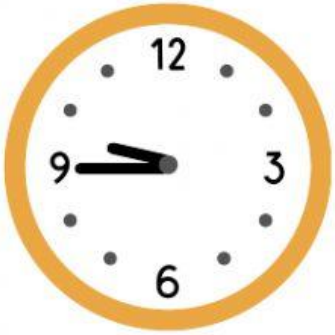

It's forty past four.

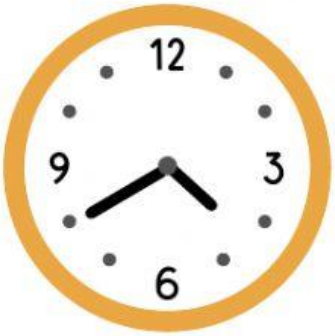

It's one o'clock.

LIVEWORKSHEETS

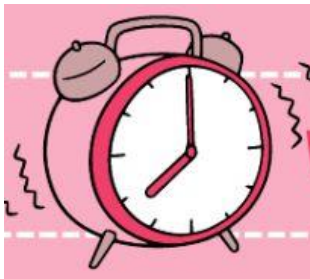

What time is it?

Name

Class

Take a look at the embedded video.
Answer the questions presented below the video.
Answer the questions by writing the hours in sentences

1.

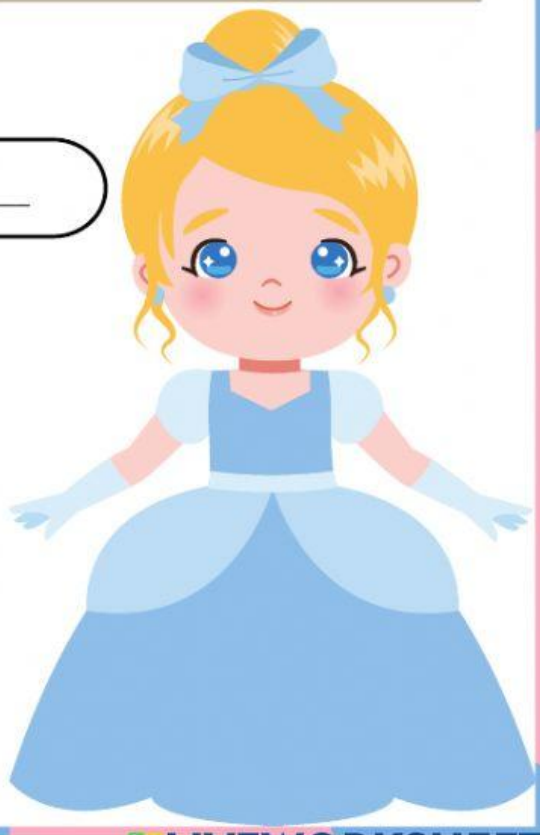

What time is the party time?

_____

LIVEWORKSHEETS

2. What time is lunch time?

_____

3. What time will the movie start?

_____

LIVEWORKSHEETS

4 .

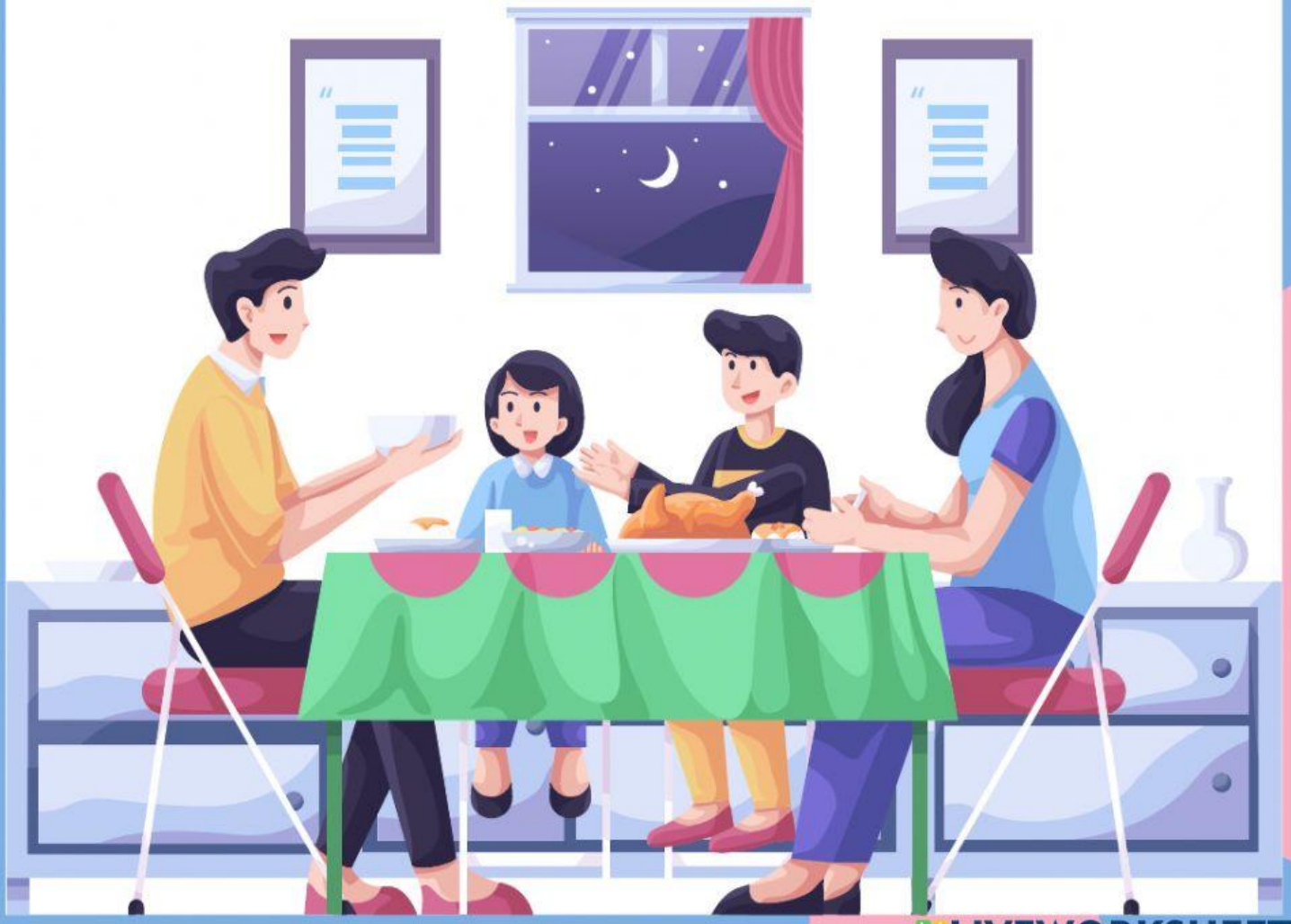

What time exactly do Dani and his family have dinner together?

_____

LIVEWORKSHEETS