Practicamos la división

❖ Reparte los coches en los recuadros, recuerda uno en cada recuadro y luego otro. Luego indica que división es.

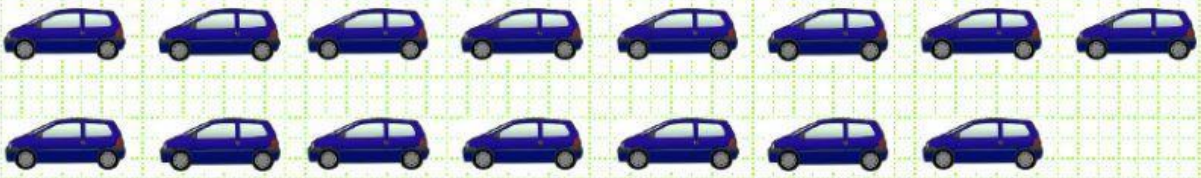

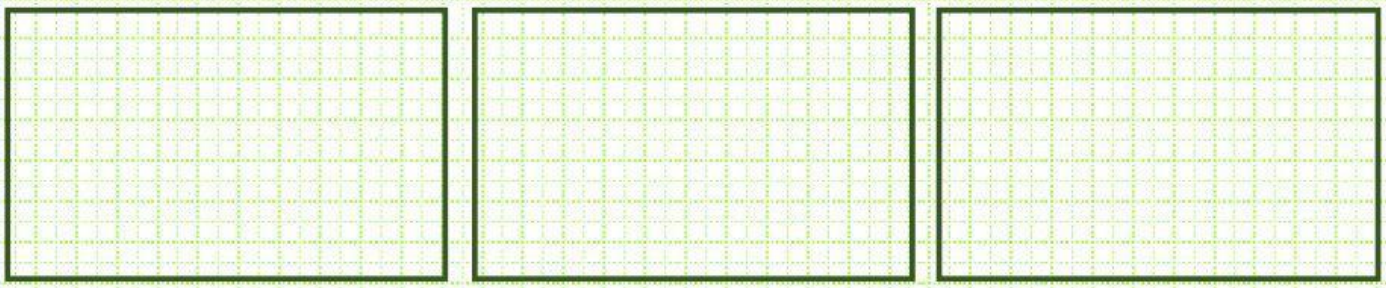

□ : □ = □

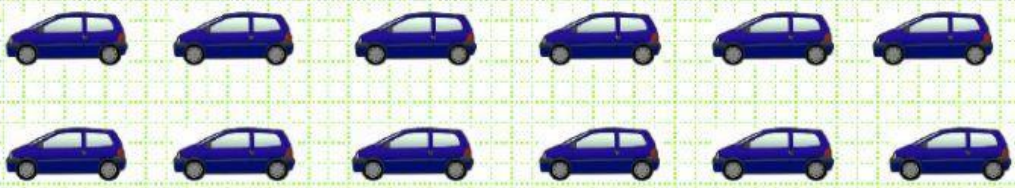

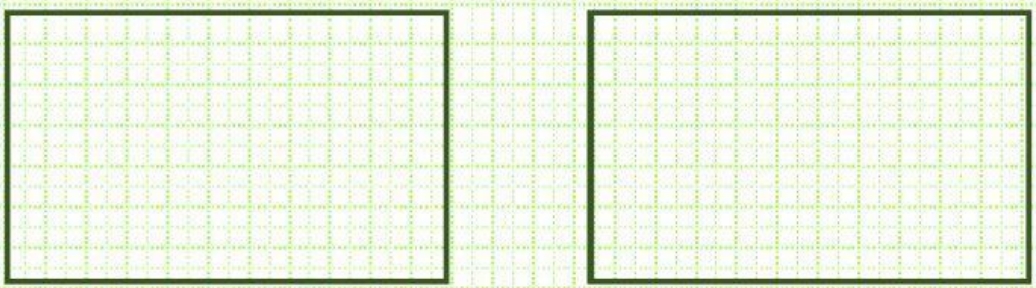

□ : □ = □

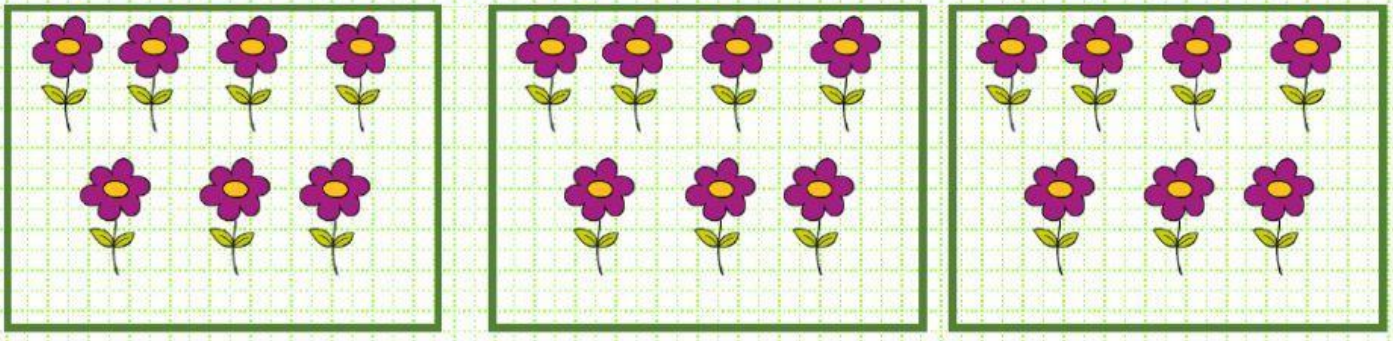

❖ **Observa los siguientes repartos y la división e indica si la división es correcta o no lo es.**

28 : 3 = 7

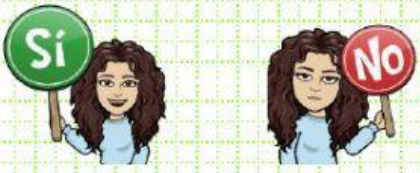

☐ ☐

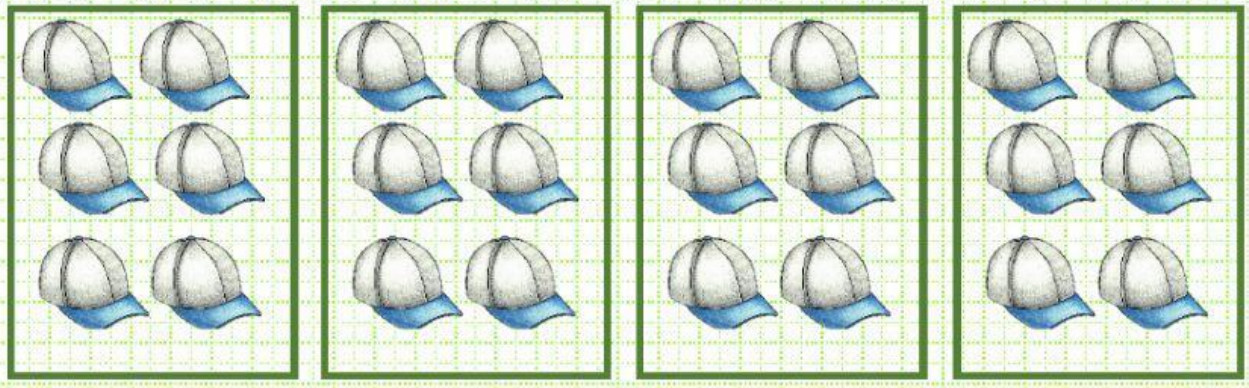

24 : 4 = 6

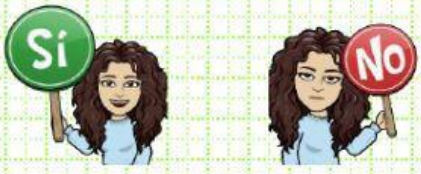

☐ ☐

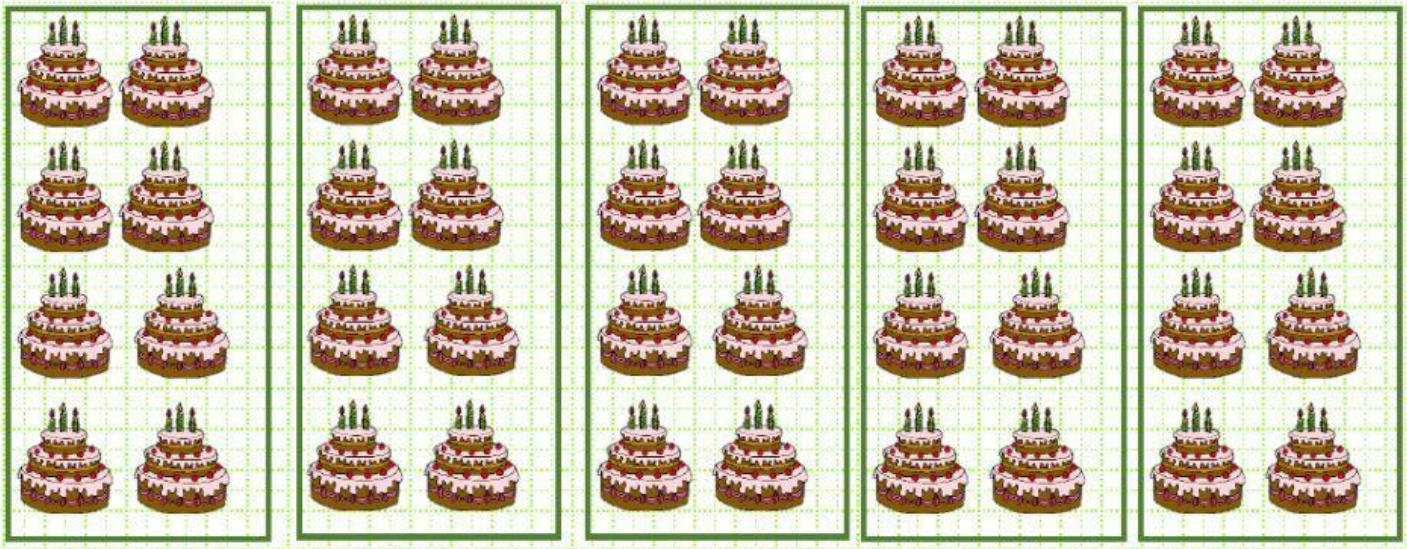

❖ **Observa los repartos y selecciona la división correcta.**

40 : 8 = 5

8 : 5 = 40

40 : 5 = 8

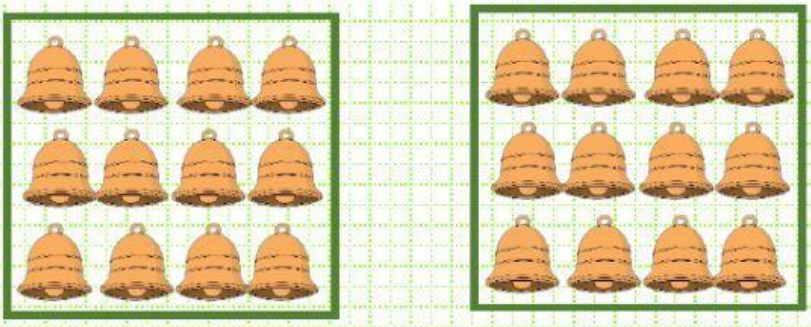

24 : 3 = 12

24 : 2 = 12

12: 2 = 24