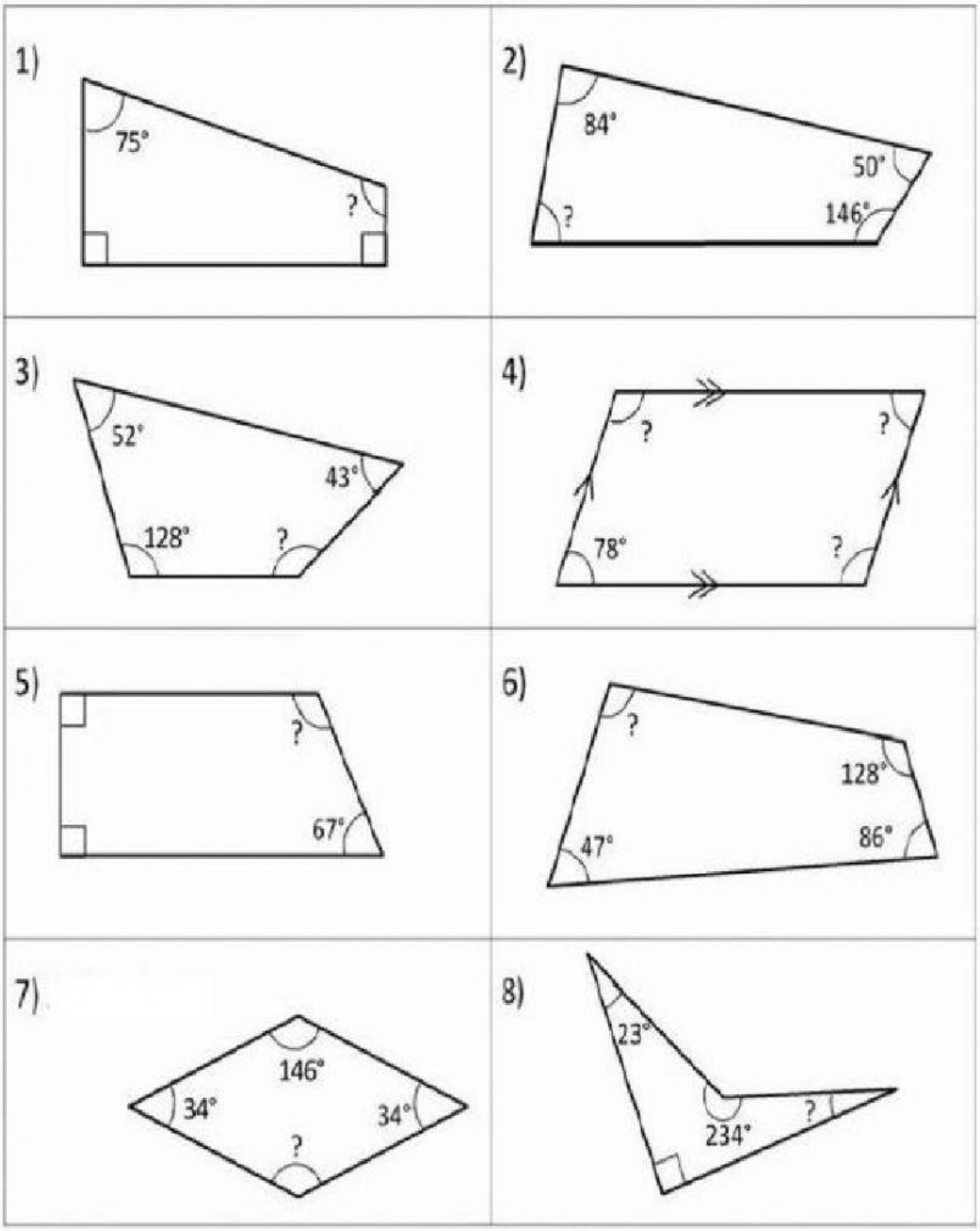

Calcula los ángulos faltantes de los siguientes cuadriláteros, recuerda que la suma de los ángulos interiores debe dar 360°

LIVEWORKSHEETS
LIVEWORKSHEETS