What is the fraction of the shaded part?

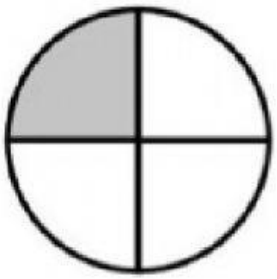 $\frac{1}{4}$	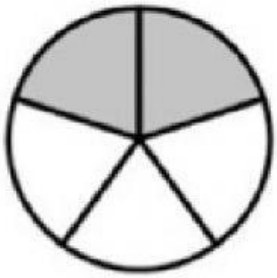 _____
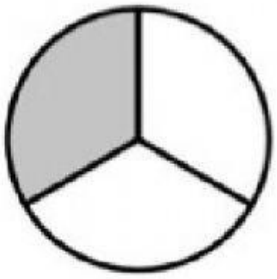 _____	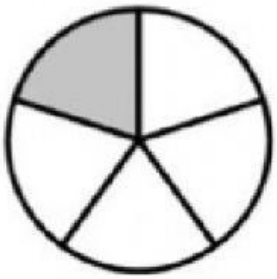 _____
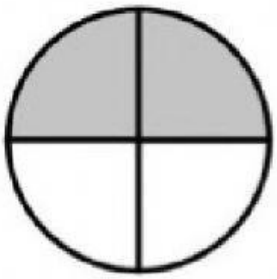 _____	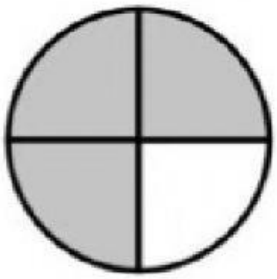 _____
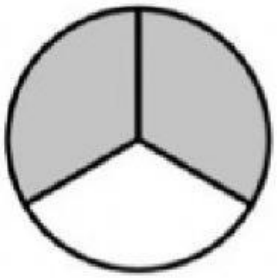 _____	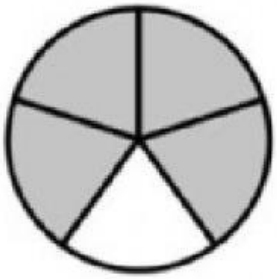 _____
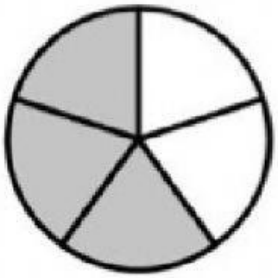 _____	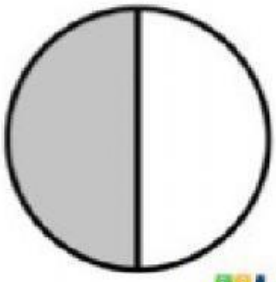 _____

LIVEWORKSHEETS

FRACTION OF A GROUP OR SET

What fraction of the set of apples is black? 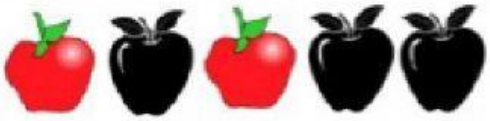	What fraction of the group of apples is green? 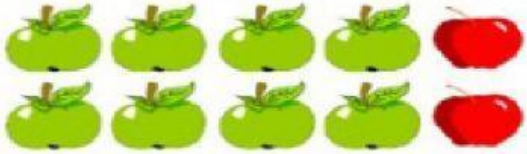
What fraction of the group of apples is grey? 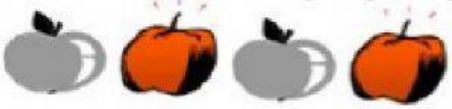	What fraction of the set of apples has leaves? 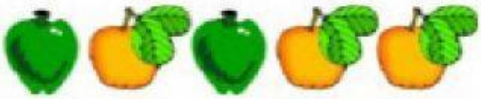
What fraction of the group of cows is brown? 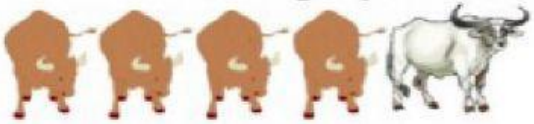	What fraction of the chickens is white? 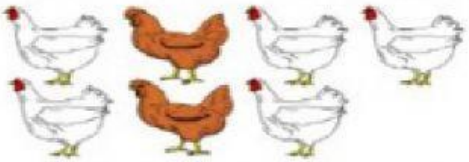

LIVEWORKSHEETS