Probability

Directions: Circle the correct answer.

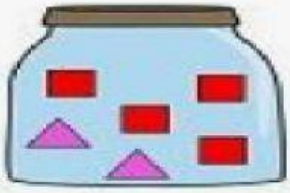

How likely are you to grab a ▲?

More likely Less likely

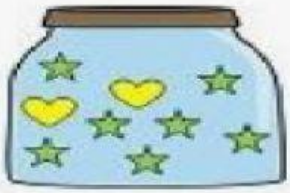

How likely are you to grab a ♥?

More likely Less likely

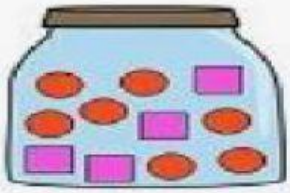

How likely are you to grab a ●?

More likely Less likely

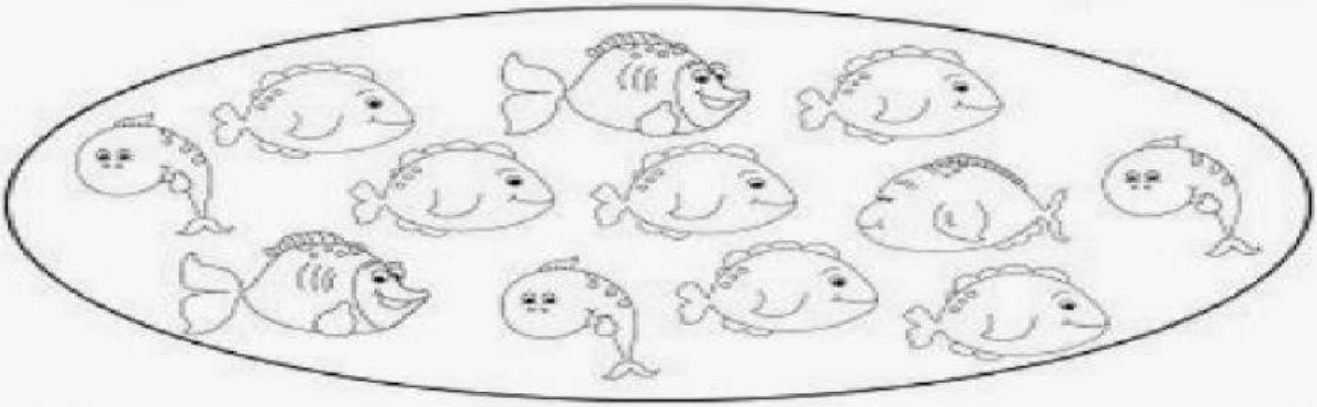

Circle the fish you are <u>more likely</u> to catch.

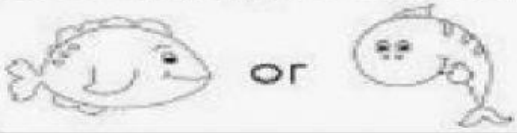

Circle the fish you are <u>less likely</u> to catch.

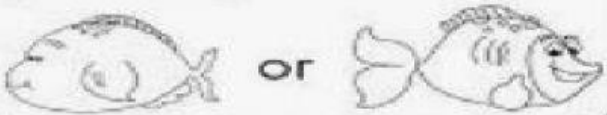

Circle the fish it is <u>impossible</u> to catch.

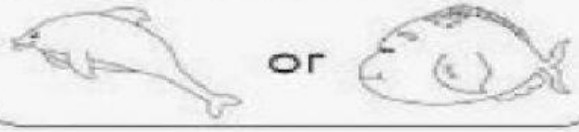

Color the fish you are <u>most likely</u> to catch RED. Color the fish you are <u>least likel</u>· catch BLUE.