MATH 1 TEN TAKE AWAY - P8

Exercise 1:

HOW MANY ARE THERE LEFT?

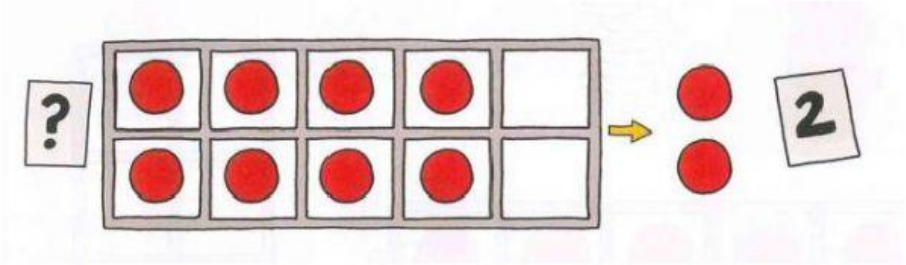

7 6 8

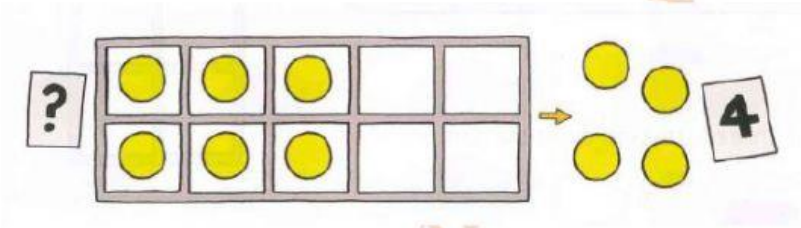

5 6 9

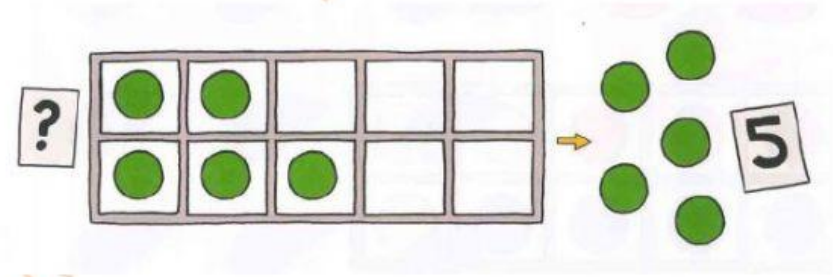

5 6 7

LIVEWORKSHEETS

Exercise 2: WRITE THE NUMBER

HOW MANY ARE THERE LEFT?

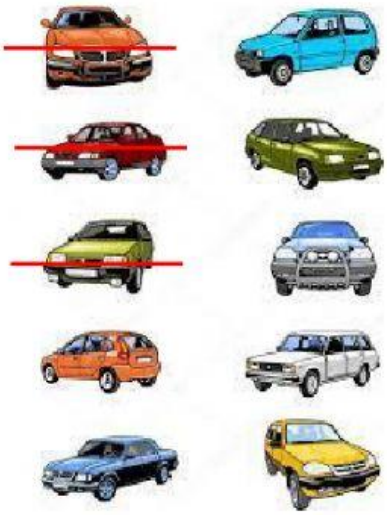

There are ..... left.

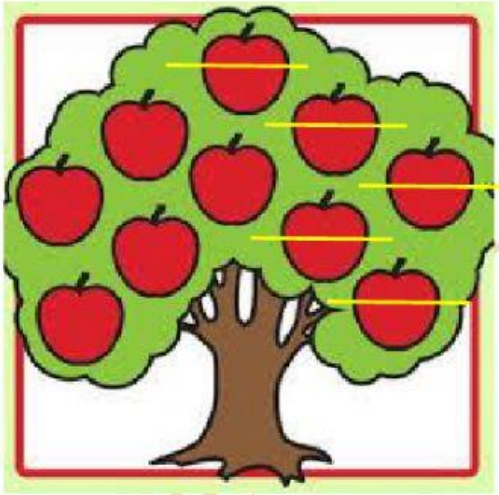

There are ..... left.

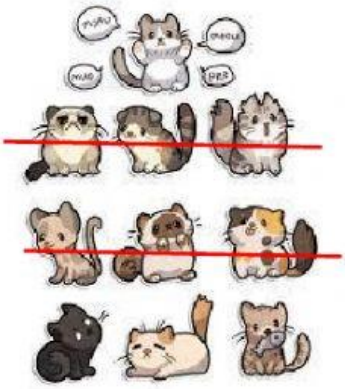

There are ..... left.

Th take way - Ms Cảnh

LIVEWORKSHEETS