Aplicando lo aprendido: SUCESIONES GEOMÉTRICAS

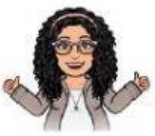

Escribe el número que falta en las siguientes sucesiones.

a. 21 42 84 ☐ ☐

b. 4 12 36 108 ☐

c. 6 30 150 ☐ ☐

d. 15 30 60 120 ☐

e. 10 40 160 ☐ ☐

f f. 5 25 125 625 ☐

g. 2 14 98 ☐ ☐

LIVEWORKSHEETS

2.- Halla la razón de cada una y completa.

a. 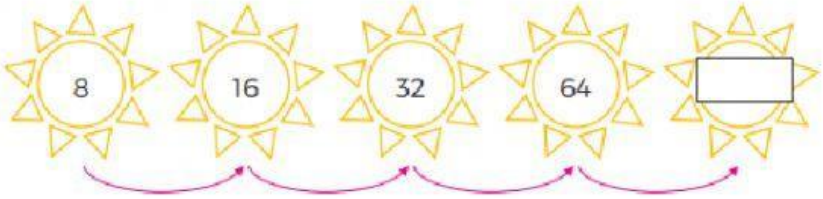

Razón: ____

b. 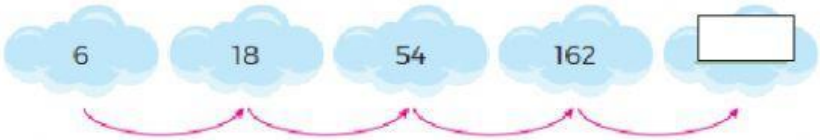

Razón: ____

c. 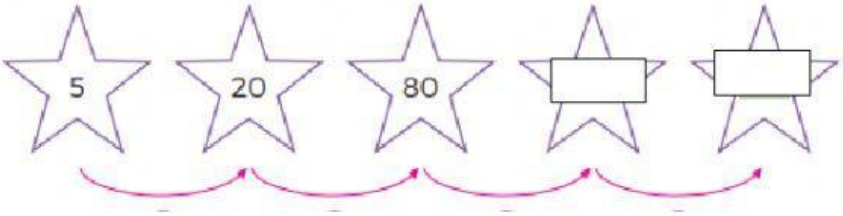

Razón: ____

d. 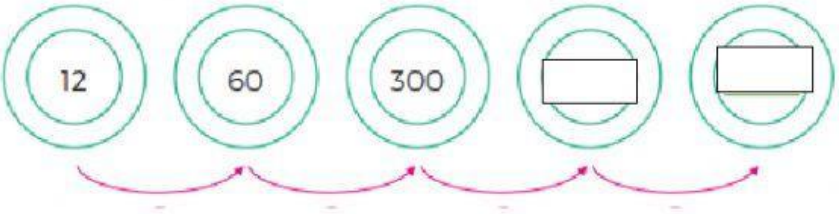

Razón: ____

e. 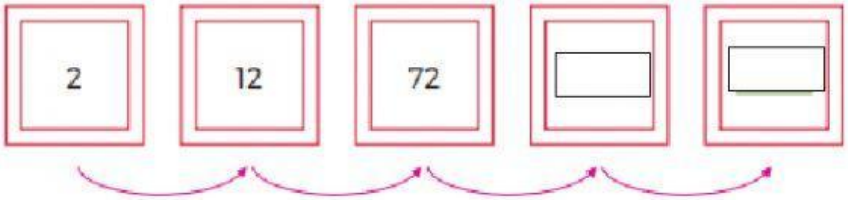

Razón: ____

LIVEWORKSHEETS